Geometry Practice G.MG.A.3: Compositions of Polygons and Circles 2

www.jmap.org NAME:_____

1.

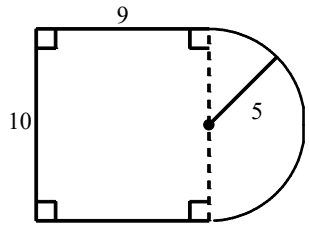

Find the perimeter of the figure. Dimensions are in inches.

2.

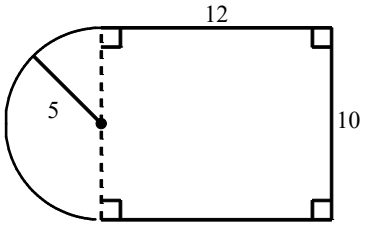

Find the perimeter of the figure. Dimensions are in inches.

3.

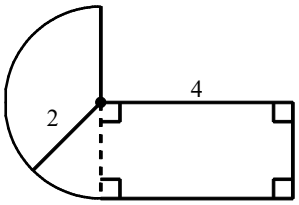

Find the perimeter of the figure. Dimensions are in centimeters.

4.

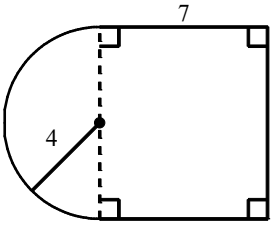

Find the perimeter of the figure. Dimensions are in meters.

5.

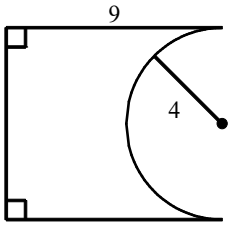

Find the perimeter of the figure. Dimensions are in inches.

6.

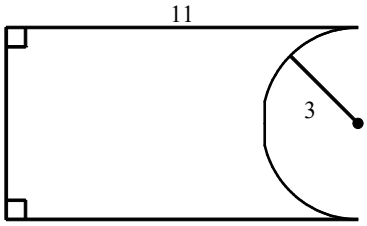

Find the perimeter of the figure. Dimensions are in meters.

Geometry Practice G.MG.A.3: Compositions of Polygons and Circles 2
www.jmap.org

[1] $(28 + 5\pi)$ inches

[2] $(34 + 5\pi)$ inches

[3] $(12 + 2\pi)$ centimeters

[4] $(22 + 4\pi)$ meters

[5] $(26 + 4\pi)$ inches

[6] $(28 + 3\pi)$ meters