NAME:_____

1.

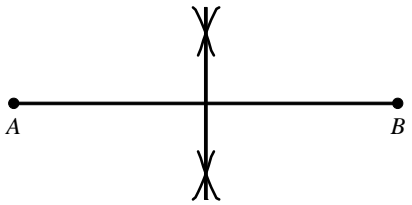

Which construction is represented by the diagram below?

[A] copying $\overline{AB}$ [B] bisecting $\overline{AB}$ [C] rotating $\overline{AB}$ [D] drawing a line parallel to $\overline{AB}$

2. Which figure best represents the construction of a line segment congruent to a given segment?

[A] none of these

[B]

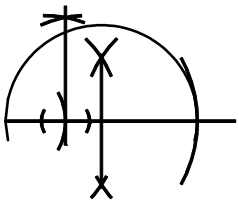

[C]

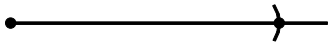

[D]

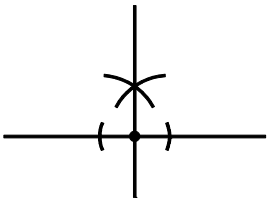

3. Which figure best represents the construction of a segment perpendicular to a given segment through a given point?

[A]

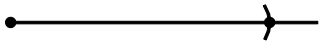

[B]

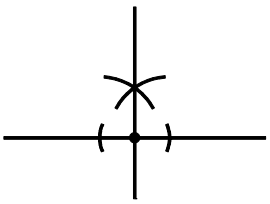

[C]

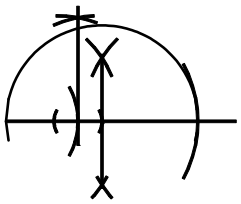

[D] none of these

NAME:_____

4. Which figure best represents the construction of a point one-third of the way between the endpoint and midpoint of a segment?

[A]

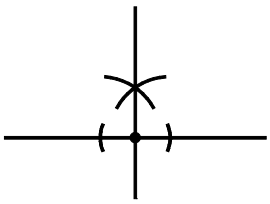

[B]

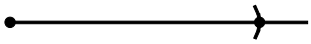

[C] none of these

[D]

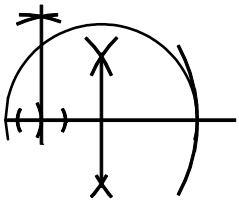

5. Which figure best represents the construction of the perpendicular bisector of a segment?

[A]

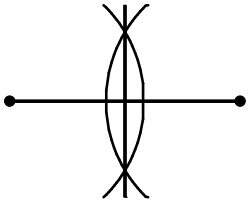

[B] none of these

[C]

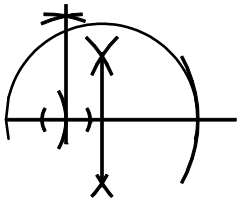

[D]

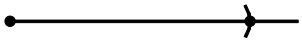

[1] B

[2] C

[3] B

[4] C

[5] A