NAME:_____

1.

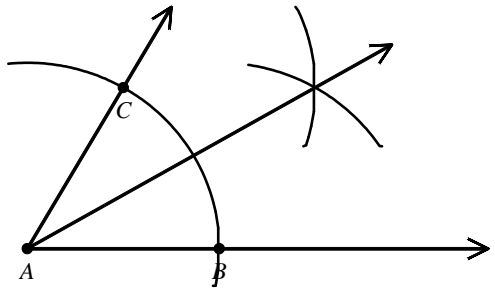

Which construction is represented by the diagram below?

[A] copying $\angle A$ [B] copying $\overrightarrow{AB}$ [C] measuring $\angle A$ [D] bisecting $\angle A$

2.

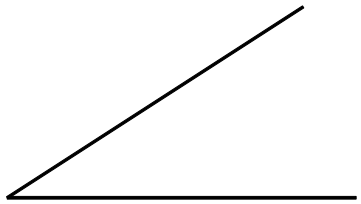

Construct the angle bisector of the given angle.

3.

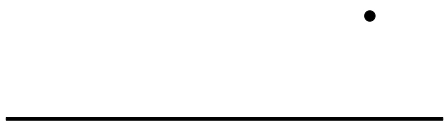

Construct a line parallel to the given line and through the given point.

NAME:_____

4.

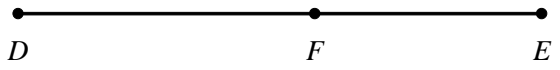

Construct a perpendicular to $\overline{DE}$ at F.

5.

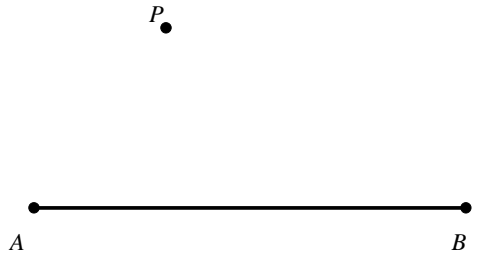

Construct a perpendicular from $\overline{AB}$ that passes through P.

[1] D

[2]

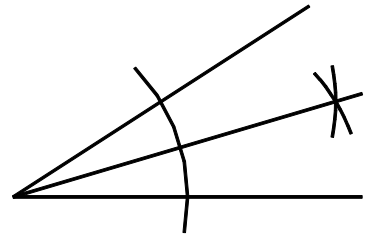

[3]

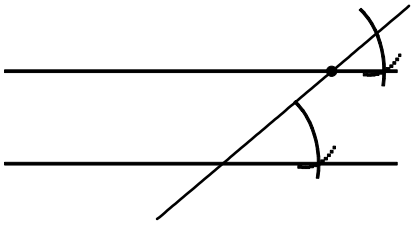

[4]

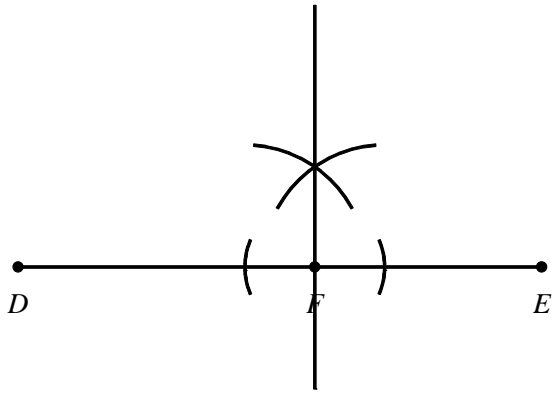

[5]

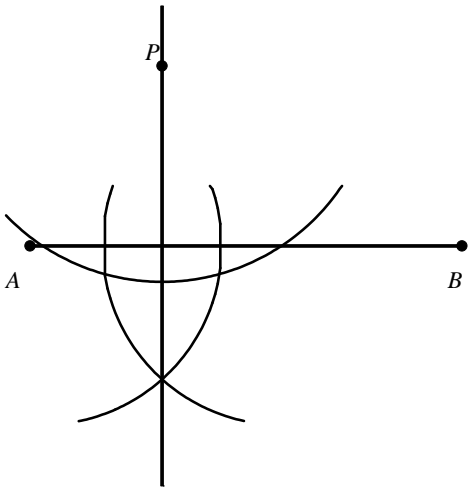