G.CO.D.12: Constructions 4

1 Which diagram shows the construction of an equilateral triangle?

1) 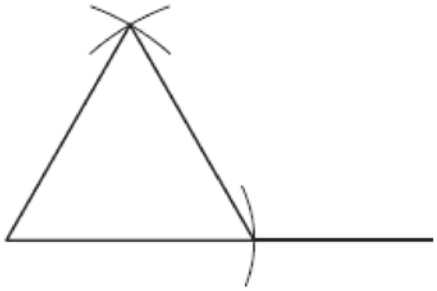

2) 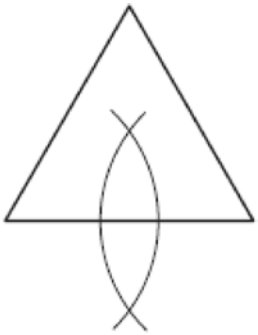

3) 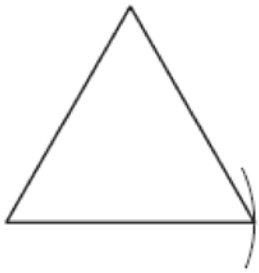

4) 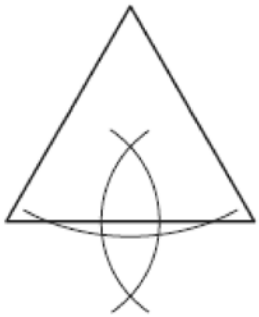

2 Which diagram represents a correct construction of equilateral $\triangle ABC$, given side $\overline{AB}$?

1) 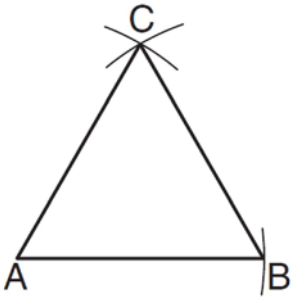

2) 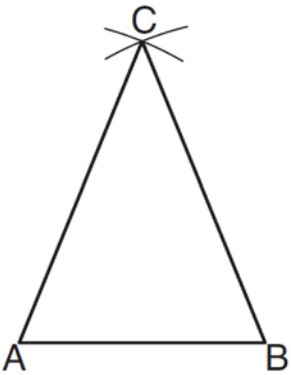

3) 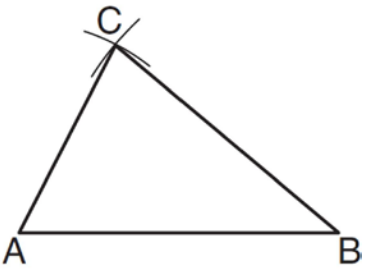

4) 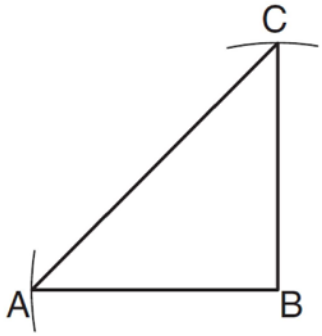

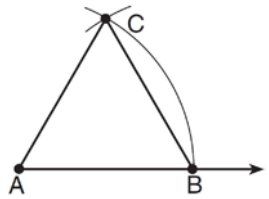

3 The diagram below shows the construction of an equilateral triangle.

Which statement justifies this construction?
1) $\angle A + \angle B + \angle C = 180$
2) $m\angle A = m\angle B = m\angle C$
3) $AB = AC = BC$
4) $AB + BC > AC$

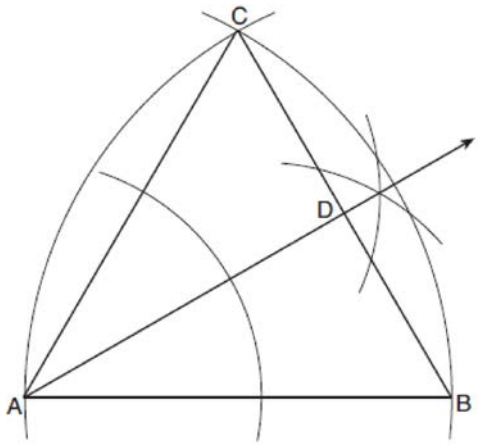

4 Using the construction below, state the degree measure of $\angle CAD$. Explain why.

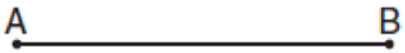

5 Using a compass and straightedge, and $\overline{AB}$ below, construct an equilateral triangle with all sides congruent to $\overline{AB}$. [Leave all construction marks.]

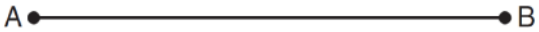

6 On the line segment below, use a compass and straightedge to construct equilateral triangle ABC. [Leave all construction marks.]

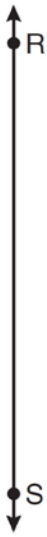

7 Using a compass and straightedge, on the diagram below of $\overleftrightarrow{RS}$, construct an equilateral triangle with $\overline{RS}$ as one side. [Leave all construction marks.]

Name: _____

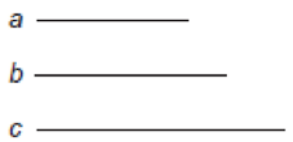

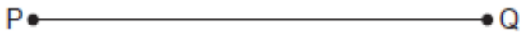

8 Construct a triangle with sides of lengths *a, b,* and *c,* as shown below. Be sure the longest side of your triangle lies on $\overline{PQ}$ and that point *P* is one of the triangle's vertices. [*Show all arcs necessary for a valid construction.*]

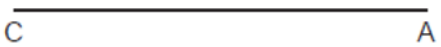

9 Segment *CA* is drawn below. Using a compass and straightedge, construct isosceles right triangle *CAT* where $\overline{CA} \perp \overline{CT}$ and $\overline{CA} \cong \overline{CT}$. [Leave all construction marks.]

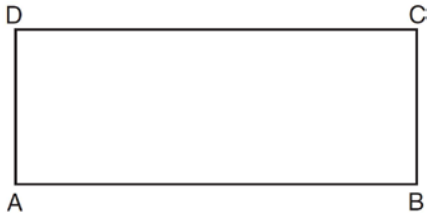

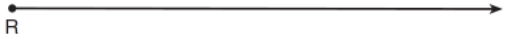

10 On the ray drawn below, using a compass and straightedge, construct an equilateral triangle with a vertex at *R*. The length of a side of the triangle must be equal to a length of the diagonal of rectangle *ABCD*.

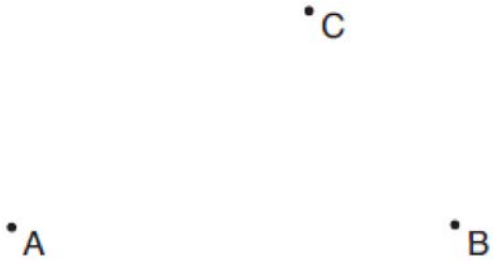

11 Given points *A*, *B*, and *C*, use a compass and straightedge to construct point *D* so that *ABCD* is a parallelogram. [Leave all construction marks.]

G.CO.D.12: Constructions 4
Answer Section

1 ANS: 1 REF: 061012ge
2 ANS: 1 REF: 011207ge
3 ANS: 3 REF: 011309ge
4 ANS:

30° $\triangle CAD$ is an equilateral triangle, so $\angle CAB = 60°$. Since $\overrightarrow{AD}$ is an angle bisector, $\angle CAD = 30°$.

REF: 081929geo
5 ANS:

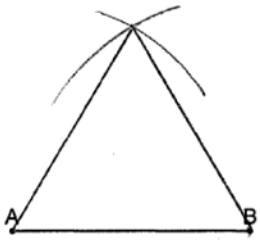

REF: 011032ge
6 ANS:

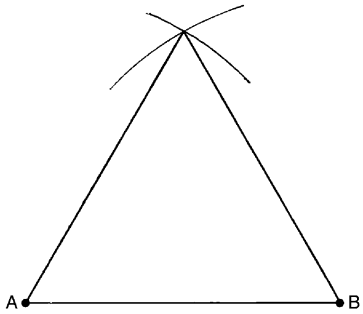

REF: 081032ge

7 ANS:

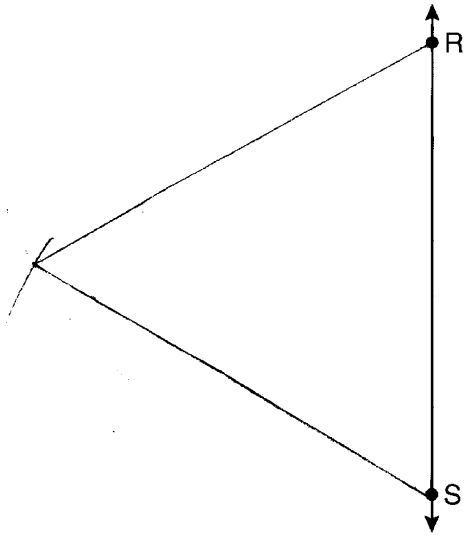

REF: 061130ge

8 ANS:

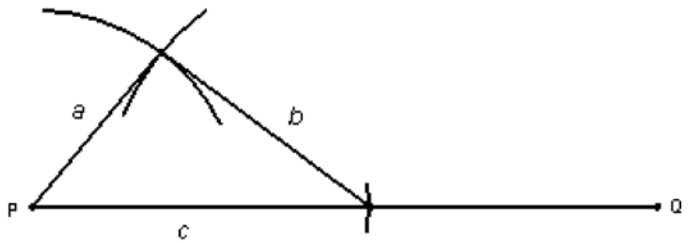

REF: 010225a

9 ANS:

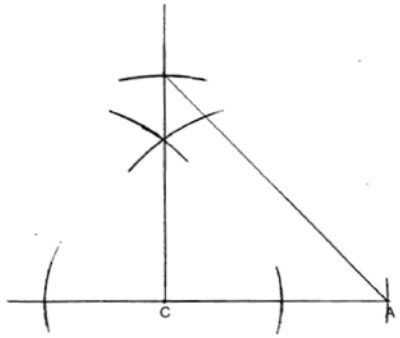

REF: 012427geo

10 ANS:

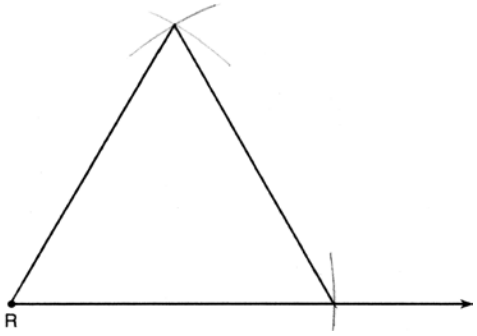

REF: 061332ge

11 ANS:

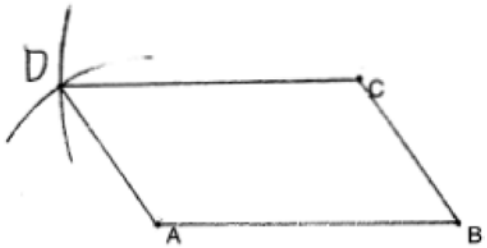

REF: 011929geo