NAME:_____

1.

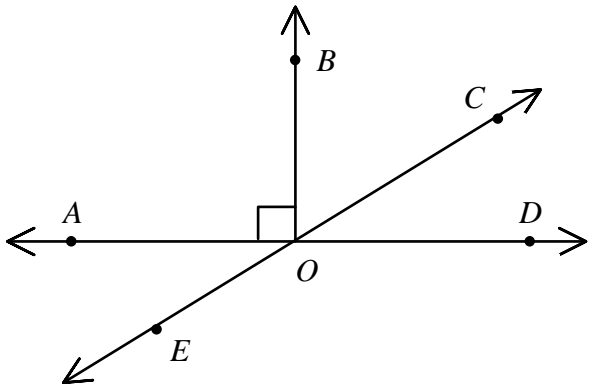

Name an angle supplementary to $\angle DOE$.

[A] $\angle AOE$ or $\angle COD$ [B] $\angle AOB$ [C] $\angle AOC$ [D] $\angle BOD$ or $\angle BOE$

2.

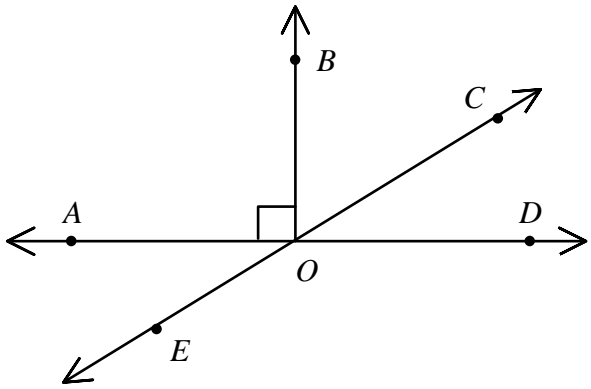

Name an angle supplementary to $\angle AOB$.

[A] $\angle AOE$ or $\angle COD$ [B] $\angle AOC$ or $\angle DOE$ [C] $\angle BOC$ [D] $\angle BOD$

3.

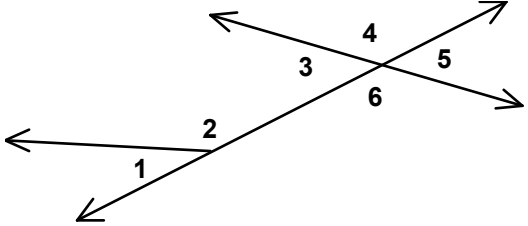

Name two vertical angles, two supplementary angles, and two adjacent angles in the diagram below.

NAME:_____

4.

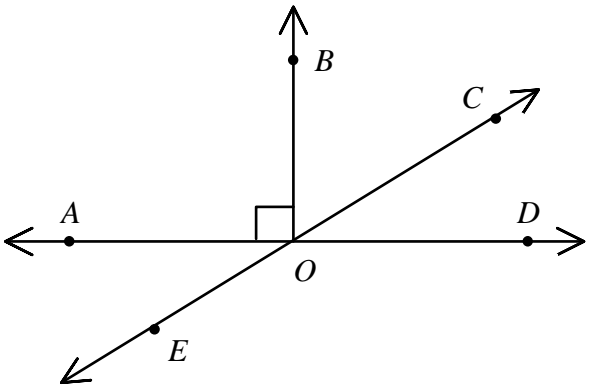

Name an angle complementary to $\angle BOC$.

[A] $\angle AOB$ [B] $\angle DOE$ [C] $\angle AOE$ or $\angle COD$ [D] $\angle AOD$ or $\angle EOC$

5.

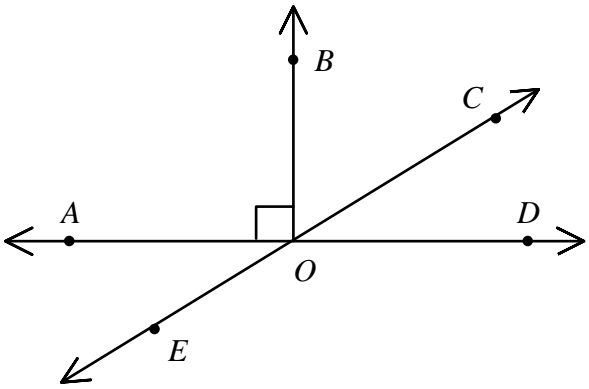

Name an angle supplementary to $\angle COD$.

[A] $\angle BOD$ or $\angle AOB$ [B] $\angle AOC$ or $\angle DOE$ [C] $\angle BOC$ [D] $\angle AOE$

[1] A

[2] D

[3] Answers may vary. Sample: angles 4 and 6 are vertical, angles 4 and 5 are supplementary, and angles 1 and 2 are adjacent.

[4] C

[5] B