JEFFERSON MATH PROJECT REGENTS BY TOPIC

All 962 NY Math A Regents Exam Questions from June 1999 to January 2008 Sorted by Topic

www.jmap.org

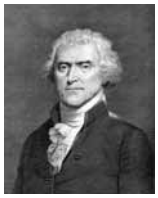

Dear Sir

I have to acknolege the reciept of your favor of May 14. in which you mention that you have finished the 6. first books of Euclid, plane trigonometry, surveying & algebra and ask whether I think a further pursuit of that branch of science would be useful to you. there are some propositions in the latter books of Euclid, & some of Archimedes, which are useful, & I have no doubt you have been made acquainted with them. trigonometry, so far as this, is most valuable to every man, there is scarcely a day in which he will not resort to it for some of the purposes of common life. the science of calculation also is indispensible as far as the extraction of the square & cube roots; Algebra as far as the quadratic equation & the use of logarithms are often of value in ordinary cases: but all beyond these is but a luxury; a delicious luxury indeed; but not to be indulged in by one who is to have a profession to follow for his subsistence. in this light I view the conic sections, curves of the higher orders, perhaps even spherical trigonometry, Algebraical operations beyond the 2d dimension, and fluxions.

Letter from Thomas Jefferson to William G. Munford, Monticello, June 18, 1799.

TABLE OF CONTENTS

ALGEBRA

TOPIC	KEYWORD/SUBTOPIC	QUESTION NUMBER
NUMBERS OPERATIONS AND PROPERTIES	Rational Numbers	1-13
	Absolute Value	14-15
	Comparing Reals	16-29
	Order of Operations	30-33
	Evaluating Variable Expressions	34-39
	Identifying Properties	40-46
	Properties of Reals	47-67
	Properties of Integers	68-78
GRAPHS AND STATISTICS	Frequency Histograms, Bar Graphs and Tables	79-86
	Box-and-Whisker Plots	87-89
	Stem-and-Leaf Plots	90-94
	Venn Diagrams	95-110
	Relating Graphs to Event	111-113
	Central Tendency	114-123
	Average Known with Missing Data	124-135
	Regression	136
PROBABILITY	Theoretical Probability	137-150
	Probability of Multiple Events	151-156
	Geometric Probability	157-159
	Sample Space	160-162
	Multiplication Counting Principle	163-177
	Permutations	178-195
	Combinations	196-217
EQUATIONS	Solving Two Step Equations	218-226
	Combining Like Terms	227-253
	Using the Distributive Property	254-260
	Transforming Formulas	261-272
RATE	Ratios	273-282
	Conversions	283-291
	Scale	292-297
	Fraction Madness	298-302
	Percents	303-315
	Speed	316-327
FUNCTIONS	Modeling Relationships	328-335
	Identifying Functions and Relations	336-339
LINEAR EQUATIONS	Graphing and Writing Linear Equations	340-346
	Slope and Direct Variation	347-356
	Slope Intercept Form of a Line	357-360
	Standard Form of a Line	361-366
	Parallel and Perpendicular Lines	367-377
	Midpoint	378-383

INEQUALITIES	Solving Inequalities . . . . . 384-391 Interpreting Solutions . . . . . 392-400 Linear Inequalities 401-404
QUADRATICS	Operations with Polynomials . . . . . 405-424 Factoring Polynomials . . . . . 425-440 Solving Quadratics . . . . . 441-457 Writing Quadratics . . . . . 458-467 Quadratic Functions . . . . . 468-472 Minimum and Maximum of Quadratics . . . . . 473-476 Quadratics with Noninteger Solutions 477-478
SYSTEMS	Solving Linear Systems . . . . . 479-484 Writing Linear Systems . . . . . 485-507 Break Even . . . . . 508-514 Systems of Linear Inequalities . . . . . 515-518 Linear Programming . . . . . 519 Solving Nonlinear Systems 520-530
POWERS	Zero and Negative Powers . . . . . 531-536 Operations with Powers . . . . . 537-554 Scientific Notation 555-572
RADICALS	Square Roots . . . . . 573-576 Simplifying Radicals . . . . . 577-580 Operations with Radicals 581-594
RATIONALS	Multiplication and Division of Rationals . . . . . 595 Addition and Subtraction of Rationals . . . . . 596-602 Solving Rationals . . . . . 603-606 Rational Expressions 607-616
GEOMETRY	
ANGLES	Constructions . . . . . 1-6 Complementary Supplementary and Vertical Angles . . . . . 7-18 Angles Involving Parallel Lines 19-29
TRIANGLES	Interior and Exterior Angles of Triangles . . . . . 30-38 Special Triangles . . . . . 39-52 Pythagoras . . . . . 53-67 Distance . . . . . 68-74 Perimeter and Area of Triangles . . . . . 75-85 Triangle Inequalities . . . . . 86-93 Basic Trigonometric Ratios 94-115
OTHER POLYGONS	Interior and Exterior Angles of Other Polygons . . . . . 116-123 Special Quadrilaterals . . . . . 124-139 Perimeter and Area of Other Polygons 140-159

CONICS	Circle Graphs . . . . . 160-168 Graphing Circles . . . . . 169-172 Circumference and Area . . . . . 173-187 Equations of Circles 188-190
SOLIDS AND SIMILARITY	Classifying Solids . . . . . 191-193 Volume . . . . . 194-210 Similarity 211-226
TRANSFORMATIONS	Symmetry . . . . . 227-239 Identifying Transformations . . . . . 240-253 Translations . . . . . 254-261 Dilations . . . . . 262-264 Reflections . . . . . 265-275 Rotations . . . . . 276-278 Compositions of Transformations 279
LOGIC	Logical Reasoning . . . . . 280-299 Contrapositive . . . . . 300-310 Converse and Biconditional . . . . . 311-321 Inverse . . . . . 322-327 Locus . . . . . 328-345 Proofs 346

NUMBERS OPERATIONS AND PROPERTIES

RATIONAL NUMBERS

1. 080208a, P.I. 7.N.17
The number 0.14114111411114 . . . is

[A] rational [B] whole
[C] integral [D] irrational

2. 010632a, P.I. 7.N.2
Write an irrational number and explain why it is irrational.

3. 069923a, P.I. 7.N.2
Which number below is irrational?

$$\sqrt{\frac{4}{9}},\ \sqrt{20},\ \sqrt{121}$$

Why is the number you chose an irrational number?

4. 010416a, P.I. 7.N.2
Which number is irrational?

[A] $\sqrt{8}$ [B] $\sqrt{9}$ [C] $\frac{2}{3}$ [D] 0.3333

5. 060303a, P.I. 7.N.2
Which expression represents an irrational number?

[A] $\sqrt{2}$ [B] 0 [C] $\frac{1}{2}$ [D] 0.17

6. 010219a, P.I. 7.N.2
Which is an irrational number?

[A] 3.14 [B] $\sqrt{3}$ [C] $\sqrt{9}$ [D] $\frac{3}{4}$

7. 060211a, P.I. 7.N.2
Which is an irrational number?

[A] π [B] 0 [C] $-\frac{1}{3}$ [D] $\sqrt{9}$

8. 080523a, P.I. 7.N.2
Which is an irrational number?

[A] π [B] $0.\overline{3}$ [C] $\frac{3}{8}$ [D] $\sqrt{49}$

9. 080718a, P.I. 7.N.2
Which number is irrational?

[A] π [B] $\frac{5}{4}$ [C] $0.\overline{3}$ [D] $\sqrt{121}$

10. 080432a, P.I. 7.N.2
Given: $\frac{\sqrt{99}}{11}$, $\sqrt{164}$, $\sqrt{196}$
Identify the expression that is a rational number and explain why it is rational.

11. 060003a, P.I. 7.N.2
Which number is rational?

[A] $\frac{5}{4}$ [B] π [C] $\sqrt{\frac{3}{2}}$ [D] $\sqrt{7}$

12. 060120a, P.I. 7.N.2
Which is a rational number?

[A] $5\sqrt{9}$ [B] $6\sqrt{2}$ [C] $\sqrt{8}$ [D] π

13. 080102a, P.I. 7.N.2
Which expression is rational?

[A] $\sqrt{3}$ [B] π [C] $\sqrt{\frac{1}{2}}$ [D] $\sqrt{\frac{1}{4}}$

ABSOLUTE VALUE

14. 010518a, P.I. A.N.6
The expression $-|-7|$ is equivalent to

[A] 7 [B] 1 [C] 0 [D] -7

15. 060522a, P.I. A.N.6
If $r = 2$ and $s = -7$, what is the value of $|r| - |s|$?

[A] 5 [B] 9 [C] -9 [D] -5

COMPARING REALS

16. 060433a, P.I. 7.N.3
Kyoko's mathematics teacher gave her the accompanying cards and asked her to arrange the cards in order from least to greatest. In what order should Kyoko arrange the cards?

π	$\sqrt{8}$	$3.\overline{1}$	$2\sqrt{3}$	$2\frac{4}{5}$

17. 010304a, P.I. 7.N.3
In which list are the numbers in order from least to greatest?

[A] $3.2, \pi, 3\frac{1}{3}, \sqrt{3}$ [B] $3.2, 3\frac{1}{3}, \sqrt{3}, \pi$

[C] $\sqrt{3}, 3.2, \pi, 3\frac{1}{3}$ [D] $\sqrt{3}, \pi, 3.2, 3\frac{1}{3}$

18. 080516a, P.I. 7.N.3
Which numbers are arranged from smallest to largest?

[A] $3.14, \frac{22}{7}, \pi, \sqrt{9.1}$

[B] $\sqrt{9.1}, \pi, 3.14, \frac{22}{7}$

[C] $\sqrt{9.1}, 3.14, \frac{22}{7}, \pi$

[D] $\sqrt{9.1}, 3.14, \pi, \frac{22}{7}$

19. 060609a, P.I. 7.N.3
Which list is in order from smallest value to largest value?

[A] $3.1, \pi, \frac{22}{7}, \sqrt{10}$ [B] $3.1, \frac{22}{7}, \pi, \sqrt{10}$

[C] $\sqrt{10}, \frac{22}{7}, \pi, 3.1$ [D] $\pi, \frac{22}{7}, 3.1, \sqrt{10}$

20. 010816a, P.I. 7.N.3
In which group are the numbers arranged in order from smallest value to largest value?

[A] $\sqrt{9.86}, \frac{22}{7}, 3.14, \pi$

[B] $\pi, 3.14, \sqrt{9.86}, \frac{22}{7}$

[C] $\frac{22}{7}, 3.14, \pi, \sqrt{9.86}$

[D] $3.14, \sqrt{9.86}, \pi, \frac{22}{7}$

21. 080621a, P.I. 7.N.3
Which list shows the numbers $|-0.12|, \sqrt{\frac{1}{82}}, \frac{1}{8}, \frac{1}{9}$ in order from smallest to largest?

[A] $|-0.12|, \frac{1}{8}, \frac{1}{9}, \sqrt{\frac{1}{82}}$

[B] $\frac{1}{8}, \frac{1}{9}, \sqrt{\frac{1}{82}}, |-0.12|$

[C] $\sqrt{\frac{1}{82}}, |-0.12|, \frac{1}{9}, \frac{1}{8}$

[D] $\sqrt{\frac{1}{82}}, \frac{1}{9}, |-0.12|, \frac{1}{8}$

22. 010526a, P.I. 7.N.3
Which expression has the *smallest* value?

[A] $-\frac{16}{5}$ [B] $-\pi$

[C] $-\sqrt{10}$ [D] -3.02

23. 010002a, P.I. 7.N.3
Which number has the greatest value?

[A] 1.5 [B] $\frac{\pi}{2}$ [C] $1\frac{2}{3}$ [D] $\sqrt{2}$

24. 010213a, P.I. 7.N.3

Which inequality is true if $x = \frac{3.04}{1.48}$, $y = 1.99 + 0.33$, and $z = (1.3)^3$?

[A] $y < x < z$ [B] $x < z < y$

[C] $x < y < z$ [D] $y < z < x$

25. 080717a, P.I. 7.N.3

If $t < \sqrt{t}$, t could be

[A] 2 [B] 0 [C] $\frac{1}{2}$ [D] 4

26. 069917a, P.I. 7.N.3

If $t^2 < t < \sqrt{t}$, then t could be

[A] $\frac{1}{4}$ [B] 4 [C] $-\frac{1}{4}$ [D] 0

27. 010512a, P.I. 7.N.3

If $x^3 < x < \frac{1}{x}$, then x could be equal to

[A] 1 [B] $\frac{6}{5}$ [C] $\frac{1}{5}$ [D] 5

28. 010120a, P.I. 7.N.3

Let x and y be numbers such that $0 < x < y < 1$, and let $d = x - y$. Which graph could represent the location of d on the number line?

[A]
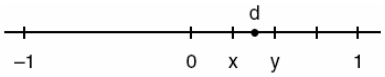

[B]
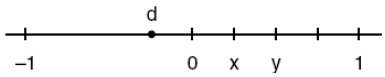

[C]
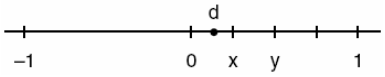

[D]
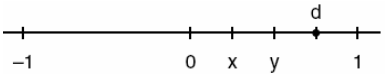

29. 080006a, P.I. 7.N.3

If $a < b$, $c < d$, and *a, b, c,* and *d* are all greater than 0, which expression is always true?

[A] a + c > b + d [B] a - c + b - d = 0

[C] $\frac{a}{d} > \frac{b}{c}$ [D] ac < bd

ORDER OF OPERATIONS

30. 060314a, P.I. 7.N.11

If the expression $3 - 4^2 + \frac{6}{2}$ is evaluated, what would be done *last*?

[A] squaring [B] dividing

[C] adding [D] subtracting

31. 080612a, P.I. 7.N.11

What is the first step in simplifying the expression $(2 - 3 \times 4 + 5)^2$?

[A] square 5 [B] subtract 3 from 2

[C] add 4 and 5 [D] multiply 3 by 4

32. 060217a, P.I. 7.N.11

The expression 15 - 3[2 + 6(-3)] simplifies to

[A] -33 [B] -45 [C] 192 [D] 63

33. 010403a, P.I. 7.N.13

On February 18, from 9 a.m. until 2 p.m., the temperature rose from $-14°$F to $36°$F. What was the total increase in temperature during this time period?

[A] 50° [B] 36° [C] 32° [D] 22°

EVALUATING VARIABLE EXPRESSIONS

34. 060432a, P.I. A.CM.5

Brett was given the problem: "Evaluate $2x^2 + 5$ when $x = 3$." Brett wrote that the answer was 41. Was Brett correct? Explain your answer.

35. 080408a, P.I. 8.N.2
If x = -4 and y = 3, what is the value of $x-3y^2$?

[A] -23 [B] -85 [C] -13 [D] -31

36. 010015a, P.I. 8.N.2
If t = -3, then $3t^2+5t+6$ equals

[A] -6 [B] -36 [C] 18 [D] 6

37. 060726a, P.I. 8.N.2
If a = 3 and b = -1, what is the value of $ab-b^2$?

[A] -4 [B] -2 [C] 2 [D] 4

38. 010406a, P.I. 8.N.2
What is the value of $\frac{x^2-4y}{2}$, if $x=4$ and $y=-3$?

[A] 10 [B] -2 [C] 2 [D] 14

39. 080617a, P.I. 8.N.2
If x = 4 and y = -2, the value of $\frac{1}{2}xy^2$ is

[A] 32 [B] -4 [C] -8 [D] 8

IDENTIFYING PROPERTIES

40. 010812a, P.I. A.N.1
Which property is represented by the statement $\frac{1}{2}(6a+4b)=3a+2b$?

[A] distributive [B] identity
[C] commutative [D] associative

41. 060714a, P.I. A.N.1
Which property is illustrated by the equation $\frac{3}{2}x+0=\frac{3}{2}x$?

[A] additive inverse property
[B] commutative property of addition
[C] additive identity property
[D] distributive property

42. 010720a, P.I. A.N.1
If M and A represent integers, $M+A=A+M$ is an example of which property?

[A] distributive [B] associative
[C] closure [D] commutative

43. 080601a, P.I. A.N.1
While solving the equation $4(x+2)=28$, Becca wrote $4x+8=28$. Which property did she use?

[A] commutative [B] distributive
[C] identity [D] associative

44. 080504a, P.I. A.N.1
The equation $*(\Delta+\Diamond)=*\Delta+*\Diamond$ is an example of the

[A] associative law [B] distributive law
[C] transitive law [D] commutative law

45. 060413a, P.I. A.N.1
Which property of real numbers is illustrated by the equation $-\sqrt{3}+\sqrt{3}=0$

[A] additive identity
[B] commutative property of addition
[C] associative property of addition
[D] additive inverse

46. 060306a, P.I. A.N.1
Tori computes the value of 8×95 in her head by thinking $8(100-5)=8\times 100-8\times 5$.
Which number property is she using?

[A] distributive [B] commutative

[C] closure [D] associative

PROPERTIES OF REALS

47. 060424a, P.I. A.N.1
Which expression is an example of the associative property?

[A] $x\cdot 1=x$

[B] $(x+y)+z=x+(y+z)$

[C] $x(y+z)=xy+xz$

[D] $x+y+z=z+y+x$

48. 010428a, P.I. A.N.1
Which equation illustrates the associative property of addition?

[A] $3(x + 2) = 3x + 6$

[B] $x + y = y + x$

[C] $(3 + x) + y = 3 + (x + y)$

[D] $3 + x = 0$

49. 080725a, P.I. A.N.1
Which equation illustrates the associative property?

[A] $(a+b)+c=a+(b+c)$

[B] $a(b+c)=(ab)+(ac)$

[C] $a(1)=a$ [D] $a+b=b+a$

50. 060503a, P.I. A.N.1
Which equation illustrates the distributive property?

[A] $a + (b + c) = (a + b) + c$

[B] $5(a + b) = 5a + 5b$

[C] $a + b = b + a$ [D] $a + 0 = a$

51. 060108a, P.I. A.N.1
Which equation illustrates the distributive property for real numbers?

[A] $\frac{1}{3}+\frac{1}{2}=\frac{1}{2}+\frac{1}{3}$

[B] -3(5 + 7) = (-3)(5) + (-3)(7)

[C] $(1.3\times 0.07)\times 0.63=1.3\times(0.07\times 0.63)$

[D] $\sqrt{3}+0=\sqrt{3}$

52. 089907a, P.I. A.N.1
Which equation is an illustration of the additive identity property?

[A] $x-x=0$ [B] $x+0=x$

[C] $x\cdot 1=x$ [D] $x\cdot\frac{1}{x}=1$

53. 060624a, P.I. A.N.1
Which statement best illustrates the additive identity property?

[A] 6 + (-6) = 0 [B] 6(2) = 2(6)

[C] 6 + 0 = 6 [D] 6 + 2 = 2 + 6

54. 010314a, P.I. A.N.1
Which equation illustrates the multiplicative identity element?

[A] $x-x=0$ [B] $x\cdot 1=x$

[C] $x+0=x$ [D] $x\cdot\frac{1}{x}=1$

55. 010207a, P.I. A.N.1
Which expression must be added to $3x$ - 7 to equal 0?

[A] $3x + 7$ [B] $-3x - 7$

[C] $-3x + 7$ [D] 0

56. 060315a, P.I. A.N.1
What is the additive inverse of $\frac{2}{3}$?

[A] $\frac{1}{3}$ [B] $\frac{3}{2}$ [C] $-\frac{2}{3}$ [D] $-\frac{3}{2}$

57. 010821a, P.I. A.N.1

The additive inverse of $\frac{1}{a}$ is

[A] $-a$ [B] $-\frac{1}{a}$ [C] a [D] 0

58. 060011a, P.I. A.N.1

If $a \neq 0$ and the sum of x and $\frac{1}{a}$ is 0, then

[A] $x = -a$ [B] $x = a$

[C] $x = -\frac{1}{a}$ [D] $x = 1 - a$

59. 010516a, P.I. A.N.1

What is the multiplicative inverse of $\frac{3}{4}$?

[A] -1 [B] $-\frac{3}{4}$ [C] $\frac{4}{3}$ [D] $-\frac{4}{3}$

60. 010730a, P.I. A.N.1

The multiplicative inverse of $-\frac{1}{3}$ is

[A] $-\frac{1}{3}$ [B] -3 [C] 3 [D] $\frac{1}{3}$

61. 010630a, P.I. A.N.1

Which equation illustrates the multiplicative inverse property?

[A] $1 \cdot 0 = 0$ [B] $1 \cdot x = x$

[C] $x \cdot \frac{1}{x} = 1$ [D] $-1 \cdot x = -x$

62. 080115a

If $a + b$ is less than $c + d$, and $d + e$ is less than $a + b$, then e is

[A] less than c [B] equal to c

[C] greater than d [D] less than d

63. 060224a, P.I. A.N.1

An addition table for a subset of real numbers is shown below. Which number is the identity element? Explain your answer.

+	0	1	2	3
0	0	1	2	3
1	1	2	3	4
2	2	3	4	0
3	3	4	0	1

64. 080112a, P.I. A.N.1

The operation element @ is determined by the following table:

@	a	b	c
a	a	b	c
b	b	c	a
c	c	a	b

What is the identity element of this operation?

[A] a and b [B] c

[C] b, only [D] a, only

65. 080514a, P.I. A.N.1

What is the identity element for ♣ in the accompanying table?

♣	r	s	t	u
r	t	r	u	s
s	r	s	t	u
t	u	t	s	r
u	s	u	r	t

[A] r [B] t [C] u [D] s

66. 080222a, P.I. A.N.1
In the addition table for a subset of real numbers shown below, which number is the inverse of 3? Explain your answer.

⊕	1	2	3	4
1	2	3	4	1
2	3	4	1	2
3	4	1	2	3
4	1	2	3	4

67. 080010a, P.I. A.N.1
The operation * for the set $\{p,r,s,v\}$ is defined in the accompanying table. What is the inverse element of r under the operation *?

*	p	r	s	v
p	s	v	p	r
r	v	p	r	s
s	p	r	s	v
v	r	s	v	p

[A] v [B] s [C] p [D] r

PROPERTIES OF INTEGERS

68. 010824a, P.I. A.A.1
The larger of two consecutive integers is represented by $x+4$. Which expression represents the *smaller* integer?

[A] $x+5$ [B] $x+2$
[C] $x+6$ [D] $x+3$

69. 010006a, P.I. A.A.1
If the number represented by n-3 is an odd integer, which expression represents the next greater odd integer?

[A] n - 2 [B] n - 1 [C] n - 5 [D] n + 1

70. 010506a, P.I. A.A.1
If $n+4$ represents an odd integer, the next larger odd integer is represented by

[A] $n+6$ [B] $n+3$
[C] $n+2$ [D] $n+5$

71. 080716a, P.I. A.A.1
In the Ambrose family, the ages of the three children are three consecutive even integers. If the age of the youngest child is represented by $x+3$, which expression represents the age of the oldest child?

[A] $x+6$ [B] $x+7$
[C] $x+8$ [D] $x+5$

72. 010712a, P.I. A.A.1
Which expression represents the product of two consecutive odd integers, where n is an odd integer?

[A] $n(n+2)$ [B] $n(n+3)$
[C] $2n+1$ [D] $n(n+1)$

73. 080113a, P.I. 7.N.11
If n represents an odd number, which computation results in an answer that is an even number?

[A] $3\times n+1$ [B] $2\times n-1$
[C] $2\times n+1$ [D] $3\times n-2$

74. 060113a, P.I. 7.N.11
If a is an odd number, b an even number, and c an odd number, which expression will always be equivalent to an odd number?

[A] $ac(b)^0$ [B] $a(bc)$
[C] $ac(b)^2$ [D] $ac(b)^1$

75. 060525a, P.I. 7.N.11
If a and b are both odd integers, which expression must always equal an odd integer?

[A] $a-b$ [B] $a\cdot b$ [C] $a+b$ [D] $\frac{a}{b}$

76. 010107a, P.I. A.N.1
If a and b are integers, which equation is always true?

[A] $a+b=b+a$ [B] $\frac{a}{b}=\frac{b}{a}$

[C] $a+2b=b+2a$ [D] $a-b=b-a$

77. 080129a, P.I. A.N.1
Ramón said that the set of integers is *not* closed for one of the basic operations (addition, subtraction, multiplication, or division). You want to show Ramón that his statement is correct. For the operation for which the set of integers is *not* closed, write an example using:
o a positive even integer and a zero
o a positive and a negative even integer
o two negative even integers
Be sure to explain why *each* of your examples illustrates that the set of integers is *not* closed for that operation.

78. 010217a, P.I. A.N.1
Which set is closed under division?

[A] whole numbers [B] counting numbers

[C] integers [D] {1}

GRAPHS & STATISTICS

FREQUENCY HISTOGRAMS, BAR GRAPHS AND TABLES

79.

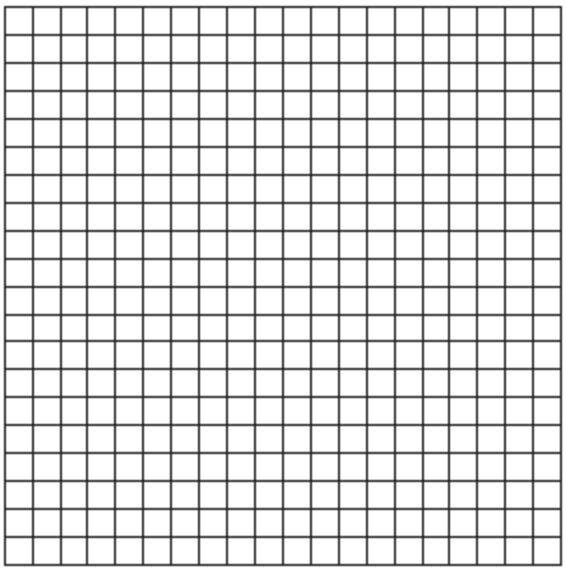

080437a, P.I. A.S.5
The following set of data represents the scores on a mathematics quiz:
58, 79, 81, 99, 68, 92, 76, 84, 53, 57, 81, 91, 77, 50, 65, 57, 51, 72, 84, 89
Complete the frequency table below and, on the accompanying grid, draw and label a frequency histogram of these scores.

Mathematics Quiz Scores

Interval	Tally	Frequency
50–59		
60–69		
70–79		
80–89		
90–99		

80.

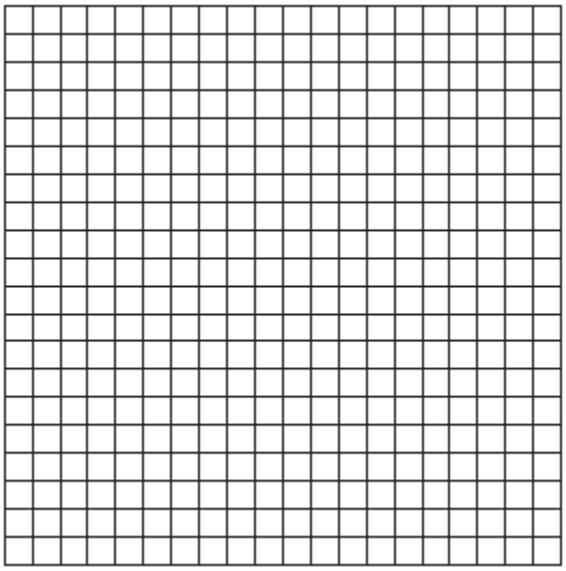

060033a, P.I. A.S.5
The scores on a mathematics test were 70, 55, 61, 80, 85, 72, 65, 40, 74, 68, and 84. Complete the accompanying table, and use the table to construct a frequency histogram for these scores.

Score	Tally	Frequency
40–49		
50–59		
60–69		
70–79		
80–89		

81.

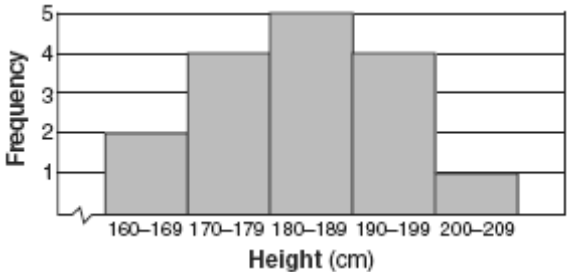

010504a, P.I. A.S.9
The accompanying histogram shows the heights of the students in Kyra's health class.

What is the total number of students in the class?

[A] 15 [B] 16 [C] 5 [D] 209

82. 010334a, P.I. A.S.5
Sarah's mathematics grades for one marking period were 85, 72, 97, 81, 77, 93, 100, 75, 86, 70, 96, and 80.

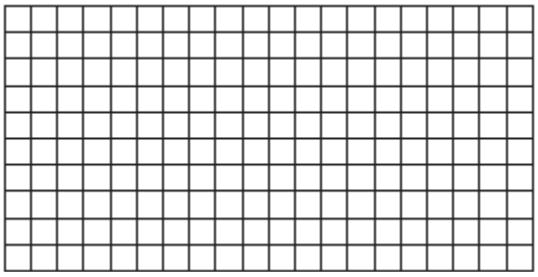

a Complete the tally sheet and frequency table below, and construct and label a frequency histogram for Sarah's grades using the accompanying grid.

Interval (grades)	Tally	Frequency
61–70		
71–80		
81–90		
91–100		

b Which interval contains the 75th percentile (upper quartile)?

83. 010032a, P.I. A.S.5
In the time trials for the 400-meter run at the state sectionals, the 15 runners recorded the times shown in the table below.

400-Meter Run	
Time (sec)	Frequency
50.0–50.9	
51.0–51.9	II
52.0–52.9	~~IIII~~ I
53.0–53.9	III
54.0–54.9	IIII

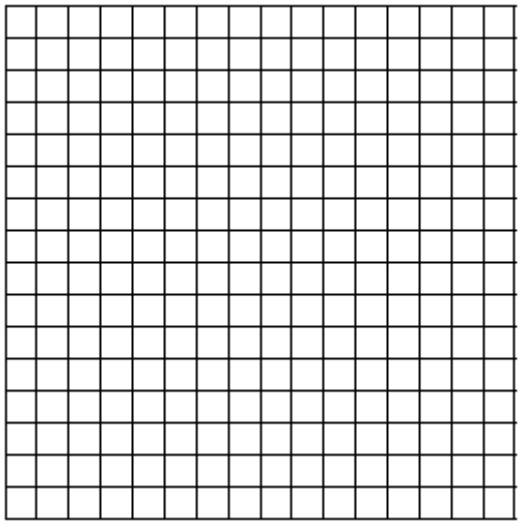

a Using the data from the frequency column, draw a frequency histogram on the grid provided below.

b What percent of the runners completed the time trial between 52.0 and 53.9 seconds?

84. 080134a, P.I. A.S.5

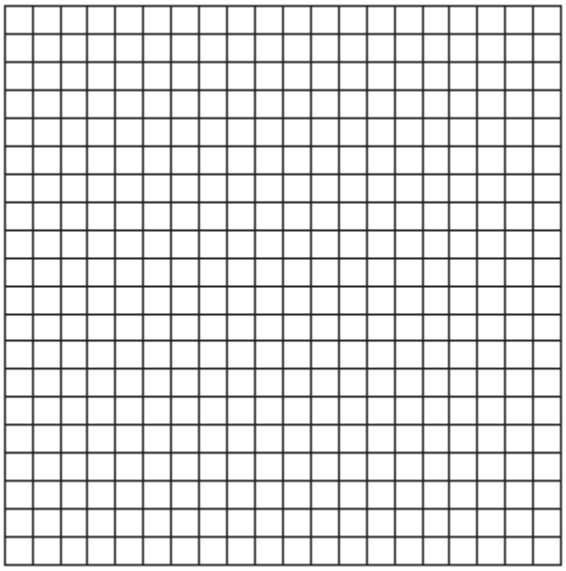

The following data consists of the weights, in pounds, of 30 adults:
195, 206, 100, 98, 150, 210, 195, 106, 195, 168, 180, 212, 104, 195, 100,
216, 195, 209, 112, 99, 206, 116, 195, 100, 142, 100, 135, 98, 160, 155
Using the data, complete the accompanying cumulative frequency table and construct a cumulative frequency histogram on the grid below.

Interval	Frequency	Cumulative Frequency
51–100		
101–150		
151–200		
201–250		

85. 010739a, P.I. A.S.5

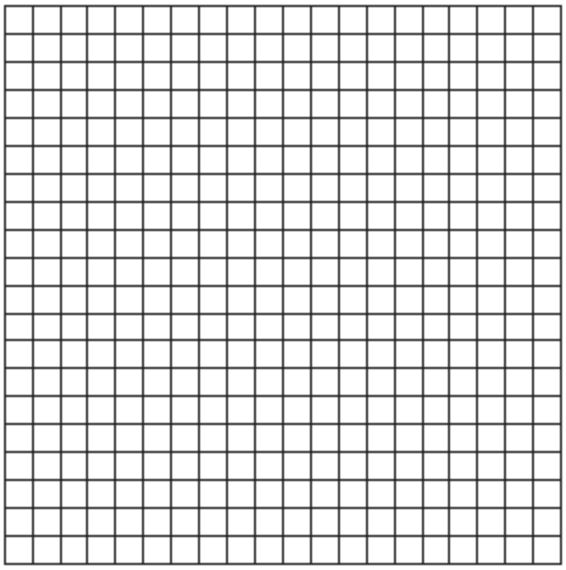

The accompanying table shows the weights, in pounds, for the students in an algebra class. Using the data, complete the cumulative frequency table and construct a cumulative frequency histogram on the grid below.

Interval	Frequency	Cumulative Frequency
91–100	6	
101–110	3	
111–120	0	
121–130	3	
131–140	0	
141–150	2	
151–160	2	

86. 060401a, P.I. A.S.9
The test scores for 10 students in Ms. Sampson's homeroom were 61, 67, 81, 83, 87, 88, 89, 90, 98, and 100. Which frequency table is accurate for this set of data?

[A]

Interval	Frequency
61–70	2
71–80	0
81–90	8
91–100	10

[B]

Interval	Frequency
61–70	2
71–80	2
81–90	7
91–100	10

[C]

Interval	Frequency
61–70	2
71–80	0
81–90	6
91–100	2

[D]

Interval	Frequency
61–70	2
71–80	2
81–90	8
91–100	10

BOX-AND-WHISKER PLOTS

87. 060220a

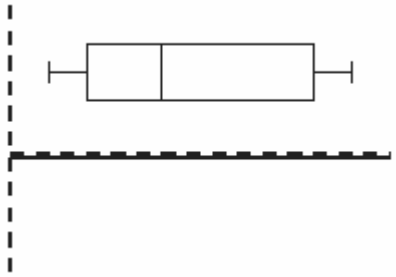

The accompanying diagram is an example of which type of graph?

[A] box-and-whisker plot [B] bar graph
[C] stem-and-leaf plot [D] histogram

88. 010301a, P.I. A.S.6

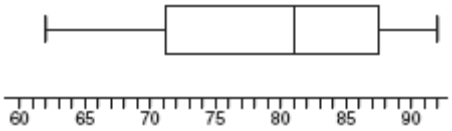

The accompanying diagram shows a box-and-whisker plot of student test scores on last year's Mathematics A midterm examination.

What is the median score?

[A] 92 [B] 71 [C] 62 [D] 81

89.

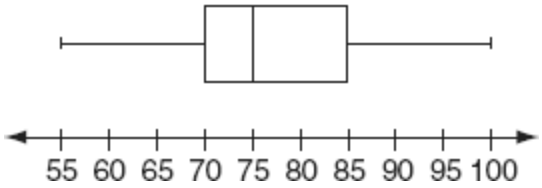

060610a, P.I. A.S.6
The accompanying box-and-whisker plot represents the scores earned on a science test.

What is the median score?

[A] 85 [B] 70 [C] 75 [D] 77

STEM-AND-LEAF PLOTS

90.

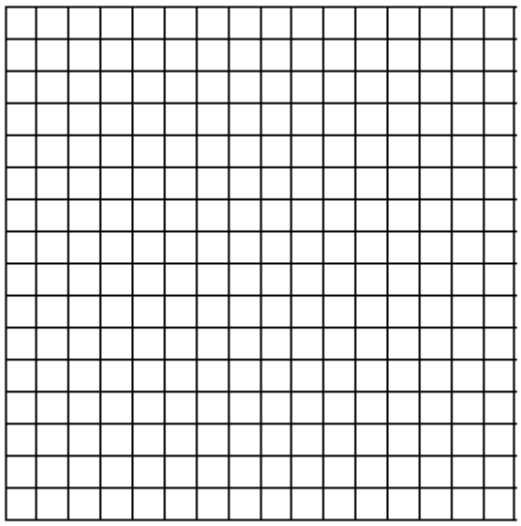

010132a, P.I. A.S.5
On a science quiz, 20 students received the following scores: 100, 95, 95, 90, 85, 85, 85, 80, 80, 80, 80, 75, 75, 75, 70, 70, 65, 65, 60, 55. Construct a statistical graph, such as a histogram or a stem-and-leaf plot, to display this data. [*Be sure to title the graph and label all axes or parts used*.]

91. 010535a
Construct a stem-and-leaf plot listing the scores below in order from lowest to highest.
15, 25, 28, 32, 39, 40, 43, 26, 50, 75, 65, 19, 55, 72, 50

92. 060321a, P.I. 6.S.5
The student scores on Mrs. Frederick's mathematics test are shown on the stem-and-leaf plot below.

4	3
6	0 5 5 7 9
7	2 5 6 8 9 9 9
9	0 1 2 5 9

Key: 4 | 3 = 43 points

Find the median of these scores.

93. 080714a, P.I. 6.S.5
The accompanying stem-and-leaf plot represents Ben's test scores this year.

6	5 8
7	2 3 3 3 3 9
8	1 3 3 6 7
9	6 9 9

Key: 7 | 2 = 72

What is the median score for this set of data?

[A] 73 [B] 81 [C] 80 [D] 79

94. 060509a, P.I. 6.S.5
Jorge made the accompanying stem-and-leaf plot of the weights, in pounds, of each member of the wrestling team he was coaching.

Stem	Leaf
10	9
11	
12	3 8
13	2 4 4 6 8
14	1 3 5 5 9
15	2 3 7 7 9
16	1 3 7 8 8 8 9
17	3 8

Key: 16 | 1 = 161

What is the mode of the weights?

[A] 150 [B] 152 [C] 145 [D] 168

VENN DIAGRAMS

95.

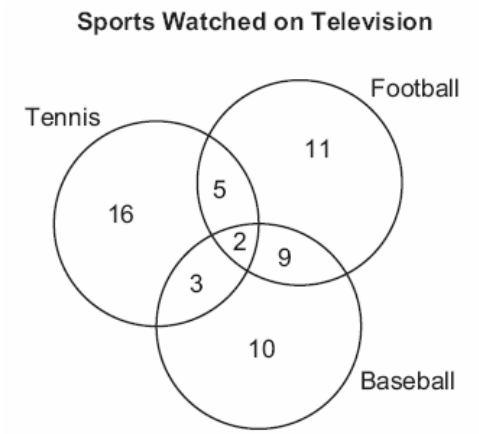

060203a, P.I. A.RP.11
The accompanying diagram shows the results of a survey asking which sports the members of the Key Club watch on television.

Which statement or statements are true?
I The most watched sport is tennis.
II The least watched sport is baseball.
III More Key Club members watch tennis than football.

[A] II and III, only [B] I, only
[C] I and II, only [D] II, only

96.

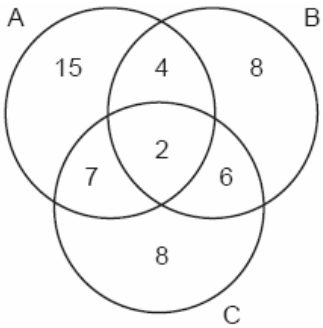

060026a, P.I. A.RP.11
The accompanying Venn diagram shows the number of students who take various courses. All students in circle A take mathematics. All in circle B take science. All in circle C take technology. What percentage of the students take mathematics or technology?

97.

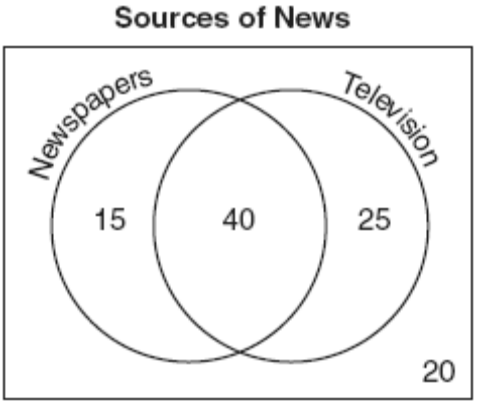

010621a, P.I. A.RP.11
The accompanying Venn diagram shows the results of a survey asking 100 people if they get news by reading newspapers or by watching television.

What is the probability that a person selected at random from this survey does *not* claim television as a source of getting the news?

[A] $\frac{55}{100}$ [B] $\frac{15}{100}$ [C] $\frac{35}{100}$ [D] $\frac{75}{100}$

98. 080117a, P.I. A.RP.11
In a class of 450 students, 300 are taking a mathematics course and 260 are taking a science course. If 140 of these students are taking both courses, how many students are not taking either of these courses?

[A] 110 [B] 30 [C] 140 [D] 40

99. 069919a, P.I. A.RP.11
In a class of 50 students, 18 take music, 26 take art, and 2 take both art and music. How many students in the class are not enrolled in either music or art?

[A] 8 [B] 16 [C] 6 [D] 24

100. 060436a, P.I. A.RP.11
The senior class at South High School consists of 250 students. Of these students, 130 have brown hair, 160 have brown eyes, and 90 have both brown hair and brown eyes. How many members of the senior class have *neither* brown hair *nor* brown eyes?

101. 080226a, P.I. A.RP.11
In a telephone survey of 100 households, 32 households purchased Brand A cereal and 45 purchased Brand B cereal. If 10 households purchased both items, how many of the households surveyed did *not* purchase either Brand A or Brand B cereal?

102. 060533a, P.I. A.RP.11
In a survey of 400 teenage shoppers at a large mall, 240 said they shopped at Abernathy's, 210 said they shopped at Bongo Republic, and 90 said they shopped at both stores. How many of the teenage shoppers surveyed did not shop at either store?

103. 080631a, P.I. A.RP.11
In Clark Middle School, there are 60 students in seventh grade. If 25 of these students take art only, 18 take music only, and 9 do not take either art or music, how many take both art and music?

104. 010815a, P.I. A.RP.11
A school newspaper took a survey of 100 students. The results of the survey showed that 43 students are fans of the Buffalo Bills, 27 students are fans of the New York Jets, and 48 students do not like either team. How many of the students surveyed are fans of *both* the Buffalo Bills and the New York Jets?

[A] 52 [B] 18 [C] 16 [D] 70

105. 010434a, P.I. A.RP.11
A car dealer has 22 vehicles on his lot. If 8 of the vehicles are vans and 6 of the vehicles are red, and 10 vehicles are neither vans nor red, how many red vans does he have on his lot?

106. 060121a, P.I. A.RP.11
A school district offers hockey and basketball. The result of a survey of 300 students showed:
120 students play hockey, only
90 students play basketball, only
30 students do not participate in either sport
Of those surveyed, how many students play both hockey and basketball?

107. 080419a, P.I. A.RP.11
Seventy-eight students participate in one or more of three sports: baseball, tennis, and golf. Four students participate in all three sports; five play both baseball and golf, only; two play both tennis and golf, only; and three play both baseball and tennis, only. If seven students play only tennis and one plays only golf, what is the total number of students who play only baseball?

[A] 44 [B] 56 [C] 60 [D] 12

108. 080532a, P.I. A.RP.11
There are 30 students on a school bus. Of these students, 24 either play in the school band or sing in the chorus. Six of the students play in the school band but do not sing in the chorus. Fourteen of the students sing in the chorus and also play in the school band. How many students on the school bus sing in the chorus but do not play in the band?

109. 060732a, P.I. A.RP.11
Jose surveyed 20 of his friends to find out what equipment they use to play recorded movies. He found that 12 of his friends have only DVD players, 5 have both DVD players and VCRs, and 2 have neither type of player. The rest of his friends have only VCRs. What is the total number of his friends that have VCRs?

110. 010519a, P.I. A.RP.11
In Ms. Wright's English class, 16 students are in band, 7 students play sports, 3 students participate in both activities, and 9 students are not in band and do not play sports. How many students are in Ms. Wright's English class?

[A] 10 [B] 26 [C] 29 [D] 7

RELATING GRAPHS TO EVENTS

111.

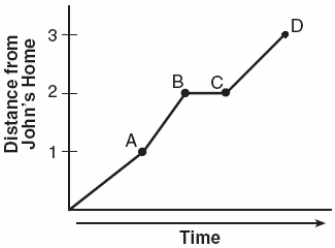

010412a, P.I. 8.A.3
John left his home and walked 3 blocks to his school, as shown in the accompanying graph.

What is one possible interpretation of the section of the graph from point *B* to point *C*?

[A] John reached the top of a hill and began walking on level ground.

[B] John waited before crossing a busy street.

[C] John arrived at school and stayed throughout the day.

[D] John returned home to get his mathematics homework.

112.

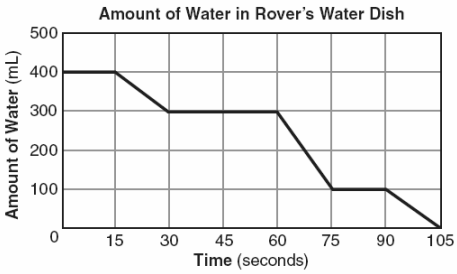

080410a, P.I. 8.A.3
The accompanying graph shows the amount of water left in Rover's water dish over a period of time.

How long did Rover wait from the end of his first drink to the start of his second drink of water?

[A] 75 sec [B] 60 sec

[C] 10 sec [D] 30 sec

113.

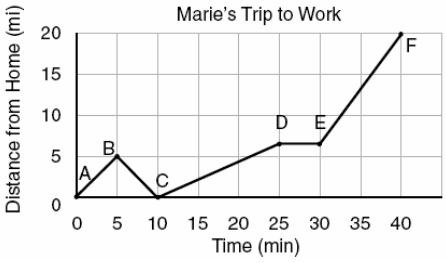

010121a, P.I. 8.A.3
The accompanying graph shows Marie's distance from home (*A*) to work (*F*) at various times during her drive.

a Marie left her briefcase at home and had to return to get it. State which point represents when she turned back around to go home and explain how you arrived at that conclusion.
b Marie also had to wait at the railroad tracks for a train to pass. How long did she wait?

CENTRAL TENDENCY

114. 080501a, P.I. A.S.4
The weights of all the students in grade 9 are arranged from least to greatest. Which statistical measure separates the top half of this set of data from the bottom half?

[A] median [B] mode

[C] mean [D] average

115. 080402a, P.I. 6.S.5
Rosario and Enrique are in the same mathematics class. On the first five tests, Rosario received scores of 78, 77, 64, 86, and 70. Enrique received scores of 90, 61, 79, 73, and 87. How much higher was Enrique's average than Rosario's average?

[A] 3 points [B] 4 points

[C] 2 points [D] 15 points

116. 080008a, P.I. A2.S.3
On an English examination, two students received scores of 90, five students received 85, seven students received 75, and one student received 55. The average score on this examination was

[A] 75 [B] 76 [C] 79 [D] 77

117. 080535a, P.I. 6.S.5
Seth bought a used car that had been driven 20,000 miles. After he owned the car for 2 years, the total mileage of the car was 49,400. Find the average number of miles he drove *each month* during those 2 years.

118. 010005a, P.I. 6.S.5
What was the median high temperature in Middletown during the 7-day period shown in the table below?

Daily High Temperature in Middletown	
Day	Temperature (°F)
Sunday	68
Monday	73
Tuesday	73
Wednesday	75
Thursday	69
Friday	67
Saturday	63

[A] 73 [B] 70 [C] 69 [D] 75

119. 060637a, P.I. 6.S.5
Sara's test scores in mathematics were 64, 80, 88, 78, 60, 92, 84, 76, 86, 78, 72, and 90. Determine the mean, the median, and the mode of Sara's test scores.

120.

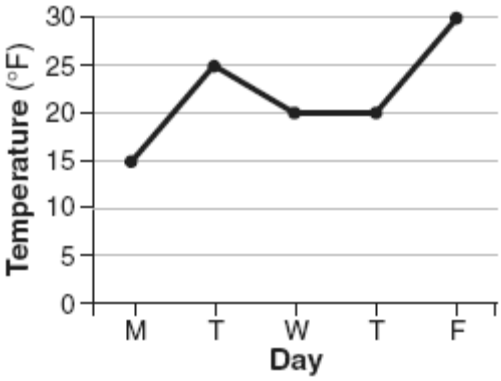

080608a, P.I. 6.S.5
The accompanying graph shows the high temperatures in Elmira, New York, for a 5-day period in January.

Which statement describes the data?

[A] median = mean [B] mean = mode

[C] mean < mode [D] median = mode

121. 010118a, P.I. 6.S.5
From January 3 to January 7, Buffalo recorded the following daily high temperatures: 5°, 7°, 6°, 5°, and 7°. Which statement about the temperatures is true?

[A] median = mode [B] mean = median

[C] mean = mode [D] mean < median

122. 010315a, P.I. 6.S.5
The ages of five children in a family are 3, 3, 5, 8, and 18. Which statement is true for this group of data?

[A] median > mean [B] mode > mean

[C] median = mode [D] mean > median

123. 010618a, P.I. 6.S.5
Melissa's test scores are 75, 83, and 75. Which statement is true about this set of data?

[A] mean < mode [B] mode < median

[C] mode = median [D] mean = median

AVERAGE KNOWN WITH MISSING DATA

124. 069929a, P.I. A.A.6
The mean (average) weight of three dogs is 38 pounds. One of the dogs, Sparky, weighs 46 pounds. The other two dogs, Eddie and Sandy, have the same weight. Find Eddie's weight.

125. 089913a, P.I. A.A.6
If 6 and x have the same mean (average) as 2, 4, and 24, what is the value of x?

[A] 14 [B] 5 [C] 10 [D] 36

126. 010432a, P.I. A.A.6
TOP Electronics is a small business with five employees. The mean (average) weekly salary for the five employees is $360. If the weekly salaries of four of the employees are $340, $340, $345, and $425, what is the salary of the fifth employee?

127. 060204a, P.I. A.A.6
During each marking period, there are five tests. If Vanita needs a 65 average to pass this marking period and her first four grades are 60, 72, 55, and 80, what is the *lowest* score she can earn on the last test to have a passing average?

[A] 80 [B] 58 [C] 65 [D] 100

128. 080110a, P.I. A.A.6
The exact average of a set of six test scores is 92. Five of these scores are 90, 98, 96, 94, and 85. What is the other test score?

[A] 86 [B] 91 [C] 89 [D] 92

129. 010230a, P.I. A.A.6
The students in Woodland High School's meteorology class measured the noon temperature every schoolday for a week. Their readings for the first 4 days were Monday, 56°; Tuesday, 72°; Wednesday, 67°; and Thursday, 61°. If the mean (average) temperature for the 5 days was exactly 63°, what was the temperature on Friday?

130. 060017a, P.I. A.A.6
For five algebra examinations, Maria has an average of 88. What must she score on the sixth test to bring her average up to exactly 90?

[A] 92 [B] 98 [C] 100 [D] 94

131. 010026a, P.I. A.A.6
Judy needs a mean (average) score of 86 on four tests to earn a midterm grade of B. If the mean of her scores for the first three tests was 83, what is the *lowest* score on a 100-point scale that she can receive on the fourth test to have a midterm grade of B?

132. 060703a, P.I. A.A.6
In his first three years coaching baseball at High Ridge High School, Coach Batty's team won 7 games the first year, 16 games the second year, and 4 games the third year. How many games does the team need to win in the fourth year so that the coach's average will be 10 wins per year?

[A] 13 [B] 3 [C] 9 [D] 10

133. 060438a, P.I. A.A.6
On the first six tests in her social studies course, Jerelyn's scores were 92, 78, 86, 92, 95, and 91. Determine the median and the mode of her scores. If Jerelyn took a seventh test and raised the mean of her scores exactly 1 point, what was her score on the seventh test?

134. 080227a, P.I. A.A.6
Tamika could not remember her scores from five mathematics tests. She did remember that the mean (average) was exactly 80, the median was 81, and the mode was 88. If all her scores were integers with 100 the highest score possible and 0 the lowest score possible, what was the *lowest* score she could have received on any one test?

135. 060738a, P.I. A.A.6
Angelo, Brandon, and Carl work in the same office. Angelo's age is 4 years more than twice Carl's age. Brandon is 5 years younger than Carl. The average of the three ages is 41. Find the age of *each* of the men.

REGRESSION

136.

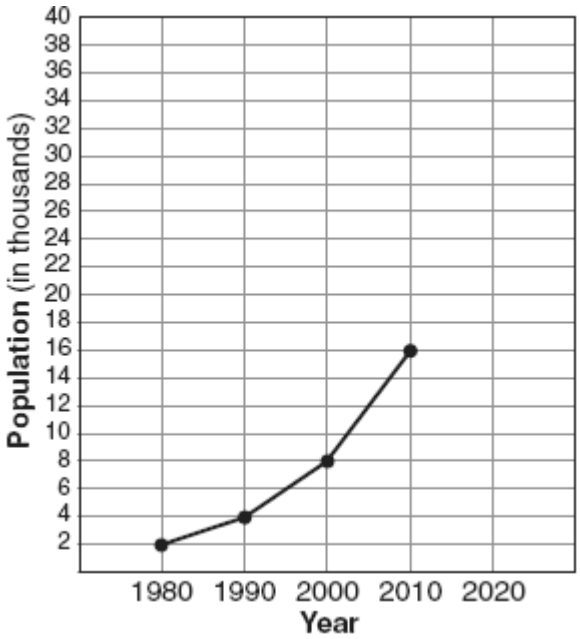

080705a, P.I. A2.S.7
The population growth of Boomtown is shown in the accompanying graph.

If the same pattern of population growth continues, what will the population of Boomtown be in the year 2020?

[A] 20,000 [B] 40,000

[C] 64,000 [D] 32,000

PROBABILITY

THEORETICAL PROBABILITY

137. 060630a, P.I. A.S.20
Which inequality represents the probability, x, of any event happening?

[A] $0 \le x \le 1$ [B] $0 < x < 1$

[C] $x < 1$ [D] $x \ge 0$

138. 010811a, P.I. A.S.20
Which event has a probability of zero?

[A] choosing a triangle that is both isosceles and right

[B] choosing a letter from the alphabet that has line symmetry

[C] choosing a pair of parallel lines that have unequal slopes

[D] choosing a number that is greater than 6 and is even

139. 069901a, P.I. A.S.20
A fair coin is thrown in the air four times. If the coin lands with the head up on the first three tosses, what is the probability that the coin will land with the head up on the fourth toss?

[A] $\frac{1}{2}$ [B] $\frac{1}{16}$ [C] $\frac{1}{8}$ [D] 0

140. 010209a, P.I. A.S.20
A fair coin is tossed three times. What is the probability that the coin will land tails up on the second toss?

[A] $\frac{1}{2}$ [B] $\frac{1}{3}$ [C] $\frac{2}{3}$ [D] $\frac{3}{4}$

141. 060712a, P.I. A.S.20
When a fair coin was tossed ten times, it landed heads up the first seven times. What is the probability that on the eighth toss the coin will land with tails up?

[A] $\frac{3}{7}$ [B] $\frac{7}{10}$ [C] $\frac{1}{2}$ [D] $\frac{3}{10}$

142. 010709a, P.I. A.S.20
Seth tossed a fair coin five times and got five heads. The probability that the next toss will be a tail is

[A] 0 [B] $\frac{5}{6}$ [C] $\frac{1}{6}$ [D] $\frac{1}{2}$

143. 010832a, P.I. A.S.20
As captain of his football team, Jamal gets to call heads or tails for the toss of a fair coin at the beginning of each game. At the last three games, the coin has landed with heads up. What is the probability that the coin will land with heads up at the next game? Explain your answer.

144. 060415a, P.I. A.S.20
Mary chooses an integer at random from 1 to 6. What is the probability that the integer she chooses is a prime number?

[A] $\frac{3}{6}$ [B] $\frac{2}{6}$ [C] $\frac{5}{6}$ [D] $\frac{4}{6}$

145. 080011a, P.I. A.S.20
A box contains six black balls and four white balls. What is the probability of selecting a black ball at random from the box?

[A] $\frac{1}{10}$ [B] $\frac{6}{4}$ [C] $\frac{6}{10}$ [D] $\frac{4}{6}$

146. 060705a, P.I. A.S.20
A six-sided number cube has faces with the numbers 1 through 6 marked on it. What is the probability that a number less than 3 will occur on one toss of the number cube?

[A] $\frac{1}{6}$ [B] $\frac{4}{6}$ [C] $\frac{2}{6}$ [D] $\frac{3}{6}$

147. 080604a, P.I. A.S.20
The faces of a cube are numbered from 1 to 6. What is the probability of *not* rolling a 5 on a single toss of this cube?

[A] $\frac{1}{5}$ [B] $\frac{4}{5}$ [C] $\frac{1}{6}$ [D] $\frac{5}{6}$

148. 060202a, P.I. A.S.20
If the probability that it will rain on Thursday is $\frac{5}{6}$, what is the probability that it will *not* rain on Thursday?

[A] 1 [B] $\frac{1}{6}$ [C] 0 [D] $\frac{5}{6}$

149. 010805a, P.I. A.S.20
A box contains 6 dimes, 8 nickels, 12 pennies, and 3 quarters. What is the probability that a coin drawn at random is *not* a dime?

[A] $\frac{23}{29}$ [B] $\frac{12}{29}$ [C] $\frac{6}{29}$ [D] $\frac{8}{29}$

150. 010017a, P.I. A.S.20
The party registration of the voters in Jonesville is shown in the table below.

Registered Voters in Jonesville	
Party Registration	**Number of Voters Registered**
Democrat	6,000
Republican	5,300
Independent	3,700

If one of the registered Jonesville voters is selected at random, what is the probability that the person selected is *not* a Democrat?

[A] 0.667 [B] 0.400
[C] 0.600 [D] 0.333

PROBABILITY OF MULTIPLE EVENTS

151. 080430a, P.I. A.S.23
Selena and Tracey play on a softball team. Selena has 8 hits out of 20 times at bat, and Tracey has 6 hits out of 16 times at bat. Based on their past performance, what is the probability that both girls will get a hit next time at bat?

[A] 1 [B] $\frac{31}{40}$ [C] $\frac{48}{320}$ [D] $\frac{14}{36}$

152. 060305a, P.I. A.S.23
Bob and Laquisha have volunteered to serve on the Junior Prom Committee. The names of twenty volunteers, including Bob and Laquisha, are put into a bowl. If two names are randomly drawn from the bowl without replacement, what is the probability that Bob's name will be drawn first and Laquisha's name will be drawn second?

[A] $\frac{2}{20}$ [B] $\frac{2}{20!}$
[C] $\frac{1}{20}\cdot\frac{1}{20}$ [D] $\frac{1}{20}\cdot\frac{1}{19}$

153. 010525a, P.I. A.S.23
A student council has seven officers, of which five are girls and two are boys. If two officers are chosen at random to attend a meeting with the principal, what is the probability that the first officer chosen is a girl and the second is a boy?

[A] $\frac{7}{14}$ [B] $\frac{2}{7}$ [C] $\frac{10}{42}$ [D] $\frac{7}{13}$

154. 060529a, P.I. A.S.23
The probability that the Cubs win their first game is $\frac{1}{3}$. The probability that the Cubs win their second game is $\frac{3}{7}$. What is the probability that the Cubs win both games?

[A] $\frac{1}{7}$ [B] $\frac{2}{5}$ [C] $\frac{6}{7}$ [D] $\frac{16}{21}$

155. 080127a, P.I. A.S.23
There are four students, all of different heights, who are to be randomly arranged in a line. What is the probability that the tallest student will be first in line and the shortest student will be last in line?

156. 060130a, P.I. A.S.23
Mr. Yee has 10 boys and 15 girls in his mathematics class. If he chooses two students at random to work on the blackboard, what is the probability that both students chosen are girls?

GEOMETRIC PROBABILITY

157.

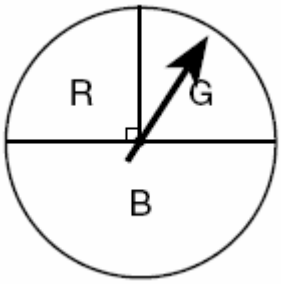

010106a, P.I. A2.S.13
At a school fair, the spinner represented in the accompanying diagram is spun twice.

What is the probability that it will land in section *G* the first time and then in section *B* the second time?

[A] $\frac{1}{4}$ [B] $\frac{1}{2}$ [C] $\frac{1}{16}$ [D] $\frac{1}{8}$

158.

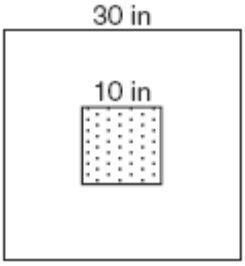

010634a, P.I. A2.S.13
The accompanying diagram shows a square dartboard. The side of the dartboard measures 30 inches. The square shaded region at the center has a side that measures 10 inches. If darts thrown at the board are equally likely to land anywhere on the board, what is the theoretical probability that a dart does *not* land in the shaded region?

159.

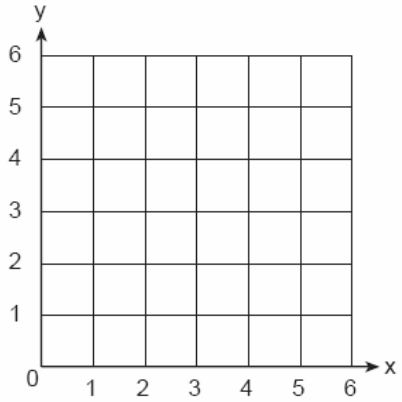

010231a, P.I. A2.S.13
A square dartboard is represented in the accompanying diagram. The entire dartboard is the first quadrant from $x = 0$ to 6 and from $y = 0$ to 6. A triangular region on the dartboard is enclosed by the graphs of the equations $y = 2$, $x = 6$, and $y = x$. Find the probability that a dart that randomly hits the dartboard will land in the triangular region formed by the three lines.

SAMPLE SPACE

160. 010321a, P.I. A.S.19
If Laquisha can enter school by any one of three doors and the school has two staircases to the second floor, in how many different ways can Laquisha reach a room on the second floor? Justify your answer by drawing a tree diagram or listing a sample space.

161. 089922a, P.I. A.S.19
The Grimaldis have three children born in different years.
a Draw a tree diagram or list a sample space to show all the possible arrangements of boy and girl children in the Grimaldi family.
b Using your information from part *a*, what is the probability that the Grimaldis have three boys?

162. 010731a, P.I. A.S.19
Kimberly has three pair of pants: one black, one red, and one tan. She also has four shirts: one pink, one white, one yellow, and one green. Draw a tree diagram or list the sample space showing all possible outfits that she could wear, if an outfit consists of one pair of pants and one shirt. How many different outfits can Kimberly wear?

MULTIPLICATION COUNTING PRINCIPLE

163. 060728a, P.I. A2.S.9
Max goes through the cafeteria line and counts seven different meals and three different desserts that he can choose. Which expression can be used to determine how many different ways Max can choose a meal and a dessert?

[A] ${}_7C_3$ [B] ${}_7P_3$
[C] $7 \bullet 3$ [D] $7! \bullet 3!$

164. 010612a, P.I. A2.S.9
Robin has 8 blouses, 6 skirts, and 5 scarves. Which expression can be used to calculate the number of different outfits she can choose, if an outfit consists of a blouse, a skirt, and a scarf?

[A] $8+6+5$ [B] $8 \cdot 6 \cdot 5$
[C] ${}_{19}C_3$ [D] $8!6!5!$

165. 060607a, P.I. A2.S.9
Leo purchased five shirts, three pairs of pants, and four pairs of shoes. Which expression represents how many different outfits consisting of one shirt, one pair of pants, and one pair of shoes Leo can make?

[A] ${}_{12}C_3$ [B] $5+3+4$
[C] ${}_{12}P_3$ [D] $5 \cdot 3 \cdot 4$

166. 080704a, P.I. A2.S.9
Jen and Barry's ice cream stand has three types of cones, six flavors of ice cream, and four kinds of sprinkles. If a serving consists of a cone, one flavor of ice cream, and one kind of sprinkles, how many different servings are possible?

[A] 72 [B] 90 [C] ${}_{13}C_3$ [D] ${}_{13}P_3$

167. 060403a, P.I. A.N.7
How many different outfits consisting of a hat, a pair of slacks, and a sweater can be made from two hats, three pairs of slacks, and four sweaters?

[A] 29 [B] 24 [C] 12 [D] 9

168. 080204a, P.I. A.N.7
Juan has three blue shirts, two green shirts, seven red shirts, five pairs of denim pants, and two pairs of khaki pants. How many different outfits consisting of one shirt and one pair of pants are possible?

[A] 420 [B] 84 [C] 19 [D] 130

169. 089923a, P.I. A.N.7
Paloma has 3 jackets, 6 scarves, and 4 hats. Determine the number of different outfits consisting of a jacket, a scarf, and a hat that Paloma can wear.

170. 080404a, P.I. A.N.7
The school cafeteria offers five sandwich choices, four desserts, and three beverages. How many different meals consisting of one sandwich, one dessert, and one beverage can be ordered?

[A] 3 [B] 12 [C] 1 [D] 60

171. 010503a, P.I. A.N.7
A deli has five types of meat, two types of cheese, and three types of bread. How many different sandwiches, consisting of one type of meat, one type of cheese, and one type of bread, does the deli serve?

[A] 10 [B] 25 [C] 75 [D] 30

172. 080502a, P.I. A.N.7
Cole's Ice Cream Stand serves sixteen different flavors of ice cream, three types of syrup, and seven types of sprinkles. If an ice cream sundae consists of one flavor of ice cream, one type of syrup, and one type of sprinkles, how many different ice cream sundaes can Cole serve?

[A] 336 [B] 3 [C] 10,836 [D] 26

173. 010405a, P.I. A.N.7
In a school building, there are 10 doors that can be used to enter the building and 8 stairways to the second floor. How many different routes are there from outside the building to a class on the second floor?

[A] 80 [B] 18 [C] 10 [D] 1

174. 060501a, P.I. A.N.7
Jeremy's bedroom has two doors leading into the hallway. His house has four doors leading to the outside. Using the doorways, in how many different ways can Jeremy leave his room and go outside?

[A] 6 [B] 8 [C] 4 [D] 5

175. 080111a, P.I. A.N.7
A certain car comes in three body styles with a choice of two engines, a choice of two transmissions, and a choice of six colors. What is the minimum number of cars a dealer must stock to have one car of every possible combination?

[A] 42 [B] 72 [C] 36 [D] 13

176. 080636a, P.I. A.N.7
Debbie goes to a diner famous for its express lunch menu. The menu has five appetizers, three soups, seven entrees, six vegetables, and four desserts. How many different meals consisting of either an appetizer *or* a soup, one entree, one vegetable, and one dessert can Debbie order?

177. 010218a
When Kimberly bought her new car, she found that there were 72 different ways her car could be equipped. Her choices included four choices of engine and three choices of transmission. If her only other choice was color, how many choices of color did she have?

[A] 6 [B] 12 [C] 60 [D] 65

PERMUTATIONS

178. 080107a, P.I. A.N.6
The value of 5! is

[A] 5 [B] $\frac{1}{5}$ [C] 120 [D] 20

179. 080503a, P.I. A.N.6
The value of $\frac{7!}{3!}$ is

[A] 840 [B] 24 [C] 4 [D] 7

180. 060605a, P.I. A.N.6
What is the value of $\frac{8!}{4!}$?

[A] 4! [B] 2 [C] 2! [D] 1,680

181. 010713a, A2.S.10
Which value is equivalent to ${}_3P_3$?

[A] 3! [B] 9 [C] 27 [D] 1

182. 089917a, P.I. A.N.8
How many different 6-letter arrangements can be formed using the letters in the word "ABSENT," if each letter is used only once?

[A] 720 [B] 6 [C] 46,656 [D] 36

183. 010013a, P.I. A.N.8
How many different 4-letter arrangements can be formed using the letters of the word "JUMP," if each letter is used only once?

[A] 4 [B] 16 [C] 12 [D] 24

184. 060723a, P.I. A.N.8
What is the total number of different four-letter arrangements that can be formed from the letters in the word "VERTICAL," if each letter is used only once in an arrangement?

[A] 1,680 [B] 8
[C] 6,720 [D] 40,320

185. 010829a, P.I. A2.S.10
What is the total number of different seven-letter arrangements that can be formed using the letters in the word "MILLION"?

[A] 30 [B] 1,260 [C] 210 [D] 2,520

186. 080727a, P.I. A2.S.10
Which expression represents the number of different 8-letter arrangements that can be made from the letters of the word "SAVANNAH" if each letter is used only once?

[A] 8! [B] ${}_8P_5$ [C] $\frac{8!}{3!2!}$ [D] $\frac{8!}{5!}$

187. 010114a, P.I. A.N.8
A locker combination system uses three digits from 0 to 9. How many different three-digit combinations with no digit repeated are possible?

[A] 504 [B] 1,000 [C] 30 [D] 720

188. 060016a, P.I. A.N.8
How many different five-digit numbers can be formed from the digits 1, 2, 3, 4, and 5 if each digit is used only once?

[A] 120 [B] 60 [C] 20 [D] 24

189. 060023a, P.I. A.N.8
All seven-digit telephone numbers in a town begin with 245. How many telephone numbers may be assigned in the town if the last four digits do *not* begin or end in a zero?

190. 080616a, P.I. A.N.8
Julia has four different flags that she wants to hang on the wall of her room. How many different ways can the flags be arranged in a row?

[A] 16 [B] 1 [C] 10 [D] 24

191. 010323a, P.I. A.N.8
Six members of a school's varsity tennis team will march in a parade. How many different ways can the players be lined up if Angela, the team captain, is always at the front of the line?

192. 060125a, P.I. A.N.8
There were seven students running in a race. How many different arrangements of first, second, and third place are possible?

193. 080034a, P.I. A.N.8
The telephone company has run out of seven-digit telephone numbers for an area code. To fix this problem, the telephone company will introduce a new area code. Find the number of new seven-digit telephone numbers that will be generated for the new area code if both of the following conditions must be met:
o The first digit cannot be a zero or a one.
o The first three digits cannot be the emergency number (911) or the number used for information (411).

194. 010435a, P.I. A.N.8
In Jackson County, Wyoming, license plates are made with two letters (*A* through *Z*) followed by three digits (0 through 9). The plates are made according to the following restrictions:
o the first letter must be *J* or *W*, and the second letter can be any of the 26 letters in the alphabet
o no digit can be repeated
How many different license plates can be made with these restrictions?

195. 060329a, P.I. A.N.8
A certain state is considering changing the arrangement of letters and numbers on its license plates. The two options the state is considering are:
Option 1: three letters followed by a four-digit number with repetition of both letters and digits allowed
Option 2: four letters followed by a three-digit number without repetition of either letters or digits
[Zero may be chosen as the first digit of the number in either option.]
Which option will enable the state to issue more license plates? How many *more* different license plates will that option yield?

COMBINATIONS

196. 080527a, P.I. A2.S.11
The expression ${}_9C_2$ is equivalent to

[A] ${}_9P_7$ [B] ${}_9P_2$ [C] ${}_9C_7$ [D] $\frac{9!}{2!}$

197. 080720a, P.I. A2.S.11
The expression ${}_8C_3$ is equivalent to

[A] $\frac{8!}{3!}$ [B] ${}_8P_5$ [C] ${}_8P_3$ [D] ${}_8C_5$

198. 010307a, P.I. A2.S.9
There are 12 people on a basketball team, and the coach needs to choose 5 to put into a game. How many different possible ways can the coach choose a team of 5 if each person has an equal chance of being selected?

[A] ${}_5P_{12}$ [B] ${}_{12}P_5$ [C] ${}_5C_{12}$ [D] ${}_{12}C_5$

199. 060426a, P.I. A2.S.11
In a game, each player receives 5 cards from a deck of 52 different cards. How many different groupings of cards are possible in this game?

[A] ${}_{52}C_5$ [B] ${}_{52}P_5$ [C] $\frac{52!}{5!}$ [D] 5!

200. 010515a, P.I. A2.S.11
How many different three-member teams can be selected from a group of seven students?

[A] 5,040 [B] 210 [C] 1 [D] 35

201. 010729a, P.I. A2.S.11
If the Math Olympiad Club consists of eighteen students, how many different teams of four students can be formed for competitions?

[A] 66 [B] 3,060 [C] 73,440 [D] 72

202. 069907a, P.I. A2.S.11
How many different three-member teams can be formed from six students?

[A] 720 [B] 120 [C] 20 [D] 216

203. 060320a, P.I. A2.S.11
How many different five-member teams can be made from a group of eight students, if each student has an equal chance of being chosen?

[A] 56 [B] 6,720 [C] 40 [D] 336

204. 080626a, P.I. A2.S.11
In the next Olympics, the United States can enter four athletes in the diving competition. How many different teams of four divers can be selected from a group of nine divers?

[A] 36 [B] 6,561 [C] 3,024 [D] 126

205. 080025a, P.I. A2.S.11
Alan, Becky, Jesus, and Mariah are four students in the chess club. If two of these students will be selected to represent the school at a national convention, how many combinations of two students are possible?

206. 010424a, P.I. A2.S.11
Five people have volunteered to work on an awards dinner at Madison High School. How many different committees of four can be formed from the five people?

[A] 5 [B] 10 [C] 20 [D] 1

207. 060534a, P.I. A2.S.11
An algebra class of 21 students must send 5 students to meet with the principal. How many different groups of 5 students could be formed from this class?

208. 060114a, P.I. A2.S.11
If there are four teams in a league, how many games will have to be played so that each team plays every other team once?

[A] 8 [B] 6 [C] 3 [D] 16

209. 060632a, P.I. A2.S.11
Five friends met for lunch, and they all shook hands. Each person shook the other person's right hand only once. What was the total number of handshakes?

210. 080126a, P.I. A2.S.11
Megan decides to go out to eat. The menu at the restaurant has four appetizers, three soups, seven entrees, and five desserts. If Megan decides to order an appetizer or a soup, and one entree, and two different desserts, how many different choices can she make?

211. 010628a, P.I. A2.S.9
A committee of five members is to be randomly selected from a group of nine freshmen and seven sophomores. Which expression represents the number of different committees of three freshmen and two sophomores that can be chosen?

[A] ${}_{16}C_3 \cdot {}_{16}C_2$ [B] ${}_9C_3 \cdot {}_7C_2$

[C] ${}_9P_3 \cdot {}_7P_2$ [D] ${}_9C_3 + {}_7C_2$

212. 080229a, P.I. A2.S.11
On a bookshelf, there are five different mystery books and six different biographies. How many different sets of four books can Emilio choose if two of the books must be mystery books and two of the books must be biographies?

213. 010034a, P.I. A2.S.12
Three roses will be selected for a flower vase. The florist has 1 red rose, 1 white rose, 1 yellow rose, 1 orange rose and 1 pink rose from which to choose.
a How many different three rose selections can be formed from the 5 roses?
b What is the probability that 3 roses selected at random will contain 1 red rose, 1 white rose, and 1 pink rose?
c What is the probability that 3 roses selected at random will *not* contain an orange rose?

214. 060034a, P.I. A2.S.12
Paul orders a pizza. Chef Carl randomly chooses two different toppings to put on the pizza from the following: pepperoni, onion, sausage, mushrooms, and anchovies. If Paul will not eat pizza with mushrooms, determine the probability that Paul will *not* eat the pizza Chef Carl has made.

215. 010126a, P.I. A2.S.12
Sal has a small bag of candy containing three green candies and two red candies. While waiting for the bus, he ate two candies out of the bag, one after another, without looking. What is the probability that both candies were the same color?

216. 060234a, P.I. A2.S.12
Alexi's wallet contains four $1 bills, three $5 bills, and one $10 bill. If Alexi randomly removes two bills without replacement, determine whether the probability that the bills will total $15 is greater than the probability that the bills will total $2.

217. 069932a, P.I. A2.S.12
A bookshelf contains six mysteries and three biographies. Two books are selected at random without replacement.
a What is the probability that both books are mysteries?
b What is the probability that one book is a mystery and the other is a biography?

EQUATIONS

SOLVING TWO STEP EQUATIONS

218. 010636a, P.I. A.A.22
Solve for x: $\frac{1}{16}x+\frac{1}{4}=\frac{1}{2}$

219. 080708a, P.I. A.A.22
In the equation $\frac{1}{4}n+5=5\frac{1}{2}$, n is equal to

[A] 2 [B] $\frac{1}{8}$ [C] $\frac{1}{2}$ [D] 8

220. 080219a, P.I. A.A.6
If $2x + 5 = -25$ and $-3m - 6 = 48$, what is the product of x and m?

[A] -270 [B] 270 [C] -33 [D] 3

221. 060519a, P.I. A.A.6
If $-2x+3=7$ and $3x+1=5+y$, the value of y is

[A] 10 [B] 0 [C] 1 [D] -10

222. 080213a, P.I. A.A.6
How many times larger than $\frac{1}{4}x$ is $5x$?

[A] $\frac{4}{5}$ [B] 9 [C] 20 [D] $\frac{5}{4}$

223. 010801a, P.I. A.A.6
Robin spent $17 at an amusement park for admission and rides. If she paid $5 for admission, and rides cost $3 each, what is the total number of rides that she went on?

[A] 2 [B] 12 [C] 4 [D] 9

224. 060409a, P.I. A.A.6
At the beginning of her mathematics class, Mrs. Reno gives a warm-up problem. She says, "I am thinking of a number such that 6 less than the product of 7 and this number is 85." Which number is she thinking of?

[A] 637 [B] 13 [C] 84 [D] $11\frac{2}{7}$

225. 060233a, P.I. A.N.5
Mr. Perez owns a sneaker store. He bought 350 pairs of basketball sneakers and 150 pairs of soccer sneakers from the manufacturers for $62,500. He sold all the sneakers and made a 25% profit. If he sold the soccer sneakers for $130 per pair, how much did he charge for one pair of basketball sneakers?

226. 010733a, P.I. A.A.6
Every month, Omar buys pizzas to serve at a party for his friends. In May, he bought three more than twice the number of pizzas he bought in April. If Omar bought 15 pizzas in May, how many pizzas did he buy in April?

COMBINING LIKE TERMS

227. 080623a
The expression $2x^2 - x^2$ is equivalent to

[A] x^2 [B] 2 [C] x^0 [D] $-2x^4$

228. 060214a, P.I. A.A.22
What is the solution of the equation $3y - 5y + 10 = 36$?

[A] -13 [B] 13 [C] 4.5 [D] 2

229. 010705a, P.I. A.A.22
What is the value of n in the equation $3n - 8 = 32 - n$?

[A] -6 [B] 10 [C] -10 [D] 6

230. 010807a, P.I. A.A.22
What is the value of p in the equation $8p + 2 = 4p - 10$?

[A] 3 [B] -1 [C] 1 [D] -3

231. 060323a, P.I. A.A.22
Solve for m: $0.6m + 3 = 2m + 0.2$

232. 089921a, P.I. A.A.22
Solve for x: $2(x - 3) = 1.2 - x$

233. 060404a, P.I. A.A.22
If $3(x - 2) = 2x + 6$, the value of x is

[A] 20 [B] 12 [C] 0 [D] 5

234. 010401a, P.I. A.A.22
If $2(x + 3) = x + 10$, then x equals

[A] 7 [B] 5 [C] 14 [D] 4

235. 060602a, P.I. A.A.22
What is the value of x in the equation $13x - 2(x + 4) = 8x + 1$?

[A] 2 [B] 3 [C] 1 [D] 4

236. 060634a, P.I. A.A.22
Solve for x: $3.3 - x = 3(x - 1.7)$

237. 010601a, P.I. A.A.22
What is the value of x in the equation $5(2x - 7) = 15x - 10$?

[A] 1 [B] -5 [C] -9 [D] 0.6

238. 060702a, P.I. A.A.22
What is the value of x in the equation $6(x - 2) = 36 - 10x$?

[A] 6 [B] -6 [C] 1.5 [D] 3

239. 080731a, P.I. A.A.22
Solve for x: $5(x - 2) = 2(10 + x)$

240. 060625a, P.I. A.A.17
The expression $\frac{5x}{6} + \frac{x}{4}$ is equivalent to

[A] $\frac{5x}{24}$ [B] $\frac{13x}{12}$ [C] $\frac{3x}{5}$ [D] $\frac{5x^2}{10}$

241. 010719a, P.I. A.A.22
What is the value of x in the equation $\frac{x}{2} + \frac{x}{6} = 2$?

[A] 3 [B] 12 [C] $\frac{1}{4}$ [D] 8

242. 010507a, P.I. A.A.22
What is the solution set of the equation $\frac{x}{5}+\frac{x}{2}=14$?

[A] {49} [B] {4} [C] {20} [D] {10}

243. 060704a, P.I. A.A.22
What is the value of w in the equation $\frac{1}{2}w+7=2w-2$?

[A] 6 [B] 3.6 [C] 2 [D] $3\frac{1}{3}$

244. 080620a, P.I. A.A.22
What is the value of w in the equation $\frac{3}{4}w+8=\frac{1}{3}w-7$?

[A] -0.2 [B] -13.846 [C] 2.4 [D] -36

245. 010204a, P.I. A.A.22
What is the value of x in the equation $\frac{3}{4}x+2=\frac{5}{4}x-6$?

[A] -16 [B] -4 [C] 4 [D] 16

246. 060310a, P.I. A.A.22
If $x + y = 9x + y$, then x is equal to

[A] 0 [B] y [C] 8 [D] $\frac{1}{5}y$

247. 010011a, P.I. A.A.22
If $9x + 2a = 3a - 4x$, then x equals

[A] $\frac{5a}{12}$ [B] $\frac{a}{13}$ [C] a [D] $-a$

248. 060513a, P.I. A.A.22
If $7x+2a=3x+5a$, then x is equivalent to

[A] $\frac{3a}{10}$ [B] $\frac{7a}{4}$ [C] $\frac{7a}{10}$ [D] $\frac{3a}{4}$

249. 069925a, P.I. A.A.6
Sara's telephone service costs $21 per month plus $0.25 for each local call, and long-distance calls are extra. Last month, Sara's bill was $36.64, and it included $6.14 in long-distance charges. How many local calls did she make?

250. 010224a, P.I. A.A.1
Ashanti and Maria went to the store to buy snacks for their back-to-school party. They bought bags of chips, pretzels, and nachos. They bought three times as many bags of pretzels as bags of chips, and two fewer bags of nachos than bags of pretzels. If x represents the number of bags of chips they bought, express, in terms of x, how many bags of snacks they bought in all.

251. 080024a, P.I. A.A.6
The sum of the ages of the three Romano brothers is 63. If their ages can be represented as consecutive integers, what is the age of the middle brother?

252. 060111a, P.I. A.A.6
If one-half of a number is 8 less than two-thirds of the number, what is the number?

[A] 54 [B] 24 [C] 32 [D] 48

253. 060418a, P.I. A.A.6
The number of people on the school board is represented by x. Two subcommittees with an equal number of members are formed, one with $\frac{2}{3}x-5$ members and the other with $\frac{x}{4}$ members. How many people are on the school board?

[A] 12 [B] 8 [C] 4 [D] 20

USING THE DISTRIBUTIVE PROPERTY

254. 080413a, P.I. A.N.1
Which equation illustrates the distributive property of multiplication over addition?

[A] $6(3a + 4b) = 6(4b + 3a)$

[B] $6(3a + 4b) = (3a + 4b)6$

[C] $6(3a + 4b) = 18a + 4b$

[D] $6(3a + 4b) = 18a + 24b$

255. 080015a, P.I. A.A.22
Solve for x: $15x - 3(3x + 4) = 6$

[A] 1 [B] 3 [C] $-\frac{1}{2}$ [D] $\frac{1}{3}$

256. 080406a, P.I. A.A.22
What is the value of n in the equation $0.6(n + 10) = 3.6$?

[A] 4 [B] 5 [C] -4 [D] -0.4

257. 080602a, P.I. A.A.22
What is the value of p in the equation $2(3p - 4) = 10$?

[A] $2\frac{1}{3}$ [B] $\frac{1}{3}$ [C] 3 [D] 1

258. 060406a, P.I. A.A.6
Parking charges at Superior Parking Garage are $5.00 for the first hour and $1.50 for each additional 30 minutes. If Margo has $12.50, what is the maximum amount of time she will be able to park her car at the garage?

[A] $2\frac{1}{2}$ hours [B] $3\frac{1}{2}$ hours

[C] 6 hours [D] $6\frac{1}{2}$ hours

259. 010726a, P.I. A.A.6
Mario paid $44.25 in taxi fare from the hotel to the airport. The cab charged $2.25 for the first mile plus $3.50 for each additional mile. How many miles was it from the hotel to the airport?

[A] 11 [B] 10 [C] 13 [D] 12

260. 010635a, P.I. A.A.6
A candy store sells 8-pound bags of mixed hazelnuts and cashews. If c pounds of cashews are in a bag, the price p of the bag can be found using the formula $p = 2.59c + 1.72(8 - c)$. If one bag is priced at $18.11, how many pounds of cashews does it contain?

TRANSFORMING FORMULAS

261. 080218a, P.I. A.A.23
If $2m + 2p = 16$, p equals

[A] $16 - m$ [B] $8 - m$

[C] $9m$ [D] $16 + 2m$

262. 010116a, P.I. A.A.23
If $bx - 2 = K$, then x equals

[A] $\frac{2-K}{b}$ [B] $\frac{K}{b} + 2$

[C] $\frac{K+2}{b}$ [D] $\frac{K-2}{b}$

263. 060719a, P.I. A.A.23
If $c = 2m + d$, then m is equal to

[A] $\frac{c-d}{2}$ [B] $d - 2c$

[C] $c - \frac{d}{2}$ [D] $\frac{c}{2} - d$

264. 060219a, P.I. A.A.23
If $x = 2a - b^2$, then a equals

[A] $\frac{x-b^2}{2}$ [B] $\frac{b^2-x}{2}$

[C] $\frac{x+b^2}{2}$ [D] $x+b^2$

265. 010421a, P.I. A.A.23
If $2ax - 5x = 2$, then x is equivalent to

[A] $\frac{2}{2a-5}$ [B] $7-2a$

[C] $\frac{2+5a}{2a}$ [D] $\frac{1}{a-5}$

266. 080530a, P.I. A.A.23
If $\frac{x}{4} - \frac{a}{b} = 0,\ b \neq 0,$ then x is equal to

[A] $-\frac{a}{4b}$ [B] $-\frac{4a}{b}$ [C] $\frac{4a}{b}$ [D] $\frac{a}{4b}$

267. 080722a, P.I. A.A.23
Which equation is equivalent to $3x + 4y = 15$?

[A] $y = 15 - 3x$ [B] $y = 3x - 15$

[C] $y = \frac{15-3x}{4}$ [D] $y = \frac{3x-15}{4}$

268. 010310a, P.I. A.A.23
The equation $P = 2L + 2W$ is equivalent to

[A] $2L = \frac{P}{2W}$ [B] $L = \frac{P-2W}{2}$

[C] $L = \frac{P+2W}{2}$ [D] $L = P - W$

269. 010620a, P.I. A.A.23
In the equation $A = p + prt$, t is equivalent to

[A] $\frac{A}{pr} - p$ [B] $\frac{A}{P} - pr$

[C] $\frac{A-p}{pr}$ [D] $\frac{A-pr}{p}$

270. 060617a, P.I. A.A.23
The formula for the volume of a right circular cylinder is $V = \pi r^2 h$. The value of h can be expressed as

[A] $\frac{V}{\pi} r^2$ [B] $V - \pi r^2$

[C] $\frac{\pi r^2}{V}$ [D] $\frac{V}{\pi r^2}$

271. 010710a, P.I. A.A.23
The formula for potential energy is $P = mgh$, where P is potential energy, m is mass, g is gravity, and h is height. Which expression can be used to represent g?

[A] $P - m - h$ [B] $\frac{P}{mh}$

[C] $\frac{P}{m} - h$ [D] $P - mh$

272. 069922a, P.I. A.A.23
Shoe sizes and foot length are related by the formula $S = 3F - 24$, where S represents the shoe size and F represents the length of the foot, in inches.
a Solve the formula for F.
b To the *nearest tenth of an inch*, how long is the foot of a person who wears a size $10\frac{1}{2}$ shoe?

RATE

RATIOS

273. 080002a, P.I. A.A.1
A hockey team played n games, losing four of them and winning the rest. The ratio of games won to games lost is

[A] $\frac{4}{n-4}$ [B] $\frac{n}{4}$ [C] $\frac{n-4}{4}$ [D] $\frac{4}{n}$

274. 060223a, P.I. A.A.26
If the instructions for cooking a turkey state "Roast turkey at 325° for 20 minutes per pound," how many hours will it take to roast a 20-pound turkey at 325°?

275. 010117a, P.I. A.A.26
In a molecule of water, there are two atoms of hydrogen and one atom of oxygen. How many atoms of hydrogen are in 28 molecules of water?

[A] 14 [B] 56 [C] 29 [D] 42

276. 060505a, P.I. A.A.26
A cake recipe calls for 1.5 cups of milk and 3 cups of flour. Seth made a mistake and used 5 cups of flour. How many cups of milk should he use to keep the proportions correct?

[A] 2.25 [B] 2.5 [C] 1.75 [D] 2

277. 069913a, P.I. A.A.26
A total of $450 is divided into equal shares. If Kate receives four shares, Kevin receives three shares, and Anna receives the remaining two shares, how much money did Kevin receive?

[A] $200 [B] $250
[C] $100 [D] $150

278. 069915a, P.I. A.A.26
During a recent winter, the ratio of deer to foxes was 7 to 3 in one county of New York State. If there were 210 foxes in the county, what was the number of deer in the county?

[A] 90 [B] 490 [C] 280 [D] 147

279. 010014a, P.I. A.A.26
Sterling silver is made of an alloy of silver and copper in the ratio of 37:3. If the mass of a sterling silver ingot is 600 grams, how much silver does it contain?

[A] 450 g [B] 555 g
[C] 48.65 g [D] 200 g

280. 010210a, P.I. A.A.26
There are 357 seniors in Harris High School. The ratio of boys to girls is 7:10. How many boys are in the senior class?

[A] 107 [B] 117 [C] 210 [D] 147

281. 089931a, P.I. A.A.26
The profits in a business are to be shared by the three partners in the ratio of 3 to 2 to 5. The profit for the year was $176,500. Determine the number of dollars each partner is to receive.

282. 010331a, P.I. A.A.26
At the Phoenix Surfboard Company, $306,000 in profits was made last year. This profit was shared by the four partners in the ratio 3:3:5:7. How much *more* money did the partner with the largest share make than one of the partners with the smallest share?

CONVERSIONS

283. 010427a, P.I. A.A.1
Which expression represents the number of yards in x feet?

[A] $3x$ [B] $\frac{x}{12}$ [C] $12x$ [D] $\frac{x}{3}$

284. 060014a, P.I. A.A.1
If rain is falling at the rate of 2 inches per hour, how many inches of rain will fall in x minutes?

[A] $2x$ [B] $\frac{x}{30}$ [C] $\frac{30}{x}$ [D] $\frac{60}{x}$

285. 060709a, P.I. A.M.2
Andy is 6 feet tall. If 1 inch equals 2.54 centimeters, how tall is Andy, to the *nearest centimeter*?

[A] 213 [B] 30 [C] 15 [D] 183

286. 060731a, P.I. A.M.2
If a United States dollar is worth $1.41 in Canadian money, how much is $100 in Canadian money worth in United States money, to the *nearest cent*?

287. 060407a, P.I. A.M.2
If the temperature in Buffalo is 23° Fahrenheit, what is the temperature in degrees Celsius? [Use the formula $C = \frac{5}{9}(F - 32)$.]

[A] 45 [B] -45 [C] -5 [D] 5

288. 089908a, P.I. A.M.2
The formula $C = \frac{5}{9}(F - 32)$ can be used to find the Celsius temperature (C) for a given Fahrenheit temperature (F). What Celsius temperature is equal to a Fahrenheit temperature of 77°?

[A] 8° [B] 25° [C] 171° [D] 45°

289. 060021a, P.I. A.M.2
The formula for changing Celsius (C) temperature to Fahrenheit (F) temperature is $F = \frac{9}{5}C + 32$. Calculate, to the *nearest degree*, the Fahrenheit temperature when the Celsius temperature is -8.

290. 010734a, P.I. A.M.2
The formula $C = \frac{5}{9}(F - 32)$ is used to convert Fahrenheit temperature, F, to Celsius temperature, C. What temperature, in degrees Fahrenheit, is equivalent to a temperature of 10° Celsius?

291.

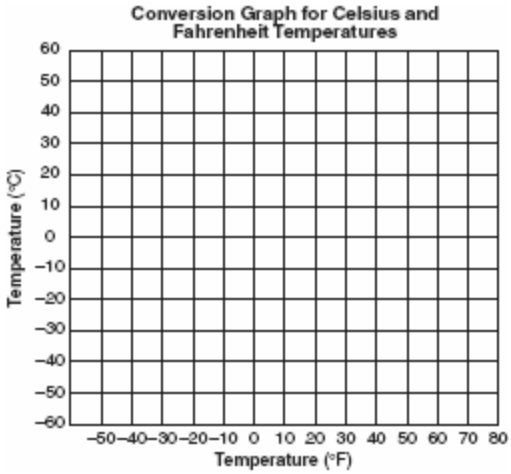

060128a, P.I. A.M.2
Connor wants to compare Celsius and Fahrenheit temperatures by drawing a conversion graph. He knows that $-40°C = -40°F$ and that $20°C = 68°F$. On the accompanying grid, construct the conversion graph and, using the graph, determine the Celsius equivalent of 25°F.

SCALE

292. 080201a, P.I. A.A.26
On a map, 1 centimeter represents 40 kilometers. How many kilometers are represented by 8 centimeters?

[A] 320 [B] 280 [C] 5 [D] 48

293. 010818a, P.I. A.A.26
On a map, 1 inch represents 3 miles. How many miles long is a road that is $2\frac{1}{2}$ inches long on the map?

[A] $7\frac{1}{2}$ [B] $\frac{1}{2}$ [C] $5\frac{1}{2}$ [D] $6\frac{1}{2}$

294. 080223a, P.I. A.A.26
An image of a building in a photograph is 6 centimeters wide and 11 centimeters tall. If the image is similar to the actual building and the actual building is 174 meters wide, how tall is the actual building, in meters?

295. 080603a, P.I. A.A.26
Jordan and Missy are standing together in the schoolyard. Jordan, who is 6 feet tall, casts a shadow that is 54 inches long. At the same time, Missy casts a shadow that is 45 inches long. How tall is Missy?

[A] 86.4 in [B] 5 ft 6 in
[C] 5 ft [D] 38 in

296. 060124a, P.I. A.A.26
If a girl 1.2 meters tall casts a shadow 2 meters long, how many meters tall is a tree that casts a shadow 75 meters long at the same time?

297. 010222a, P.I. A.A.26
A 12-foot tree casts a 16-foot shadow. How many feet tall is a nearby tree that casts a 20-foot shadow at the same time?

FRACTION MADNESS

298. 080114a, P.I. A.N.5
In his will, a man leaves one-half of his money to his wife, one-half of what is then left to his older child, and one-half of what is then left to his younger child. His two cousins divide the remainder equally, each receiving $2,000. What was the total amount of money in the man's will?

[A] $40,000 [B] $16,000
[C] $32,000 [D] $24,000

299. 060116a, P.I. A.N.5
A boy got 50% of the questions on a test correct. If he had 10 questions correct out of the first 12, and $\frac{1}{4}$ of the remaining questions correct, how many questions were on the test?

[A] 24 [B] 16 [C] 26 [D] 28

300. 080228a, P.I. A.N.5
There are 28 students in a mathematics class. If $\frac{1}{4}$ of the students are called to the guidance office, $\frac{1}{3}$ of the remaining students are called to the nurse, and, finally, $\frac{1}{2}$ of those left go to the library, how many students remain in the classroom?

301. 060328a, P.I. A.N.5
In a town election, candidates *A* and *B* were running for mayor. There were 30,500 people eligible to vote, and $\frac{3}{4}$ of them actually voted. Candidate *B* received $\frac{1}{3}$ of the votes cast. How many people voted for candidate *B*? What percent of the votes cast, to the *nearest tenth of a percent*, did candidate *A* receive?

302. 080029a, P.I. A.N.5
After an ice storm, the following headlines were reported in the *Glacier County Times*:
Monday: Ice Storm Devastates County - 8 out of every 10 homes lose electrical power
Tuesday: Restoration Begins - Power restored to $\frac{1}{2}$ of affected homes
Wednesday: More Freezing Rain - Power lost by 20% of homes that had power on Tuesday
Based on these headlines, what fractional portion of homes in Glacier County had electrical power on Wednesday?

PERCENTS

303. 010732a, P.I. A.N.5
A 14-gram serving of mayonnaise contains 11 grams of fat. What percent of the mayonnaise, to the *nearest tenth of a percent*, is fat?

304. 080635a, P.I. A.N.5
A recent survey shows that the average man will spend 141,288 hours sleeping, 85,725 hours working, 81,681 hours watching television, 9,945 hours commuting, 1,662 hours kissing, and 363,447 hours on other tasks during his lifetime. What percent of his life, to the *nearest tenth of a percent*, does he spend sleeping?

305. 010009a, P.I. A.N.5
Twenty-five percent of 88 is the same as what percent of 22?

[A] 100% [B] $12\frac{1}{2}\%$

[C] 40% [D] 50%

306. 060222a, P.I. A.N.5
Ninety percent of the ninth grade students at Richbartville High School take algebra. If 180 ninth grade students take algebra, how many ninth grade students do *not* take algebra?

307. 069910a, P.I. A.N.5
Linda paid $48 for a jacket that was on sale for 25% of the original price. What was the original price of the jacket?

[A] $72 [B] $96 [C] $60 [D] $192

308. 010122a, P.I. A.N.5
Sue bought a picnic table on sale for 50% off the original price. The store charged her 10% tax and her final cost was $22.00. What was the original price of the picnic table?

309. 060420a, P.I. A.N.5
Rashawn bought a CD that cost $18.99 and paid $20.51, including sales tax. What was the rate of the sales tax?

[A] 8% [B] 5% [C] 2% [D] 3%

310. 089930a, P.I. A.N.5
A painting that regularly sells for a price of $55 is on sale for 20% off. The sales tax on the painting is 7%. Will the final total cost of the painting differ depending on whether the salesperson deducts the discount before adding the sales tax or takes the discount after computing the sum of the original price and the sales tax on $55?

311. 080436a, P.I. A.N.5
Walter is a waiter at the Towne Diner. He earns a daily wage of $50, plus tips that are equal to 15% of the total cost of the dinners he serves. What was the total cost of the dinners he served if he earned $170 on Tuesday?

312. 080225a, P.I. A.N.5
In bowling leagues, some players are awarded extra points called their "handicap." The "handicap" in Anthony's league is 80% of the difference between 200 and the bowler's average. Anthony's average is 145. What is Anthony's "handicap"?

313. 010626a, P.I. A.N.5
The Edison Lightbulb Company tests 5% of their daily production of lightbulbs. If 500 bulbs were tested on Tuesday, what was the total number of bulbs produced that day?

[A] 100,000 [B] 10,000
[C] 1,000 [D] 25

314. 010322a, P.I. A.N.5
The world population was 4.2 billion people in 1982. The population in 1999 reached 6 billion. Find the percent of change from 1982 to 1999.

315. 060127a, P.I. A.N.5
A factory packs CD cases into cartons for a music company. Each carton is designed to hold 1,152 CD cases. The Quality Control Unit in the factory expects an error of less than 5% over or under the desired packing number. What is the *least* number and the *most* number of CD cases that could be packed in a carton and still be acceptable to the Quality Control Unit?

SPEED

316. 060101a, P.I. A.A.1
A car travels 110 miles in 2 hours. At the same rate of speed, how far will the car travel in h hours?

[A] $\frac{h}{55}$ [B] $220h$ [C] $\frac{h}{220}$ [D] $55h$

317. 080415a, P.I. A.A.26
A rocket car on the Bonneville Salt Flats is traveling at a rate of 640 miles per hour. How much time would it take for the car to travel 384 miles at this rate?

[A] 36 minutes [B] 256 minutes
[C] 245 minutes [D] 1.7 hours

318. 080632a, P.I. A.A.26
Running at a constant speed, Andrea covers 15 miles in $2\frac{1}{2}$ hours. At this speed, how many *minutes* will it take her to run 2 miles?

319. 010027a, P.I. A.A.6
A truck traveling at a constant rate of 45 miles per hour leaves Albany. One hour later a car traveling at a constant rate of 60 miles per hour also leaves Albany traveling in the same direction on the same highway. How long will it take for the car to catch up to the truck, if both vehicles continue in the same direction on the highway?

320. 080518a, P.I. A.A.6
A bicyclist leaves Bay Shore traveling at an average speed of 12 miles per hour. Three hours later, a car leaves Bay Shore, on the same route, traveling at an average speed of 30 miles per hour. How many hours after the car leaves Bay Shore will the car catch up to the cyclist?

[A] 4 [B] 2 [C] 5 [D] 8

321. 060010a, P.I. A.A.6
A truck travels 40 miles from point A to point B in exactly 1 hour. When the truck is halfway between point A and point B, a car starts from point A and travels at 50 miles per hour. How many miles has the car traveled when the truck reaches point B?

[A] 60 [B] 25 [C] 40 [D] 50

322. 010125a, P.I. A.A.6
Two trains leave the same station at the same time and travel in opposite directions. One train travels at 80 kilometers per hour and the other at 100 kilometers per hour. In how many hours will they be 900 kilometers apart?

323.

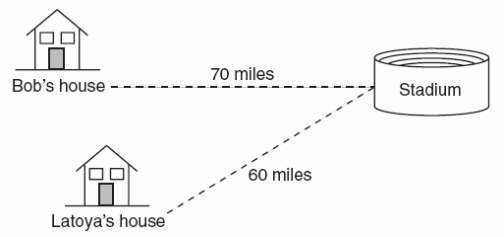

010433a, P.I. A.A.6
Bob and Latoya both drove to a baseball game at a college stadium. Bob lives 70 miles from the stadium and Latoya lives 60 miles from it, as shown in the accompanying diagram. Bob drove at a rate of 50 miles per hour, and Latoya drove at a rate of 40 miles per hour. If they both left home at the same time, who got to the stadium first?

324. 080019a, P.I. A.A.6
A girl can ski down a hill five times as fast as she can climb up the same hill. If she can climb up the hill and ski down in a total of 9 minutes, how many minutes does it take her to climb up the hill?

[A] 4.5 [B] 7.2 [C] 1.8 [D] 7.5

325.

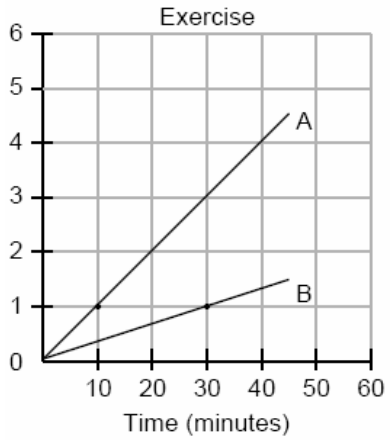

069926a, P.I. 8.G.13
During a 45-minute lunch period, Albert (A) went running and Bill (B) walked for exercise. Their times and distances are shown in the accompanying graph. How much faster was Albert running than Bill was walking, in miles per hour?

326. 080736a, P.I. A.M.1
The trip from Manhattan to Montauk Point is 120 miles by train or by car. A train makes the trip in 2 hours, while a car makes the trip in $2\frac{1}{2}$ hours. How much faster, in miles per hour, is the average speed of the train than the average speed of the car?

327. 060029a, P.I. A.N.4
The distance from Earth to the imaginary planet Med is 1.7×10^7 miles. If a spaceship is capable of traveling 1,420 miles per hour, how many days will it take the spaceship to reach the planet Med? Round your answer to the *nearest day*.

FUNCTIONS

MODELING RELATIONSHIPS

328. 080420a, P.I. 7.A.10
Which linear equation represents the data in the accompanying table?

c	d
0	20.00
1	21.50
2	23.00
3	24.50

[A] $d = 20.00c + 1.50$ [B] $d = 21.50c$
[C] $d = 1.50c$ [D] $d = 1.50c + 20.00$

329. 010211a, P.I. 7.A.10
If x and y are defined as indicated by the accompanying table, which equation correctly represents the relationship between x and y?

x	y
2	1
3	3
5	7
7	11

[A] $y = x + 2$ [B] $y = 2x - 3$
[C] $y = 2x + 2$ [D] $y = 2x + 3$

330. 010813a, P.I. 7.A.10
Which equation expresses the relationship between x and y, as shown in the accompanying table?

x	0	1	2	3	4
y	2	5	8	11	14

[A] $y = x + 2$ [B] $y = 2x + 3$
[C] $y = 3x + 2$ [D] $y = x + 3$

331. 010113a, P.I. 7.A.10
Which equation could represent the relationship between the x and y values shown in the accompanying table?

x	y
0	2
1	3
2	6
3	11
4	18

[A] $y = x^2$ [B] $y = 2^x$
[C] $y = x^2 + 2$ [D] $y = x + 2$

332. 060408a, P.I. A.A.1
Tara buys two items that cost d dollars each. She gives the cashier $20. Which expression represents the change she should receive?

[A] $20 - d$ [B] $20 - 2d$
[C] $2d - 20$ [D] $20 + 2d$

333. 080509a, P.I. A.A.1
The sum of Scott's age and Greg's age is 33 years. If Greg's age is represented by g, Scott's age is represented by

[A] $33g$ [B] $33 - g$
[C] $g - 33$ [D] $g + 33$

334. 010604a, P.I. A.A.1
Which expression represents "5 less than the product of 7 and x"?

[A] $5 - 7x$ [B] $7 + x - 5$
[C] $7(x - 5)$ [D] $7x - 5$

335. 010820a, P.I. A.A.1
If x represents a given number, the expression "5 less than twice the given number" is written as

[A] $5 < 2 + x$ [B] $5 < 2x$
[C] $5 - 2x$ [D] $2x - 5$

IDENTIFYING FUNCTIONS AND RELATIONS

336. 080723a
When graphed on the coordinate plane, the equations $y = 2x^2 + 4x + 5$ and $x^2 + y^2 = 36$ form

[A] two parabolas
[B] a parabola and a circle
[C] a parabola and a straight line
[D] two circles

337. 010714a
The graph of the equation $x^2 + y^2 = r^2$ forms

[A] a straight line [B] a circle

[C] two intersecting lines [D] a parabola

338. 080528a
The graph of the equation $x^2 + y^2 = 4$ can be described as a

[A] circle with its center at the origin and a radius of 4

[B] line passing through points (0,2) and (2,0)

[C] parabola with its vertex at (0,2)

[D] circle with its center at the origin and a radius of 2

339. 080426a
Which equation represents the locus of points 4 units from the origin?

[A] $x^2 + y^2 = 4$ [B] $x + y = 16$

[C] $x^2 + y^2 = 16$ [D] $x = 4$

LINEAR EQUATIONS

GRAPHING AND WRITING LINEAR EQUATIONS

340. 060523a, P.I. A.A.36
Which graph represents the equation $x = 2$?

[A]
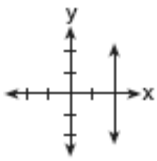

[B]
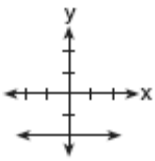

[C]
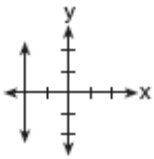

[D]
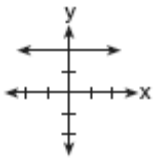

341. 060613a, P.I. A.A.36
Which statement describes the graph of $x = 4$?

[A] It is parallel to the x-axis.

[B] It has a slope of 4.

[C] It passes through the point (0, 4).

[D] It is parallel to the y-axis.

342. 080728a
Line segment AB has a slope of $\frac{3}{4}$. If the coordinates of point A are (2,5), the coordinates of point B could be

[A] (-1,1) [B] (5,9)

[C] (6,8) [D] (6,2)

343. 089929a
Line ℓ contains the points (0,4) and (2,0). Show that the point (-25,81) does or does not lie on line ℓ.

344.

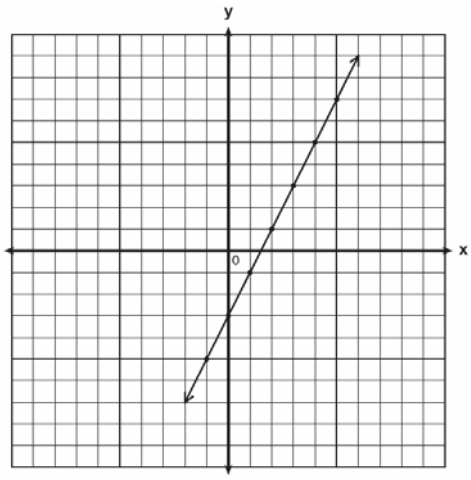

060225a
Write the equation for the line shown in the accompanying graph. Explain your answer.

345. 080703a, P.I. A.G.4
Super Painters charges $1.00 per square foot plus an additional fee of $25.00 to paint a living room. If x represents the area of the walls of Francesca's living room, in square feet, and y represents the cost, in dollars, which graph best represents the cost of painting her living room?

[A]
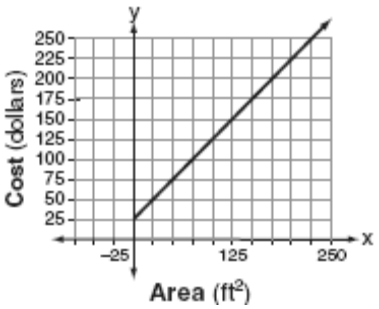

[B]
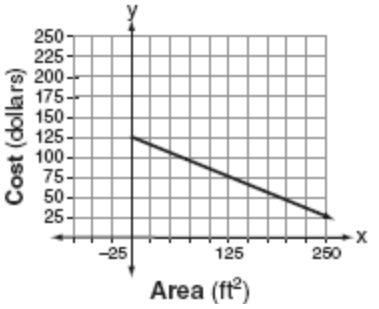

[C]
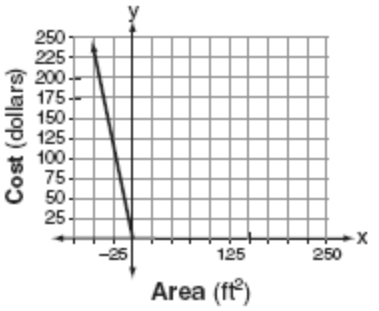

[D]
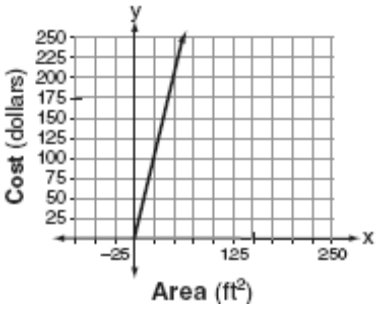

346.

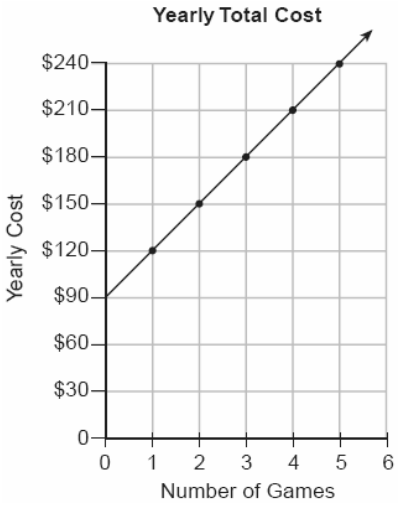

060025a
The accompanying graph represents the yearly cost of playing 0 to 5 games of golf at the Shadybrook Golf Course. What is the total cost of joining the club and playing 10 games during the year?

SLOPE AND DIRECT VARIATION

347. 080417a, P.I. A.A.32
If the value of dependent variable y increases as the value of independent variable x increases, the graph of this relationship could be a

[A] line with a negative slope

[B] vertical line

[C] line with a positive slope

[D] horizontal line

348.

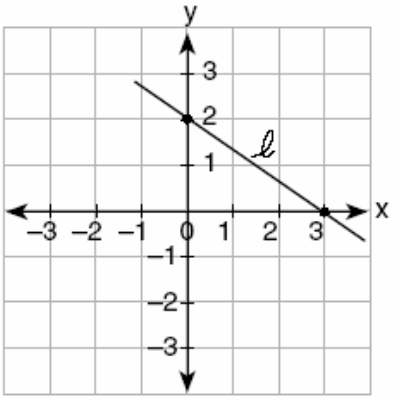

010115a, P.I. 8.G.13
What is the slope of line ℓ in the accompanying diagram?

[A] $-\frac{3}{2}$ [B] $-\frac{2}{3}$ [C] $\frac{3}{2}$ [D] $\frac{2}{3}$

349.

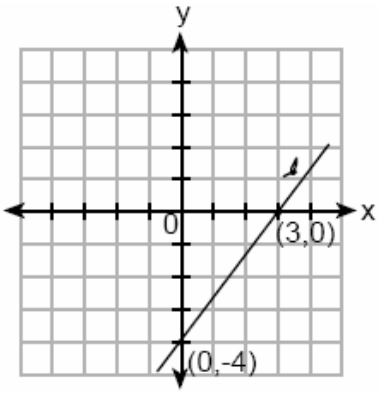

069918a, P.I. 8.G.13
What is the slope of line ℓ shown in the accompanying diagram?

[A] $-\frac{3}{4}$ [B] $\frac{3}{4}$ [C] $-\frac{4}{3}$ [D] $\frac{4}{3}$

350.

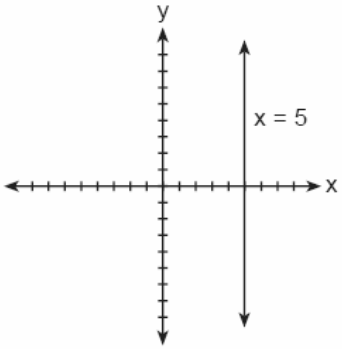

060012a, P.I. A.A.37
The accompanying figure shows the graph of the equation $x = 5$.

What is the slope of the line $x = 5$?

[A] undefined [B] -5 [C] 0 [D] 5

351. 060618a
If a line is horizontal, its slope is

[A] 0 [B] 1

[C] negative [D] undefined

352.

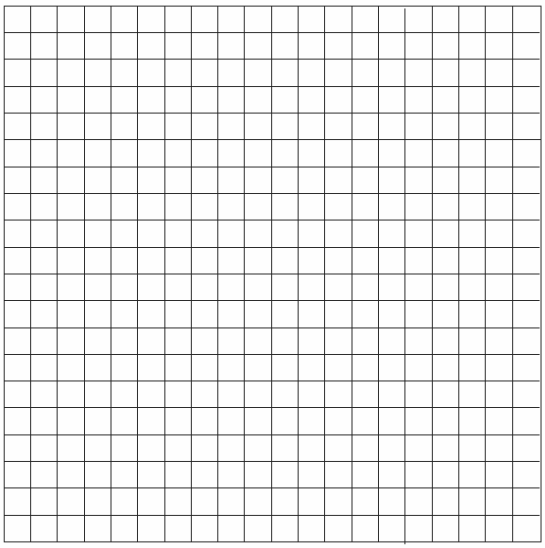

010024a
A straight line with slope 5 contains the points (1,2) and (3,K). Find the value of K. [The use of the accompanying grid is optional.]

353. 080005a
Which table does *not* show an example of direct variation?

[A]

x	y
2	24
4	12
6	8
8	6

[B]

x	y
1	4
2	8
3	12
4	16

[C]

x	y
1	$\frac{1}{2}$
2	1
3	$\frac{3}{2}$
4	2

[D]

x	y
–4	–20
–3	–15
–2	–10
–1	–5

354. 010708a, P.I. A.N.5
Which equation represents the direct variation relationship of the equation $\frac{x}{y} = \frac{1}{2}$?

[A] $y = 3x$ [B] $x = 2y$

[C] $y = x + \frac{1}{2}$ [D] $y = 2x$

355. 010806a, P.I. A.N.5
If x varies directly as y, and $x = 8$ when $y = 24$, what is the value of x when $y = 6$?

[A] 3 [B] 2 [C] 4 [D] 1

356. 010431a, P.I. A.N.5
Julio's wages vary directly as the number of hours that he works. If his wages for 5 hours are $29.75, how much will he earn for 30 hours?

SLOPE INTERCEPT FORM OF A LINE

357. 010408a, P.I. 8.G.16
An equation of the line that has a slope of 3 and a y-intercept of -2 is

[A] $y = -2x + 3$ [B] $x = 3y - 2$

[C] $y = 3x - 2$ [D] $y = -x$

358. 010203a, P.I. A.A.37
What is the slope of the line whose equation is $2y = 5x + 4$?

[A] 5 [B] $\frac{2}{5}$ [C] 2 [D] $\frac{5}{2}$

359. 010605a
What is the y-intercept of the graph of the line whose equation is $y = -\frac{2}{5}x + 4$?

[A] $-\frac{5}{2}$ [B] $-\frac{2}{5}$ [C] 4 [D] 0

360. 060521a, P.I. A.A.34
If point (-1,0) is on the line whose equation is $y = 2x + b$, what is the value of b?

[A] 2 [B] 0 [C] 1 [D] 3

STANDARD FORM OF A LINE

361. 060428a, P.I. A.A.37
The line $3x - 2y = 12$ has

[A] a slope of $\frac{3}{2}$ and a y-intercept of -6

[B] a slope of 3 and a y-intercept of -2

[C] a slope of -3 and a y-intercept of -6

[D] a slope of $-\frac{3}{2}$ and a y-intercept of 6

362. 089919a, P.I. A.A.37
What is the slope of the line whose equation is $3x - 4y - 16 = 0$?

[A] $\frac{3}{4}$ [B] $\frac{4}{3}$ [C] -4 [D] 3

363. 060205a, P.I. A.A.37
What is the slope of the linear equation $5y - 10x = -15$?

[A] -15 [B] 10 [C] 2 [D] -10

364. 080619a, P.I. A.A.39
The graph of the equation $x+3y=6$ intersects the y-axis at the point whose coordinates are

[A] (0,2) [B] (0,6)

[C] (6,0) [D] (0,18)

365. 080628a, P.I. A.A.39
Point (k, -3) lies on the line whose equation is $x-2y=-2$. What is the value of k?

[A] 8 [B] -8 [C] -6 [D] 6

366. 060721a, P.I. A.A.39
The graph of the equation $2x+6y=4$ passes through point $(x,-2)$. What is the value of x?

[A] 4 [B] 8 [C] 16 [D] -4

PARALLEL AND PERPENDICULAR LINES

367. 080009a, P.I. A.A.38
Which equation represents a line parallel to the line $y = 2x - 5$?

[A] $y=5x-2$ [B] $y=2x+5$

[C] $y=-\frac{1}{2}x-5$ [D] $y=-2x-5$

368. 010522a, P.I. A.A.38
Which equation represents a line that is parallel to the line whose equation is $2x+3y=12$?

[A] $6x+4y=-2$ [B] $6y+4x=2$

[C] $4x-6y=2$ [D] $6y-4x=2$

369. 060528a, P.I. G.G.63
Which equation represents a line that is perpendicular to the line whose equation is $-2y=3x+7$?

[A] $2y=3x-3$ [B] $y=\frac{2}{3}x-3$

[C] $y=x+7$ [D] $y=\frac{3}{2}x-3$

370. 080630a, P.I. G.G.63
Which line is perpendicular to the line whose equation is $5y+6=-3x$?

[A] $y=\frac{3}{5}x+7$ [B] $y=-\frac{3}{5}x+7$

[C] $y=-\frac{5}{3}x+7$ [D] $y=\frac{5}{3}x+7$

371. 010834a, P.I. G.G.64
Write an equation of a line that is perpendicular to the line $y=\frac{2}{3}x+5$ and that passes through the point (0,4).

372. 060722a, P.I. G.G.63
Which statement describes the lines whose equations are $y=\frac{1}{3}x+12$ and $6y=2x+6$?

[A] They are parallel to each other.

[B] They are perpendicular to each other.

[C] They intersect each other.

[D] They are segments.

373. 080130a, P.I. G.G.63
Shanaya graphed the line represented by the equation $y=x-6$. Write an equation for a line that is parallel to the given line. Write an equation for a line that is perpendicular to the given line. Write an equation for a line that is identical to the given line but has different coefficients.

374. 010309a
Line P and line C lie on a coordinate plane and have equal slopes. Neither line crosses the second or third quadrant. Lines P and C must

[A] be horizontal [B] be vertical

[C] be perpendicular

[D] form an angle of 45°

375. 060105a
Which properties best describe the coordinate graph of two distinct parallel lines?

[A] different slopes and same intercepts

[B] same slopes and different intercepts

[C] same slopes and same intercepts

[D] different slopes and different intercepts

376. 060210a
If two lines are parallel and the slope of one of the lines is m, what is the product of their slopes?

[A] 0 [B] $2m$ [C] 1 [D] m^2

377. 060729a
If the product of x and $\frac{1}{m}$ is -1, $m \neq 0$, then x is equivalent to

[A] m [B] $1-m$ [C] $-m$ [D] $-\frac{1}{m}$

MIDPOINT

378.

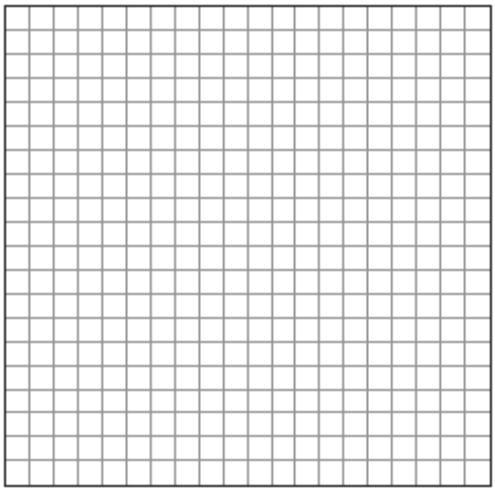

060434a
The coordinates of the midpoint of $\overline{AB}$ are (2,4), and the coordinates of point B are (3,7). What are the coordinates of point A? [The use of the accompanying grid is optional.]

379. 080217a
M is the midpoint of $\overline{AB}$. If the coordinates of A are (-1,5) and the coordinates of M are (3,3), what are the coordinates of B?

[A] (2,8) [B] (7,1)

[C] (-5,7) [D] (1,4)

380. 010718a
The midpoint of $\overline{AB}$ is $(-1,5)$ and the coordinates of point A are $(-3,2)$. What are the coordinates of point B?

[A] (-5,8) [B] (1,10)

[C] (0,7) [D] (1,8)

381. 080515a
A line segment on the coordinate plane has endpoints (2,4) and (4,y). The midpoint of the segment is point (3,7). What is the value of y?

[A] 11 [B] 10 [C] -2 [D] 5

382. 080624a, P.I. G.G.66
The coordinates of A are (-9, 2) and the coordinates of G are (3, 14). What are the coordinates of the midpoint of $\overline{AG}$?

[A] (-21,-10) [B] (-6,6)

[C] (-3,8) [D] (-6,16)

383.

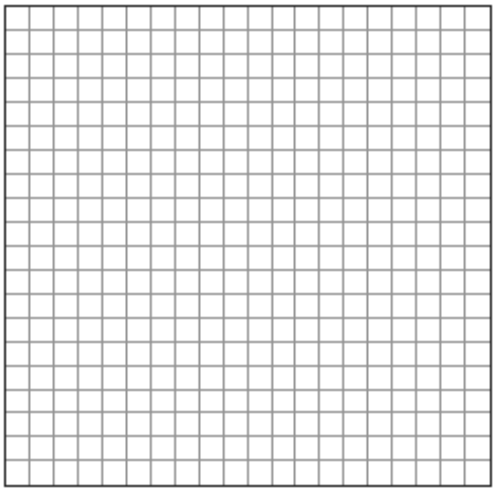

010021a
The midpoint M of line segment AB has coordinates (-3,4). If point A is the origin, (0,0), what are the coordinates of point B? [The use of the accompanying grid is optional.]

INEQUALITIES

SOLVING INEQUALITIES

384. 010425a, P.I. A.A.24
The inequality $\frac{1}{2}x+3<2x-6$ is equivalent to

[A] $x<-\frac{5}{6}$ [B] $x>6$

[C] $x>-\frac{5}{6}$ [D] $x<6$

385. 060616a, P.I. 8.G.19
Which graph best represents the solution set for the inequality $x>\sqrt{2}$?

[A] 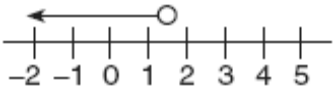

[B] 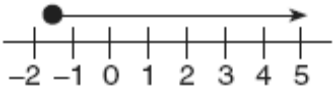

[C] 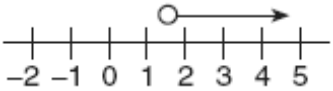

[D] 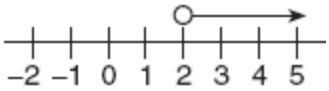

386.

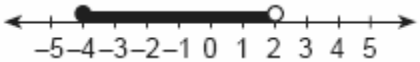

060001a, P.I. 8.G.19
Which inequality is represented in the graph below?

[A] $-4<x<2$ [B] $-4\le x<2$

[C] $-4\le x\le 2$ [D] $-4<x\le 2$

387.

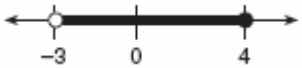

080411a, P.I. 8.G.19
Which inequality is represented in the accompanying graph?

[A] $-3\le x\le 4$ [B] $-3<x\le 4$

[C] $-3\le x<4$ [D] $-3<x<4$

388. 010610a, P.I. 8.G.19
In order to be admitted for a certain ride at an amusement park, a child must be greater than or equal to 36 inches tall and less than 48 inches tall. Which graph represents these conditions?

[A] 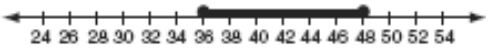

[B] 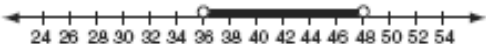

[C] 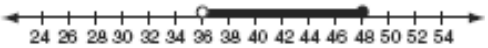

[D] 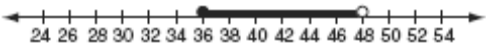

389. 010312a, P.I. 8.A.13
Which graph represents the solution set for $2x-4\le 8$ and $x+5\ge 7$?

[A] 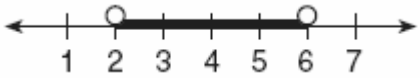

[B] 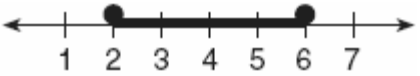

[C] 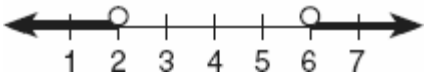

[D] 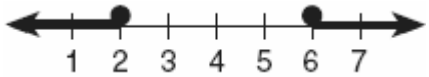

390.

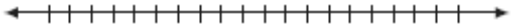

060532a, P.I. 8.G.19
The manufacturer of Ron's car recommends that the tire pressure be at least 26 pounds per square inch and less than 35 pounds per square inch. On the accompanying number line, graph the inequality that represents the recommended tire pressure.

391. 089910a
On June 17, the temperature in New York City ranged from 90° to 99°, while the temperature in Niagara Falls ranged from 60° to 69°. The difference in the temperatures in these two cities must be between

[A] 20° and 30° [B] 20° and 40°

[C] 25° and 35° [D] 30° and 40°

INTERPRETING SOLUTIONS

392. 060118a, P.I. A.A.21
In the set of positive integers, what is the solution set of the inequality $2x - 3 < 5$?

[A] {1, 2, 3, 4} [B] {1, 2, 3}

[C] {0, 1, 2, 3, 4} [D] {0, 1, 2, 3}

393. 060311a, P.I. A.A.21
Which number is in the solution set of the inequality $5x + 3 > 38$?

[A] 6 [B] 8 [C] 5 [D] 7

394. 010536a, P.I. A.A.21
Find all negative odd integers that satisfy the following inequality: $-3x+1\le 17$

395. 010737a, P.I. A.A.6
The Eye Surgery Institute just purchased a new laser machine for $500,000 to use during eye surgery. The Institute must pay the inventor $550 each time the machine is used. If the Institute charges $2,000 for each laser surgery, what is the *minimum* number of surgeries that must be performed in order for the Institute to make a profit?

396. 080732a, P.I. A.A.6
Thelma and Laura start a lawn-mowing business and buy a lawnmower for $225. They plan to charge $15 to mow one lawn. What is the *minimum* number of lawns they need to mow if they wish to earn a profit of *at least* $750?

397. 010101a, P.I. A.A.6
There are 461 students and 20 teachers taking buses on a trip to a museum. Each bus can seat a maximum of 52. What is the *least* number of buses needed for the trip?

[A] 9 [B] 10 [C] 11 [D] 8

398. 089914a, P.I. A.A.6
In a hockey league, 87 players play on seven different teams. Each team has at least 12 players. What is the largest possible number of players on any one team?

[A] 14 [B] 15 [C] 13 [D] 21

399. 080224a, P.I. A.A.6
A doughnut shop charges $0.70 for each doughnut and $0.30 for a carryout box. Shirley has $5.00 to spend. At most, how many doughnuts can she buy if she also wants them in one carryout box?

400. 069928a, P.I. A.A.6
A swimmer plans to swim at least 100 laps during a 6-day period. During this period, the swimmer will increase the number of laps completed each day by one lap. What is the *least* number of laps the swimmer must complete on the first day?

LINEAR INEQUALITIES

401. 080513a, P.I. A.A.21
Which ordered pair is not in the solution set of $y > 2x + 1$?

[A] (1,6) [B] (3,8) [C] (1,4) [D] (2,5)

402. 080220a
In the graph of $y \le -x$, which quadrant is completely shaded?

[A] IV [B] I [C] II [D] III

403.

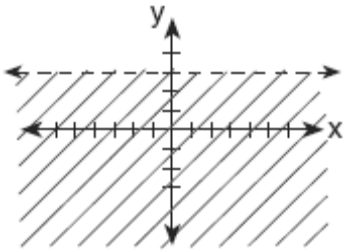

010629a, P.I. A.G.6
Which inequality is represented by the accompanying graph?

[A] $y \ge 3$ [B] $y < 3$

[C] $y > 3$ [D] $y \le 3$

404.

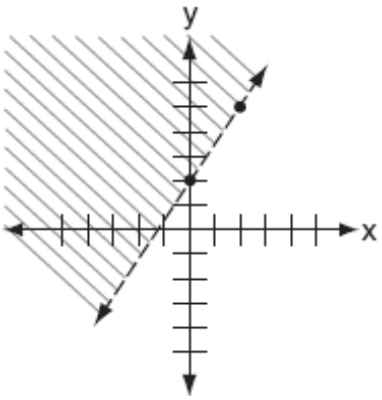

010828a, P.I. A.G.6
Which inequality is shown in the accompanying diagram?

[A] $y \ge \frac{3}{2}x + 2$ [B] $y < \frac{3}{2}x + 2$

[C] $y > \frac{3}{2}x + 2$ [D] $y \le \frac{3}{2}x + 2$

QUADRATICS

OPERATIONS WITH POLYNOMIALS

405. 080710a, P.I. A.A.13
The sum of $8x^2 - x + 4$ and $x - 5$ is

[A] $8x^2 - 2x + 9$ [B] $8x^2 + 9$

[C] $8x^2 - 1$ [D] $8x^2 - 2x - 1$

406. 069904a, P.I. A.A.13
The sum of $3x^2 + x + 8$ and $x^2 - 9$ can be expressed as

[A] $4x^2 + x - 1$ [B] $3x^4 + x - 1$

[C] $4x^4 + x - 1$ [D] $4x^2 + x - 17$

407. 010108a, P.I. A.A.13
The sum of $3x^2 + 4x - 2$ and $x^2 - 5x + 3$ is

[A] $4x^2 + x + 1$ [B] $4x^2 - x + 1$

[C] $4x^2 + x - 1$ [D] $4x^2 - x - 1$

408. 080423a, P.I. A.A.13
The expression $(3x^2+2xy+7)-(6x^2-4xy+3)$ is equivalent to

[A] $3x^2-6xy-4$ [B] $-3x^2+6xy+4$
[C] $-3x^2-2xy+4$ [D] $3x^2-2xy+4$

409. 010707a, P.I. A.A.13
The expression $(2x^2+6x+5)-(6x^2+3x+5)$ is equivalent to

[A] $4x^2+3x-10$ [B] $-4x^2-3x+10$
[C] $4x^2-3x$ [D] $-4x^2+3x$

410. 060511a, P.I. A.A.13
The expression $(x^2-5x-2)-(-6x^2-7x-3)$ is equivalent to

[A] $7x^2-2x+1$ [B] $7x^2-12x-5$
[C] $7x^2+2x+1$ [D] $7x^2+2x-5$

411. 010019a, P.I. A.A.13
When $3a^2-2a+5$ is subtracted from a^2+a-1, the result is

[A] $-2a^2+3a-6$ [B] $2a^2-3a+6$
[C] $2a^2-3a-6$ [D] $-2a^2+3a+6$

412. 060019a, P.I. A.A.13
If $2x^2-4x+6$ is subtracted from $5x^2+8x-2$, the difference is

[A] $3x^2+4x+4$ [B] $-3x^2+4x+4$
[C] $-3x^2-12x+8$ [D] $3x^2+12x-8$

413. 080020a, P.I. A.A.13
When $3x^2-2x+1$ is subtracted from $2x^2+7x+5$, the result will be

[A] $-x^2+5x+6$ [B] $-x^2+9x+4$
[C] x^2+5x+6 [D] x^2-9x-4

414. 080209a, P.I. A.A.13
When $-2x^2+4x+2$ is subtracted from x^2+6x-4, the result is

[A] $3x^2+2x-6$ [B] $2x^2-2x-6$
[C] $-x^2+10x-2$ [D] $-3x^2-2x+6$

415. 010429a, P.I. A.A.13
If $2x^2-x+6$ is subtracted from x^2+3x-2, the result is

[A] x^2-4x+8 [B] $-x^2+4x-8$
[C] $-x^2+2x-8$ [D] x^2+2x-8

416. 010523a, P.I. A.A.13
When $3x^2-8x$ is subtracted from $2x^2+3x$, the difference is

[A] x^2-5x [B] $-x^2-11x$
[C] $-x^2-5x$ [D] $-x^2+11x$

417. 010619a, P.I. A.A.13
When $3a^2-7a+6$ is subtracted from $4a^2-3a+4$, the result is

[A] a^2+4a-2 [B] $-a^2-4a+2$
[C] $a^2-10a-2$ [D] $7a^2-10a+10$

418. 080123a, P.I. A.A.13
Subtract $5x^2-7x-6$ from $9x^2+3x-4$.

419. 010819a, P.I. A.A.13
What is the product of $2r^2-5$ and $3r$?

[A] $6r^2-15r$ [B] $6r^2-15$
[C] $6r^3-15r$ [D] $6r^3-5$

420. 060708a, P.I. A.A.13
What is the product of $(c+8)$ and $(c-5)$?

[A] $c^2+3c-40$ [B] $c^2+13c-40$
[C] c^2-40 [D] $c^2-3c-40$

421. 010430a, P.I. A.A.13
The expression $(a^2+b^2)^2$ is equivalent to

[A] $a^4+a^2b^2+b^4$ [B] $a^4+2a^2b^2+b^4$
[C] $a^4+4a^2b^2+b^4$ [D] a^4+b^4

422. 060015a, P.I. A.A.13
The expression $(x-6)^2$ is equivalent to

[A] $x^2+12x+36$ [B] x^2-36
[C] $x^2-12x+36$ [D] x^2+36

423. 060506a, P.I. A.A.14
When $3x^2-6x$ is divided by $3x$, the result is

[A] $x-2$ [B] $x+2$
[C] $2x$ [D] $-2x$

424. 010724a, P.I. A.A.14
The expression $(50x^3-60x^2+10x)\div 10x$ is equivalent to

[A] $5x^3-6x^2+x$ [B] $5x^2-60x^2+10x$
[C] $5x^2-6x$ [D] $5x^2-6x+1$

FACTORING POLYNOMIALS

425. 060421a, P.I. A.A.20
If $3x$ is one factor of $3x^2-9x$, what is the other factor?

[A] x^2-6x [B] $x+3$
[C] $x-3$ [D] $3x$

426. 060318a, P.I. A.A.20
If one factor of $56x^4y^3-42x^2y^6$ is $14x^2y^3$, what is the other factor?

[A] $4x^2-3y^2$ [B] $4x^2y-3xy^2$
[C] $4x^2-3y^3$ [D] $4x^2y-3xy^3$

427. 010004a, P.I. A.A.20
Which expression is a factor of $x^2+2x-15$

[A] $(x + 3)$ [B] $(x - 3)$
[C] $(x - 5)$ [D] $(x + 15)$

428. 060206a, P.I. A.A.20
Which expression is a factor of $n^2+3n-54$?

[A] $n-9$ [B] $n+6$
[C] $n+9$ [D] n^2+9

429. 010814a, P.I. A.A.20
What are the factors of x^2-5x+6?

[A] $(x - 2)$ and $(x - 3)$
[B] $(x + 6)$ and $(x - 1)$
[C] $(x + 2)$ and $(x + 3)$
[D] $(x - 6)$ and $(x + 1)$

430. 010318a, P.I. A.A.20
What are the factors of $x^2-10x-24$?

[A] $(x - 12)(x + 2)$ [B] $(x + 12)(x - 2)$
[C] $(x - 4)(x - 6)$ [D] $(x - 4)(x + 6)$

431. 060623a, P.I. A.A.20
Factored completely, the expression $2y^2+12y-54$ is equivalent to

[A] $(y + 6)(2y - 9)$ [B] $2(y - 3)(y - 9)$
[C] $2(y + 9)(y - 3)$ [D] $(2y + 6)(y - 9)$

432. 060535a, P.I. A.A.20
Factor completely: $3x^2+15x-42$

433. 010414a, P.I. A.A.19
What is a common factor of x^2-9 and x^2-5x+6?

[A] x^2 [B] $x+3$
[C] $x-2$ [D] $x-3$

434. 010201a, P.I. A.A.19
Expressed in factored form, the binomial $4a^2 - 9b^2$ is equivalent to

[A] $(2a + 3b)(2a - 3b)$

[B] $(4a - 3b)(a + 3b)$

[C] $(2a - 3b)(2a - 3b)$

[D] $(2a - 9b)(2a + b)$

435. 010105a, P.I. A.A.19
One of the factors of $4x^2 - 9$ is

[A] $(2x + 3)$ [B] $(x + 3)$

[C] $(4x - 3)$ [D] $(x - 3)$

436. 080711a, P.I. A.A.19
One factor of the expression $x^2y^2 - 16$ is

[A] $x^2 - 4$ [B] $x^2 + 8$

[C] $xy - 4$ [D] $xy - 8$

437. 060109a, P.I. A2.A.7
Factor completely: $3x^2 - 27$

[A] $3(x^2 - 27)$ [B] $(3x + 3)(x - 9)$

[C] $3(x + 3)(x - 3)$ [D] $3(x - 3)^2$

438. 080103a, P.I. A2.A.7
Written in simplest factored form, the binomial $2x^2 - 50$ can be expressed as

[A] $(x - 5)(x + 5)$ [B] $2x(x - 50)$

[C] $2(x - 5)(x - 5)$ [D] $2(x - 5)(x + 5)$

439. 080533a, P.I. A2.A.7
Factor completely: $5n^2 - 80$

440. 080434a, P.I. A2.A.7
Factor completely: $3ax^2 - 27a$

SOLVING QUADRATICS

441. 069909a, P.I. A.A.28
The larger root of the equation $(x + 4)(x - 3) = 0$ is

[A] 3 [B] -3 [C] 4 [D] -4

442. 080622a, P.I. A.A.27
One of the roots of the equation $x^2 + 3x - 18 = 0$ is 3. What is the other root?

[A] -6 [B] 15 [C] -21 [D] 6

443. 010215a, P.I. A.A.27
What is the solution set of the equation $3x^2 = 48$?

[A] {2,8} [B] {4,4}

[C] {-2,-8} [D] {4,-4}

444. 010808a, P.I. A.A.27
A solution of the equation $\frac{x^2}{4} = 9$ is

[A] 12 [B] 3 [C] $\frac{3}{2}$ [D] 6

445. 010727a, P.I. A.A.27
What is the solution set of the equation $x^2 - 5x = 0$?

[A] {0,5} [B] {0,-5} [C] {5} [D] {0}

446. 080012a, P.I. A.A.27
The solution set for the equation $x^2 - 2x - 15 = 0$ is

[A] {-5,-3} [B] {5,3}

[C] {-5,3} [D] {5,-3}

447. 060725a, P.I. A.A.27
The solution set of the equation $x^2 - 4x - 12 = 0$ is

[A] {-2,6} [B] {-6,2}

[C] {-4,3} [D] {-3,4}

448. 080118a, P.I. A.A.27
What is the solution set of $m^2 - 3m - 10 = 0$?

[A] {3,10} [B] {3,-10}
[C] {5,-2} [D] {2,-5}

449. 060313a, P.I. A.A.27
What is the solution set of the equation $x^2 - 5x - 24 = 0$?

[A] {-3,-8} [B] {3,-8}
[C] {3,8} [D] {-3,8}

450. 010520a, P.I. A.A.27
What is the solution set for the equation $x^2 - 5x + 6 = 0$?

[A] {-6,1} [B] {2,3}
[C] {-2,-3} [D] {6,-1}

451. 060514a, P.I. A.A.27
What is the solution set of the equation $x^2 + 11x + 28 = 0$?

[A] {-3,-4} [B] {-7,4}
[C] {-7,-4} [D] {3,4}

452. 089926a, P.I. A.A.27
Solve for x: $x^2 + 3x - 40 = 0$

453. 060229a, P.I. A.A.27
Solve for x: $x^2 + 3x - 28 = 0$

454. 010637a, P.I. A.A.27
Solve for x: $x^2 + 2x - 24 = 0$

455. 080525a, P.I. A.A.27
The solution set for the equation $x^2 - 5x = 6$ is

[A] {-2,3} [B] {2,-3}
[C] {1,-6} [D] {-1,6}

456. 080733a, P.I. A.A.27
What is the positive solution of the equation $4x^2 - 36 = 0$?

457. 060430a, P.I. A.A.28
If $(x - 4)$ is a factor of $x^2 - x - w = 0$, then the value of w is

[A] -12 [B] 12 [C] 3 [D] -3

WRITING QUADRATICS

458. 080627a, P.I. A.A.8
When Albert flips open his mathematics textbook, he notices that the product of the page numbers of the two facing pages that he sees is 156. Which equation could be used to find the page numbers that Albert is looking at?

[A] $(x+1)(x+3) = 156$
[B] $x + (x+1) = 156$ [C] $x(x+1) = 156$
[D] $(x+1) + (x+2) = 156$

459. 060608a
What is the length of one side of the square whose perimeter has the same numerical value as its area?

[A] 4 [B] 3 [C] 5 [D] 6

460. 060425a, P.I. A.A.5
A farmer has a rectangular field that measures 100 feet by 150 feet. He plans to increase the area of the field by 20%. He will do this by increasing the length and width by the same amount, x. Which equation represents the area of the new field?

[A] $(100 + 2x)(150 + x) = 18{,}000$
[B] $(100 + x)(150 + x) = 18{,}000$
[C] $(100 + x)(150 + x) = 15{,}000$
[D] $2(100 + x) + 2(150 + x) = 15{,}000$

461. 080035a, P.I. A.A.8
Jack is building a rectangular dog pen that he wishes to enclose. The width of the pen is 2 yards less than the length. If the area of the dog pen is 15 square yards, how many yards of fencing would he need to completely enclose the pen?

462. 060035a, P.I. A.A.8
The area of the rectangular playground enclosure at South School is 500 square meters. The length of the playground is 5 meters longer than the width. Find the dimensions of the playground, in meters. [*Only an algebraic solution will be accepted.*]

463. 010233a, P.I. A.A.8
Javon's homework is to determine the dimensions of his rectangular backyard. He knows that the length is 10 feet more than the width, and the total area is 144 square feet. Write an equation that Javon could use to solve this problem. Then find the dimensions, in feet, of his backyard.

464. 080232a, P.I. A.A.8
A rectangular park is three blocks longer than it is wide. The area of the park is 40 square blocks. If w represents the width, write an equation in terms of w for the area of the park. Find the length and the width of the park.

465. 010326a, P.I. A.A.8
Three brothers have ages that are consecutive even integers. The product of the first and third boys' ages is 20 more than twice the second boy's age. Find the age of *each* of the three boys.

466. 060131a, P.I. A.A.8
Find three consecutive odd integers such that the product of the first and the second exceeds the third by 8.

467. 060636a, P.I. A.A.8
Tamara has two sisters. One of the sisters is 7 years older than Tamara. The other sister is 3 years younger than Tamara. The product of Tamara's sisters' ages is 24. How old is Tamara?

QUADRATIC FUNCTIONS

468. 080508a, P.I. A.A.8
The height of a golf ball hit into the air is modeled by the equation $h = -16t^2 + 48t$, where h represents the height, in feet, and t represents the number of seconds that have passed since the ball was hit. What is the height of the ball after 2 seconds?

[A] 32 ft [B] 16 ft [C] 80 ft [D] 64 ft

469.

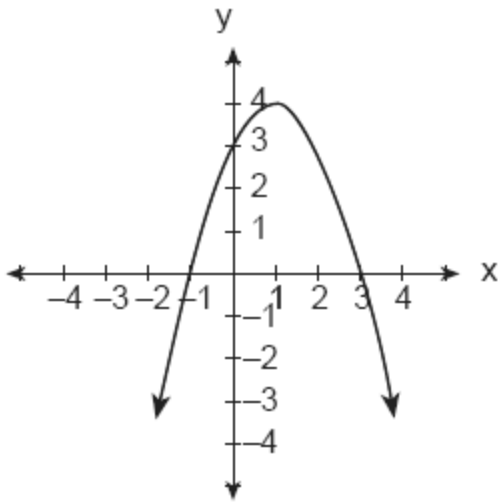

080017a, P.I. A.G.4
Which is an equation of the parabola shown in the accompanying diagram?

[A] $y = x^2 - 2x + 3$ [B] $y = -x^2 - 2x + 3$

[C] $y = x^2 + 2x + 3$ [D] $y = -x^2 + 2x + 3$

470.

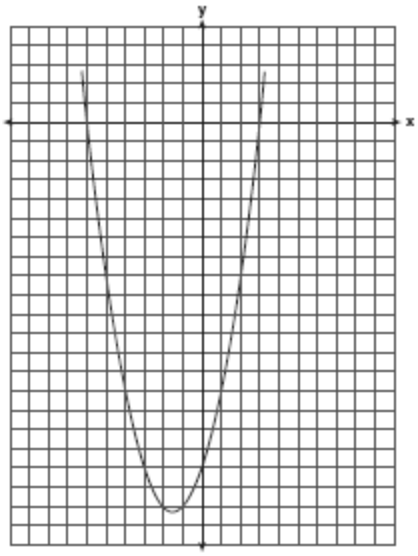

010328a, P.I. A.G.4
The graph of a quadratic equation is shown in the accompanying diagram. The scale on the axes is a unit scale. Write an equation of this graph in standard form.

471.

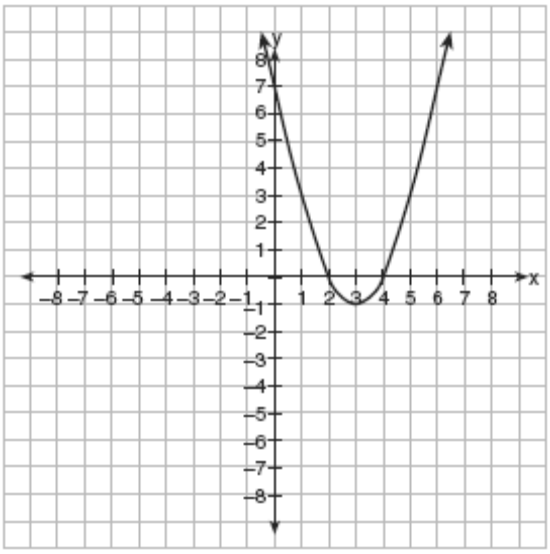

010606b, P.I. A.G.10
Which is an equation of the line of symmetry for the parabola in the accompanying diagram?

[A] $x = 3$ [B] $x = 2$

[C] $x = 4$ [D] $y = 3$

472.

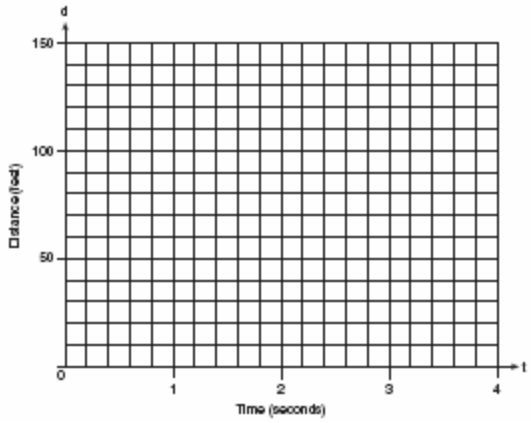

080234a, P.I. A.A.27
Greg is in a car at the top of a roller-coaster ride. The distance, d, of the car from the ground as the car descends is determined by the equation $d = 144 - 16t^2$, where t is the number of seconds it takes the car to travel down to each point on the ride. How many seconds will it take Greg to reach the ground?

MINIMUM AND MAXIMUM OF QUADRATICS

473. 010031a, P.I. A.G.4
Amy tossed a ball in the air in such a way that the path of the ball was modeled by the equation $y = -x^2 + 6x$. In the equation, y represents the height of the ball in feet and x is the time in seconds.

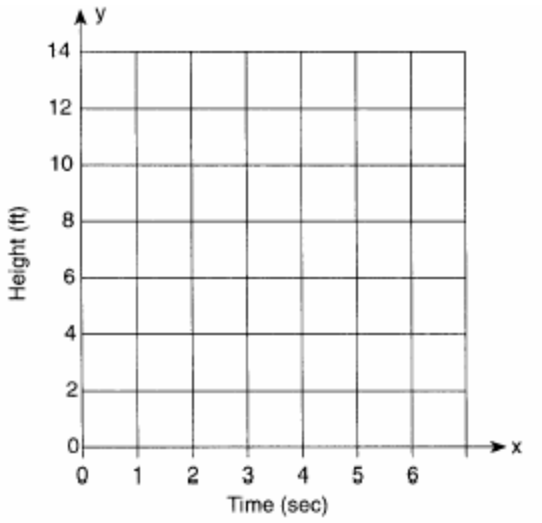

a Graph $y = -x^2 + 6x$ for $0 \le x \le 6$ on the grid provided below.

b At what time, x, is the ball at its highest point?

474. 060333a, P.I. A.G.4

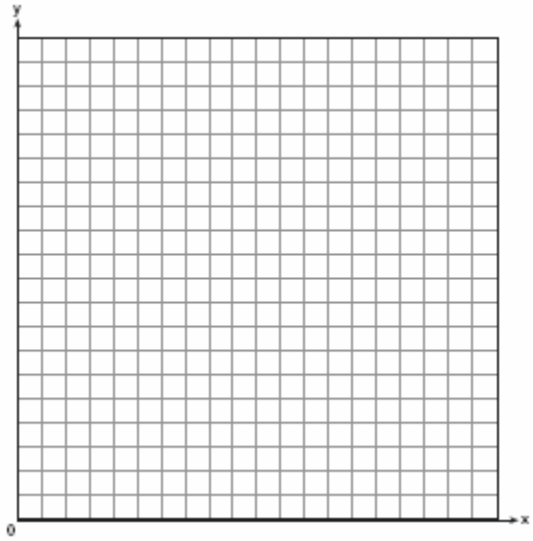

An architect is designing a museum entranceway in the shape of a parabolic arch represented by the equation $y = -x^2 + 20x$, where $0 \le x \le 20$ and all dimensions are expressed in feet. On the accompanying set of axes, sketch a graph of the arch and determine its maximum height, in feet.

475. 010439a, P.I. A.G.4
Tom throws a ball into the air. The ball travels on a parabolic path represented by the equation $h = -8t^2 + 40t$, where h is the height, in feet, and t is the time, in seconds.

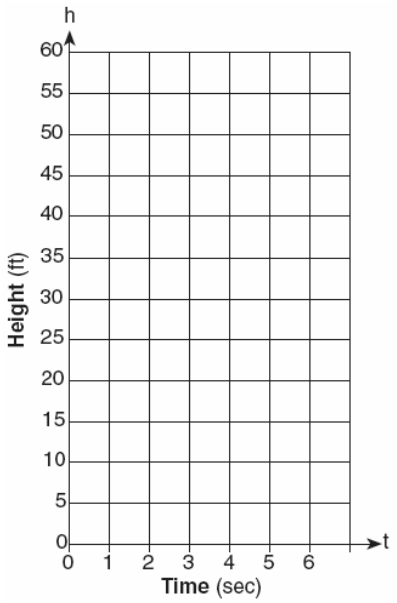

a On the accompanying set of axes, graph the equation from $t = 0$ to $t = 5$ seconds, including all integral values of t from 0 to 5.

b What is the value of t at which h has its greatest value?

476. 089933a, P.I. A.G.4
An arch is built so that it is 6 feet wide at the base. Its shape can be re presented by a parabola with the equation $y = -2x^2 + 12x$, where y is the height of the arch.

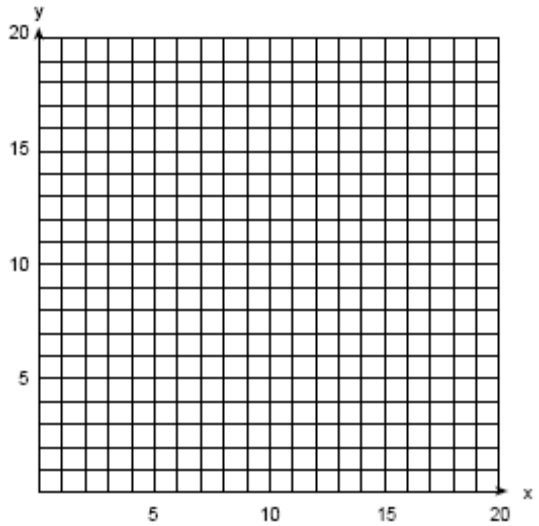

a Graph the parabola from $x = 0$ to $x = 6$ on the grid below.

b Determine the maximum height, y, of the arch.

QUADRATICS WITH NONINTEGER SOLUTIONS

477. 060104a, P.I. A2.A.7
One root of the equation $2x^2 - x - 15 = 0$ is

[A] -3 [B] 3 [C] $\frac{5}{2}$ [D] $\frac{3}{2}$

478. 010419a, P.I. A2.A.7
What is the solution set of the equation $3x^2 - 34x - 24 = 0$?

[A] $\{-12, \frac{2}{3}\}$ [B] $\{-6, 2\}$

[C] $\{-\frac{2}{3}, 12\}$ [D] $\{-2, 6\}$

SYSTEMS

SOLVING LINEAR SYSTEMS

479. 060007a, P.I. A.A.10
Which ordered pair is the solution of the following system of equations?

$$3x + 2y = 4$$
$$-2x + 2y = 24$$

[A] (2,-1) [B] (2,-5)
[C] (-4,8) [D] (-4,-8)

480. 080429a, P.I. A.A.10
What point is the intersection of the graphs of the lines $2x - y = 3$ and $x + y = 3$?

[A] (2, 1) [B] (1, 2)
[C] (3, 0) [D] (3, 3)

481. 060716a, P.I. A.A.10
Which ordered pair satisfies the system of equations below?

$$3x - y = 8$$
$$x + y = 2$$

[A] (2.5, 0.5) [B] (2.5, -0.5)
[C] (5, -3) [D] (3, -1)

482. 080013a, P.I. A.A.10
What is the value of y in the following system of equations?

$$2x + 3y = 6$$
$$2x + y = -2$$

[A] 2 [B] 4 [C] 1 [D] -3

483. 080706a, P.I. A.A.10
If $a + 3b = 13$ and $a + b = 5$, the value of b is

[A] 4.5 [B] 7 [C] 1 [D] 4

484. 080529a, P.I. G.G.63
When solved graphically, which system of equations will have exactly one point of intersection?

[A] $y = -x - 20$, $y = x + 17$
[B] $y = \frac{3}{5}x + 12$, $y = 0.6x - 19$
[C] $y = 0.5x + 30$, $y = 0.5x - 30$
[D] $y = -x + 15$, $y = -x + 25$

WRITING LINEAR SYSTEMS

485. 080233a, P.I. A.A.7
Tanisha and Rachel had lunch at the mall. Tanisha ordered three slices of pizza and two colas. Rachel ordered two slices of pizza and three colas. Tanisha's bill was $6.00, and Rachel's bill was $5.25. What was the price of one slice of pizza? What was the price of one cola?

486. 010232a, P.I. A.A.7
When Tony received his weekly allowance, he decided to purchase candy bars for all his friends. Tony bought three Milk Chocolate bars and four Creamy Nougat bars, which cost a total of $4.25 without tax. Then he realized this candy would not be enough for all his friends, so he returned to the store and bought an additional six Milk Chocolate bars and four Creamy Nougat bars, which cost a total of $6.50 without tax. How much did *each* type of candy bar cost?

487. 010332a, P.I. A.A.7
Alexandra purchases two doughnuts and three cookies at a doughnut shop and is charged $3.30. Briana purchases five doughnuts and two cookies at the same shop for $4.95. All the doughnuts have the same price and all the cookies have the same price. Find the cost of one doughnut and find the cost of one cookie.

488. 060133a, P.I. A.A.7
Ramón rented a sprayer and a generator. On his first job, he used each piece of equipment for 6 hours at a total cost of $90. On his second job, he used the sprayer for 4 hours and the generator for 8 hours at a total cost of $100. What was the hourly cost of *each* piece of equipment?

489. 010104a, P.I. A.A.7
Three times as many robins as cardinals visited a bird feeder. If a total of 20 robins and cardinals visited the feeder, how many were robins?

[A] 5 [B] 20 [C] 15 [D] 10

490. 080606a, P.I. A.A.7
Sal keeps quarters, nickels, and dimes in his change jar. He has a total of 52 coins. He has three more quarters than dimes and five fewer nickels than dimes. How many dimes does Sal have?

[A] 20 [B] 18 [C] 21 [D] 13

491. 089916a, P.I. A.A.7
At a concert, $720 was collected for hot dogs, hamburgers, and soft drinks. All three items sold for $1.00 each. Twice as many hot dogs were sold as hamburgers. Three times as many soft drinks were sold as hamburgers. The number of soft drinks sold was

[A] 480 [B] 120 [C] 360 [D] 240

492. 060326a, P.I. A.A.7
Seth has one less than twice the number of compact discs (CDs) that Jason has. Raoul has 53 more CDs than Jason has. If Seth gives Jason 25 CDs, Seth and Jason will have the same number of CDs. How many CDs did *each* of the three boys have to begin with?

493. 010033a, P.I. A.A.7
A group of 148 people is spending five days at a summer camp. The cook ordered 12 pounds of food for each adult and 9 pounds of food for each child. A total of 1,410 pounds of food was ordered.
a Write an equation or a system of equations that describes the above situation and define your variables.
b Using your work from part *a*, find:
(1) the total number of adults in the group
(2) the total number of children in the group

494. 010327a, P.I. A.A.7
Arielle has a collection of grasshoppers and crickets. She has 561 insects in all. The number of grasshoppers is twice the number of crickets. Find the number of *each* type of insect that she has.

495. 010022a, P.I. A.A.7
Mary and Amy had a total of 20 yards of material from which to make costumes. Mary used three times more material to make her costume than Amy used, and 2 yards of material was not used. How many yards of materials did Amy use for her costume?

496. 060123a, P.I. A.A.7
Ben had twice as many nickels as dimes. Altogether, Ben had $4.20. How many nickels *and* how many dimes did Ben have?

497. 010436a, P.I. A.A.7
Using only 32-cent and 20-cent stamps, Charlie put $3.36 postage on a package he sent to his sister. He used twice as many 32-cent stamps as 20-cent stamps. Determine how many of *each* type of stamp he used.

498. 060031a, P.I. A.A.7
The owner of a movie theater was counting the money from 1 day's ticket sales. He knew that a total of 150 tickets were sold. Adult tickets cost $7.50 each and children's tickets cost $4.75 each. If the total receipts for the day were $891.25, how many of *each* kind of ticket were sold?

499. 010134a, P.I. A.A.7
There were 100 more balcony tickets than main-floor tickets sold for a concert. The balcony tickets sold for $4 and the main-floor tickets sold for $12. The total amount of sales for both types of tickets was $3,056.
a Write an equation or a system of equations that describes the given situation. Define the variables.
b Find the number of balcony tickets that were sold.

500. 080132a, P.I. A.A.7
The ninth graders at a high school are raising money by selling T-shirts and baseball caps. The number of T-shirts sold was three times the number of caps. The profit they received for each T-shirt sold was $5.00, and the profit on each cap was $2.50. If the students made a total profit of $210, how many T-shirts *and* how many caps were sold?

501. 010539a, P.I. A.A.7
The tickets for a dance recital cost $5.00 for adults and $2.00 for children. If the total number of tickets sold was 295 and the total amount collected was $1,220, how many adult tickets were sold? [Only an algebraic solution can receive full credit.]

502. 060531a, P.I. A.A.7
A ribbon 56 centimeters long is cut into two pieces. One of the pieces is three times longer than the other. Find the lengths, in centimeters, of both pieces of ribbon.

503. 060638a, P.I. A.A.7
Sharu has $2.35 in nickels and dimes. If he has a total of thirty-two coins, how many of *each* coin does he have?

504. 080412a, P.I. A.A.7
The ratio of Tariq's telephone bill to Pria's telephone bill was 7:5. Tariq's bill was $14 more than Pria's bill. What was Tariq's bill?

[A] $21 [B] $49 [C] $35 [D] $28

505. 060004a, P.I. A.A.7
Two numbers are in the ratio 2:5. If 6 is subtracted from their sum, the result is 50. What is the larger number?

[A] 35 [B] 55 [C] 45 [D] 40

506. 060201a, P.I. A.A.7
Jamie is 5 years older than her sister Amy. If the sum of their ages is 19, how old is Jamie?

[A] 12 [B] 7 [C] 14 [D] 5

507. 010228a, P.I. A.A.7
A total of 600 tickets were sold for a concert. Twice as many tickets were sold in advance than were sold at the door. If the tickets sold in advance cost $25 each and the tickets sold at the door cost $32 each, how much money was collected for the concert?

BREAK EVEN

508.

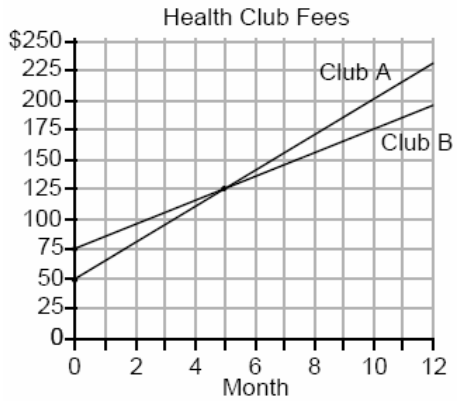

089935a, P.I. A.A.7
Two health clubs offer different membership plans. The graph below represents the total cost of belonging to Club *A* and Club *B* for one year.

a If the yearly cost includes a membership fee plus a monthly charge, what is the membership fee for Club *A*?
b (1) What is the number of the month when the total cost is the same for both clubs?
(2) What is the total cost for Club *A* when both plans are the same?
c What is the monthly charge for Club *B*?

509. 060232a, P.I. A.A.7
At Ron's Rental, a person can rent a big-screen television for $10 a month plus a one-time "wear-and-tear" fee of $100. At Josie's Rental, the charge is $20 a month and an additional charge of $20 for delivery with no "wear-and-tear" fee.
a If *c* equals the cost, write one equation representing the cost of the rental for *m* months at Ron's Rental and one equation representing the cost of the rental for *m* months at Josie's Rental.

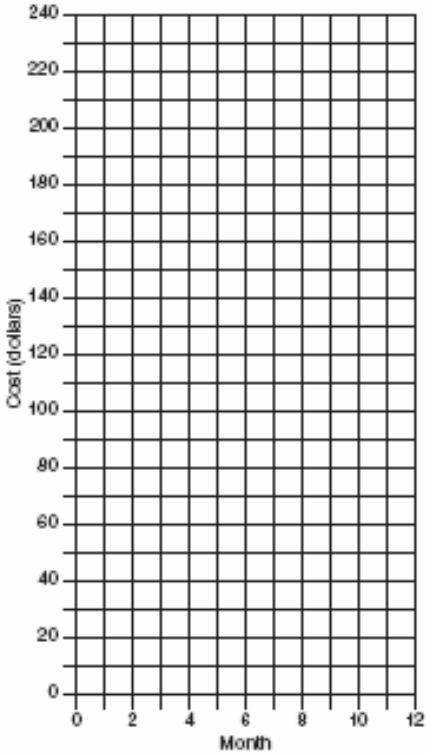

b On the accompanying grid, graph and label each equation.
c From your graph, determine in which month Josie's cost will equal Ron's cost.

510.

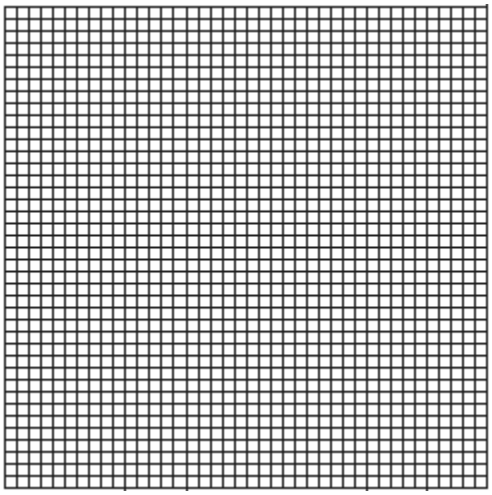

060335a, P.I. A.A.7
The senior class is sponsoring a dance. The cost of a student disk jockey is $40, and tickets sell for $2 each. Write a linear equation and, on the accompanying grid, graph the equation to represent the relationship between the number of tickets sold and the profit from the dance. Then find how many tickets must be sold to break even.

511.

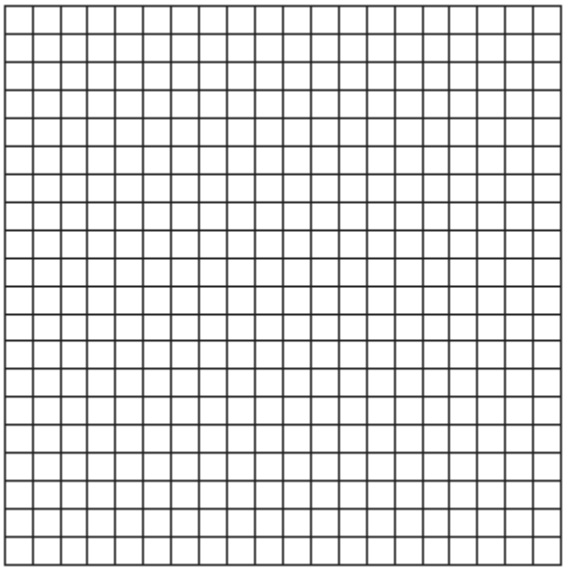

010329a, P.I. A.A.7
Currently, Tyrone has $60 and his sister has $135. Both get an allowance of $5 each week. Tyrone decides to save his entire allowance, but his sister spends all of hers each week plus an additional $10 each week. After how many weeks will they each have the same amount of money? [The use of the grid is optional.]

512. 010130a, P.I. A.A.7
Juan has a cellular phone that costs $12.95 per month plus 25¢ per minute for each call. Tiffany has a cellular phone that costs $14.95 per month plus 15¢ per minute for each call. For what number of minutes do the two plans cost the same?

513. 060117a, P.I. A.A.7
A hotel charges $20 for the use of its dining room and $2.50 a plate for each dinner. An association gives a dinner and charges $3 a plate but invites four nonpaying guests. If each person has one plate, how many paying persons must attend for the association to collect the exact amount needed to pay the hotel?

[A] 60 [B] 20 [C] 44 [D] 40

514. 010035a, P.I. A.A.7
The Excel Cable Company has a monthly fee of $32.00 and an additional charge of $8.00 for each premium channel. The Best Cable Company has a monthly fee of $26.00 and additional charge of $10.00 for each premium channel. The Horton family is deciding which of these two cable companies to subscribe to.
a For what number of premium channels will the total monthly subscription fee for the Excel and Best Cable companies be the same?
b The Horton family decides to subscribe to 2 premium channels for a period of one year.
(1) Which cable company should they subscribe to in order to spend less money?
(2) How much money will the Hortons save in one year by using the less expensive company?

SYSTEMS OF LINEAR INEQUALITIES

515.

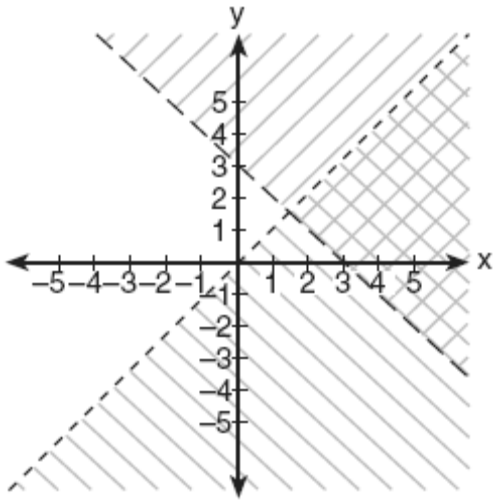

080615a, P.I. A.A.40
Which ordered pair is in the solution set of the system of inequalities shown in the accompanying graph?

[A] (0,0) [B] (3,2) [C] (1,5) [D] (0,1)

516.

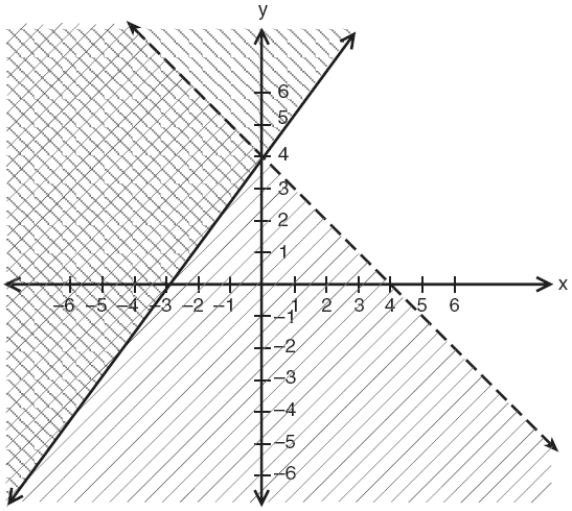

010528a, P.I. A.A.40
Which point is in the solution set of the system of inequalities shown in the accompanying graph?

[A] (-4, 1) [B] (4, -1)
[C] (0, 4) [D] (2, 4)

517.

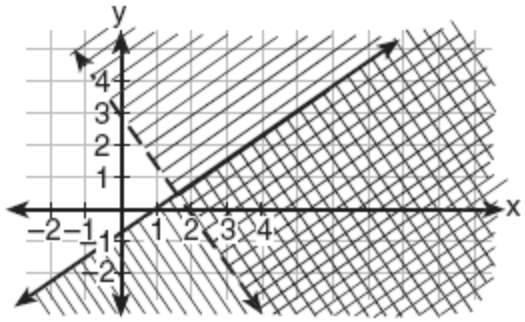

060620a, P.I. A.A.40
Which coordinate point is in the solution set for the system of inequalities shown in the accompanying graph?

[A] (0,1) [B] (2,2)
[C] (1,-1) [D] (3,1)

518.

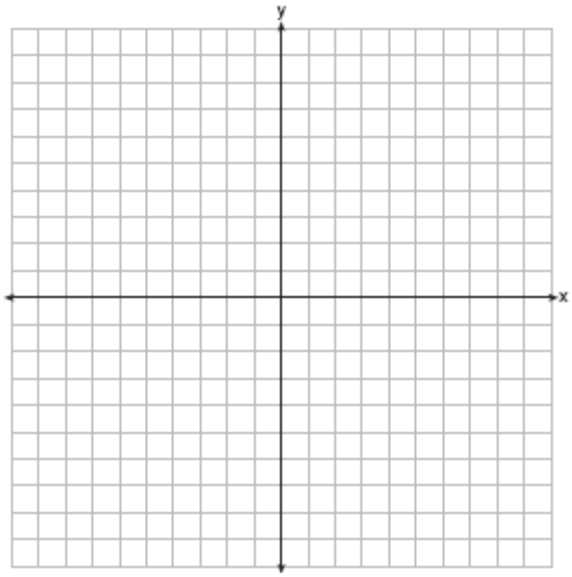

010738a, P.I. A.G.7
Graph the following systems of inequalities on the accompanying set of axes and label the solution set *S*:

$$y > x - 4$$
$$y + x \geq 2$$

[Only a graphic solution can receive full credit.]

LINEAR PROGRAMMING

519.

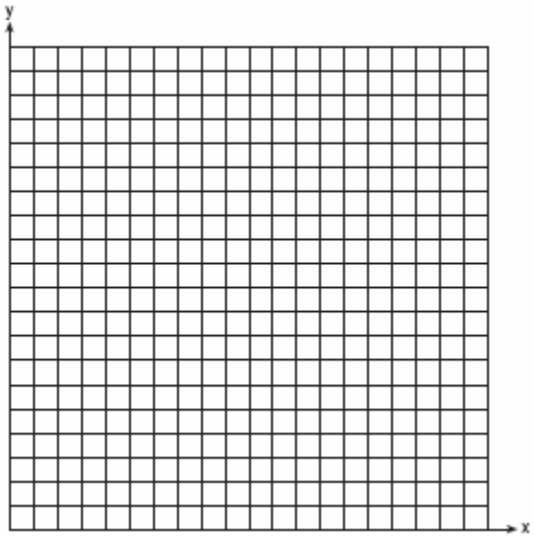

010234a, P.I. A.G.7
A company manufactures bicycles and skateboards. The company's daily production of bicycles cannot exceed 10, and its daily production of skateboards must be less than or equal to 12. The combined number of bicycles and skateboards cannot be more than 16. If *x* is the number of bicycles and *y* is the number of skateboards, graph on the accompanying set of axes the region that contains the number of bicycles and skateboards the company can manufacture daily.

SOLVING NONLINEAR SYSTEMS

520.

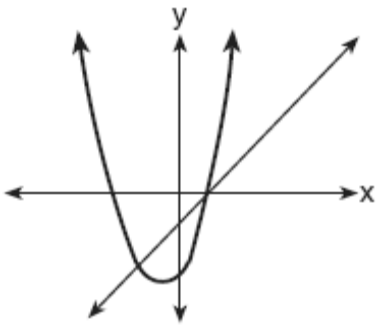

060507a
The accompanying diagram shows the graphs of a linear equation and a quadratic equation.

How many solutions are there to this system of equations?

[A] 0 [B] 3 [C] 2 [D] 1

521. 060018a, P.I. A.A.11
The graphs of the equations $y = x^2 + 4x - 1$ and $y + 3 = x$ are drawn on the same set of axes. At which point do the graphs intersect?

[A] (1, 4) [B] (-2, 1)
[C] (1, -2) [D] (-2, -5)

522. 080135a, P.I. A.A.11
Solve the following system of equations algebraically:

$$y = x^2 + 4x - 2$$
$$y = 2x + 1$$

523.

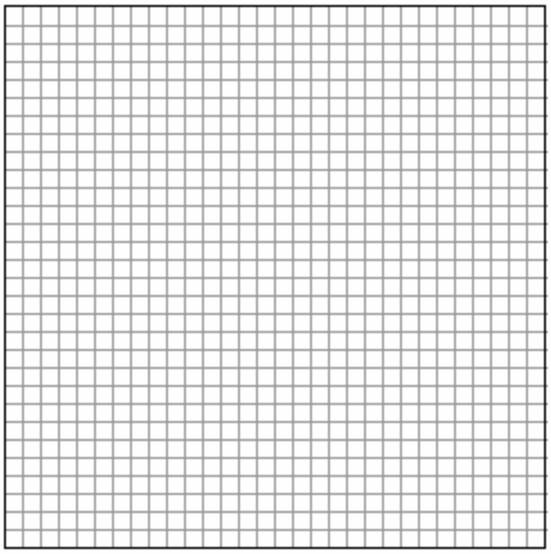

080538a, P.I. A.A.11
Solve the following system of equations:

$$y = x^2 + 4x + 1$$
$$y = 5x + 3$$

[The use of the grid is optional.]

524.

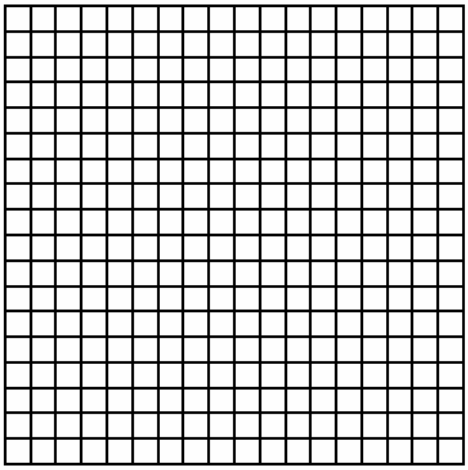

069935a, P.I. A.A.11
Solve the following system of equations algebraically or graphically for x and y:

$$y = x^2 + 2x - 1$$
$$y = 3x + 5$$

525.

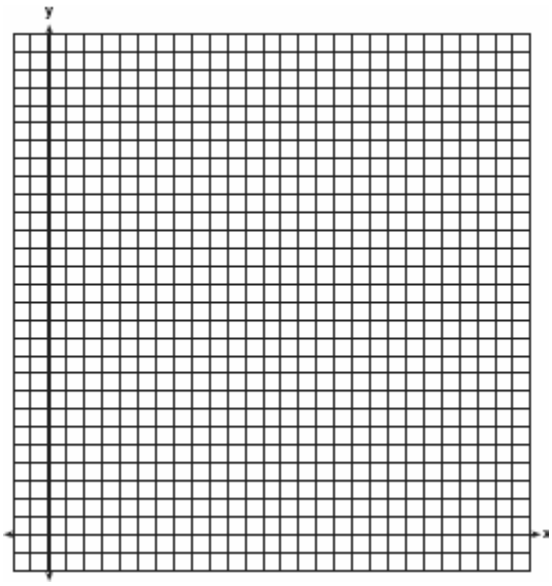

060235a, P.I. A.G.9
A rocket is launched from the ground and follows a parabolic path represented by the equation $y = -x^2 + 10x$. At the same time, a flare is launched from a height of 10 feet and follows a straight path represented by the equation $y = -x + 10$. Using the accompanying set of axes, graph the equations that represent the paths of the rocket and the flare, and find the coordinates of the point or points where the paths intersect.

526. 060119a
What is the total number of points of intersection in the graphs of the equations $x^2 + y^2 = 16$ and $y = 4$?

[A] 2 [B] 3 [C] 0 [D] 1

527. 080625a
What is the total number of points of intersection of the graphs of the equations $x^2 + y^2 = 16$ and $y = x$?

[A] 3 [B] 1 [C] 4 [D] 2

528.

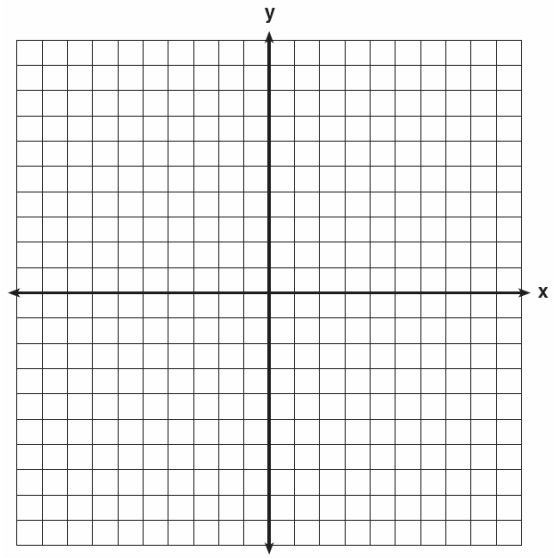

010029a
On the set of axes provided below, sketch a circle with a radius of 3 and center at (2,1) and also sketch the graph of the line $2x + y = 8$.

b What is the total number of points of intersection of the two graphs?

529. 010839a

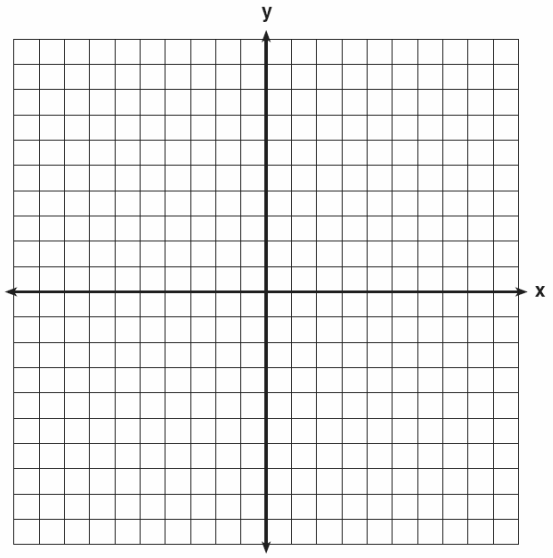

On the accompanying set of axes, graph the parabola whose equation is $y = x^2 - 2x - 8$ over the interval $-3 \le x \le 5$ and graph the circle whose center is at (1,-5) and whose radius is 4. Using your graphs, determine how many points of intersection the two graphs have.

530.

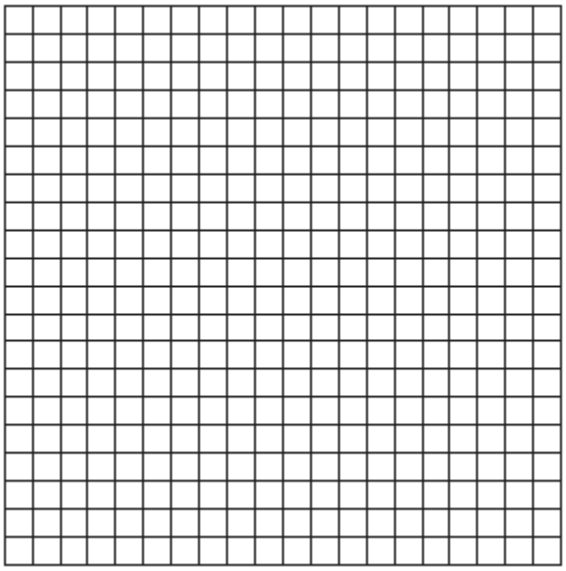

060439a
Solve the following system of equations algebraically or graphically:

$$x^2 + y^2 = 25$$
$$3y - 4x = 0$$

[The use of the accompanying grid is optional.]

POWERS

ZERO AND NEGATIVE POWERS

531. 060020a, P.I. A2.A.8
What is the value of 3^{-2}?

[A] $-\frac{1}{9}$ [B] 9 [C] $\frac{1}{9}$ [D] -9

532. 080522a, P.I. A2.A.8
What is the value of 2^{-3}?

[A] $\frac{1}{6}$ [B] -6 [C] $\frac{1}{8}$ [D] -8

533. 010723a, P.I. A2.A.8
What is the value of $3^0 + 3^{-2}$?

[A] 0 [B] $1\frac{1}{9}$ [C] $\frac{1}{9}$ [D] 6

534. 080730a, P.I. A2.A.8
The expression $(\frac{3}{4})^2 \bullet (\frac{1}{4})^{-2}$ is equivalent to

[A] 9 [B] $\frac{9}{16}$ [C] $\frac{9}{256}$ [D] 3

535. 080119a, P.I. A2.A.9
Which expression is equaivalent to $x^{-1} \cdot y^2$?

[A] xy^2 [B] $\frac{y^2}{x}$ [C] $\frac{x}{y^2}$ [D] xy^{-2}

536. 010511a, P.I. A2.A.9
Which expression is equivalent to x^{-4} ?

[A] $\frac{1}{x^4}$ [B] x^4 [C] $-4x$ [D] 0

OPERATIONS WITH POWERS

537. 010413a, P.I. A.A.12
The expression $8^{-4} \cdot 8^6$ is equivalent to

[A] 8^{-24} [B] 8^{-2} [C] 8^{10} [D] 8^2

538. 060312a, P.I. A.A.12
The expression $3^2 \cdot 3^3 \cdot 3^4$ is equivalent to

[A] 3^9 [B] 27^9 [C] 3^{24} [D] 27^{24}

539. 069911a, P.I. A.A.12
The expression $2^3 \cdot 4^2$ is equivalent to

[A] 8^6 [B] 2^{12} [C] 2^7 [D] 8^5

540. 010008a, P.I. A.A.12
The expression $(x^2z^3)(xy^2z)$ is equivalent to

[A] $x^3y^2z^4$ [B] $x^4y^2z^5$
[C] $x^3y^3z^4$ [D] $x^2y^2z^3$

541. 080001a, P.I. A.A.12
The product of $2x^3$ and $6x^5$ is

[A] $10x^{15}$ [B] $10x^8$
[C] $12x^{15}$ [D] $12x^8$

542. 010205a, P.I. A.A.12
The product of $3x^2y$ and $-4xy^3$ is

[A] $-12x^3y^4$ [B] $12x^3y^4$
[C] $-12x^2y^3$ [D] $12x^2y^3$

543. 010306a, P.I. A.A.12
The product of $3x^5$ and $2x^4$ is

[A] $6x^{20}$ [B] $5x^{20}$ [C] $5x^9$ [D] $6x^9$

544. 089906a, P.I. A.A.12
The product of $4x^2y$ and $2xy^3$ is

[A] $8x^2y^3$ [B] $8x^3y^4$
[C] $8x^3y^3$ [D] $8x^2y^4$

545. 080605a, P.I. A.A.12
What is the product of $10x^4y^2$ and $3xy^3$?

[A] $30x^5y^6$ [B] $30x^5y^5$
[C] $30x^4y^5$ [D] $30x^4y^6$

546. 060604a, P.I. A.A.12
What is the product of $\frac{1}{3}x^2y$ and $\frac{1}{6}xy^3$?

[A] $\frac{1}{9}x^3y^4$ [B] $\frac{1}{18}x^2y^3$
[C] $\frac{1}{2}x^2y^3$ [D] $\frac{1}{18}x^3y^4$

547. 010728a, P.I. A.A.12
The expression $(6x^3y^6)^2$ is equivalent to

[A] $12x^6y^{12}$ [B] $36x^5y^8$
[C] $6x^6y^{12}$ [D] $36x^6y^{12}$

548. 010529a, P.I. A.A.12
Expressed in its simplest form, $(3x^3)(2y)^2(4x^4)$ is equivalent to

[A] $48x^7y^2$ [B] $24x^7y^2$
[C] $48x^{12}y^2$ [D] $24x^{12}y^2$

549. 080405a, P.I. A.A.12
When $-9x^5$ is divided by $-3x^3$, $x \neq 0$, the quotient is

[A] $3x^2$ [B] $-3x^2$
[C] $27x^8$ [D] $-27x^{15}$

550. 060005a, P.I. A.A.12
The quotient of $-\frac{15x^8}{5x^2}$, $x \neq 0$, is

[A] $-10x^6$ [B] $-3x^6$
[C] $-10x^4$ [D] $-3x^4$

551. 060707a, P.I. A.A.12
The expression $\frac{-32x^8}{4x^2}$, $x \neq 0$, is equivalent to

[A] $-8x^4$ [B] $8x^4$
[C] $8x^6$ [D] $-8x^6$

552. 060518a, P.I. A.A.12
If $x \neq 0$, then $\frac{(x^2)^3}{x^5} \cdot 1000$ is equivalent to

[A] $1000x$ [B] $1000 + x$
[C] 1000 [D] 0

553. 080526a, P.I. A.A.12
The expression $\frac{5x^6y^2}{x^8y}$ is equivalent to

[A] $\frac{5y^3}{x^{14}}$ [B] $5x^{14}y^3$
[C] $\frac{5y}{x^2}$ [D] $5x^2y$

554. 010817a, P.I. A.A.12
The expression $\frac{4x^2y^3}{2xy^4}$ is equivalent to

[A] $\frac{2y}{x}$ [B] $-2xy$ [C] $2xy$ [D] $\frac{2x}{y}$

SCIENTIFIC NOTATION

555. 080004a, P.I. 7.N.6
Expressed in decimal notation, 4.726×10^{-3} is

[A] 0.004726 [B] 4,726
[C] 0.04726 [D] 472.6

556. 060301a, P.I. 7.N.6
The number 8.375×10^{-3} is equivalent to

[A] 0.08375 [B] 8,375
[C] 0.008375 [D] 0.0008375

557. 080424a, P.I. 7.N.6
The number 1.56×10^{-2} is equivalent to

[A] 156 [B] 0.0156
[C] 0.00156 [D] 0.156

558. 080511a, P.I. 7.N.5
The expression 0.62×10^3 is equivalent to

[A] 62,000 [B] 0.062
[C] 6.2×10^4 [D] 6.2×10^2

559. 089904a, P.I. 7.N.7
Which expression is equivalent to 6.02×10^{23}?

[A] 602×10^{21} [B] 0.602×10^{21}
[C] 60.2×10^{21} [D] 6020×10^{21}

560. 080210a, P.I. 7.N.5
If 0.0347 is written by a scientist in the form 3.47×10^n, the value of n is

[A] -3 [B] 3 [C] -2 [D] 2

561. 060720a, P.I. 7.N.5
According to the 2000 census, the population of New York State was approximately 18,900,000. How is this number expressed in scientific notation?

[A] 18.9×10^{6} [B] 1.89×10^{7}
[C] 1890×10^{4} [D] 189×10^{5}

562. 010111a, P.I. 7.N.5
The distance from Earth to the Sun is approximately 93 million miles. A scientist would write that number as

[A] 93×10^{7} [B] 93×10^{10}
[C] 9.3×10^{6} [D] 9.3×10^{7}

563. 080715a, P.I. 7.N.5
The video of the movie *Star Wars* earned $193,500,000 in rental fees during its first year. Expressed in scientific notation, the number of dollars earned is

[A] 193.5×10^{6} [B] 1935×10^{8}
[C] 1.935×10^{6} [D] 1.935×10^{8}

564. 080607a, P.I. 7.N.5
A micron is a unit used to measure specimens viewed with a microscope. One micron is equivalent to 0.00003937 inch. How is this number expressed in scientific notation?

[A] 3.937×10^{-5} [B] 3.937×10^{5}
[C] 3937×10^{-8} [D] 3937×10^{8}

565. 010206a, P.I. 7.N.5
The approximate number of seconds in a year is 32,000,000. When this number is written in scientific notation, the numerical value of the exponent is

[A] 8 [B] 7 [C] -7 [D] 6

566. 060504a, P.I. 7.N.5
The mass of an orchid seed is approximately 0.0000035 gram. Written in scientific notation, that mass is equivalent to 3.5×10^{n}. What is the value of n?

[A] -7 [B] -6 [C] -5 [D] -8

567. 010609a, P.I. 7.N.5
The size of a certain type of molecule is 0.00009078 inch. If this number is expressed as 9.078×10^{n}, what is the value of n?

[A] 8 [B] 5 [C] -5 [D] -8

568. 060628a
What is the sum of 6×10^{3} and 3×10^{2} ?

[A] 6.3×10^{3} [B] 18×10^{5}
[C] 9×10^{5} [D] 9×10^{6}

569. 060207a, P.I. A.N.4
If 3.85×10^{6} is divided by 385×10^{4}, the result is

[A] 0.01 [B] 1
[C] 3.85×10^{10} [D] 3.85×10^{4}

570. 010319a, P.I. A.N.4
What is the value of $\frac{6.3\times10^{8}}{3\times10^{4}}$ in scientific notation?

[A] 2.1×10^{2} [B] 2.1×10^{4}
[C] 2.1×10^{-2} [D] 2.1×10^{-4}

571. 010018a, P.I. A.N.4
If the number of molecules in 1 mole of a substance is 6.02×10^{23}, then the number of molecules in 100 moles is

[A] 6.02×10^{22} [B] 6.02×10^{25}
[C] 6.02×10^{21} [D] 6.02×10^{24}

572. 060429a, P.I. A.N.4
If the mass of a proton is 1.67×10^{-24} gram, what is the mass of 1,000 protons?

[A] 1.67×10^{-23} [B] 1.67×10^{-22}
[C] 1.67×10^{-21} [D] 1.67×10^{-27}

RADICALS

SQUARE ROOTS

573. 010001a, P.I. 7.N.18
The expression $\sqrt{93}$ is a number between

[A] 8 and 9 [B] 3 and 9
[C] 46 and 47 [D] 9 and 10

574.

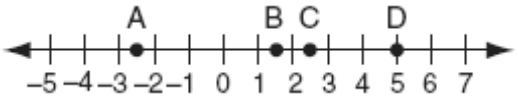

010703a, P.I. 7.N.18
Which point on the accompanying number line best represents the position of $\sqrt{5}$?

[A] *B* [B] *A* [C] *C* [D] *D*

575. 060706a
The expression $\sqrt{54-b}$ is equivalent to a positive integer when *b* is equal to

[A] 16 [B] -10 [C] 54 [D] 4

576. 060502a, P.I. 7.A.6
The amount of time, *t*, in seconds, it takes an object to fall a distance, *d*, in meters, is expressed by the formula $t = \sqrt{\frac{d}{4.9}}$.
Approximately how long will it take an object to fall 75 meters?

[A] 3.9 sec [B] 0.26 sec
[C] 2.34 sec [D] 7.7 sec

SIMPLIFYING RADICALS

577. 089902a, P.I. A.N.2
The expression $\sqrt{50}$ can be simplified to

[A] $2\sqrt{25}$ [B] $25\sqrt{2}$
[C] $5\sqrt{2}$ [D] $5\sqrt{10}$

578. 010530a, P.I. A.N.2
When $\sqrt{72}$ is expressed in simplest $a\sqrt{b}$ form, what is the value of *a*?

[A] 2 [B] 8 [C] 6 [D] 3

579. 080125a, P.I. A2.A.13
Simplify: $\sqrt{50r^2s^4}$

580. 010422a, P.I. A2.A.13
If a > 0, then $\sqrt{9a^2+16a^2}$ equals

[A] $5\sqrt{a}$ [B] $5a$ [C] $\sqrt{7a}$ [D] $7a$

OPERATIONS WITH RADICALS

581. 060316a, P.I. A.N.3
The sum of $\sqrt{18}$ and $\sqrt{72}$ is

[A] $9\sqrt{2}$ [B] $\sqrt{90}$
[C] $3\sqrt{10}$ [D] $6\sqrt{3}$

582. 010311a, P.I. A.N.3
The sum of $\sqrt{75}$ and $\sqrt{3}$ is

[A] 18 [B] $\sqrt{78}$ [C] 15 [D] $6\sqrt{3}$

583. 069920a, P.I. A.N.3
The expression $\sqrt{27}+\sqrt{12}$ is equivalent to

[A] $13\sqrt{3}$ [B] $5\sqrt{3}$
[C] $5\sqrt{6}$ [D] $\sqrt{39}$

584. 060512a, P.I. A.N.3
The expression $\sqrt{50}+\sqrt{32}$ is equivalent to

[A] 18 [B] $9\sqrt{2}$ [C] $\sqrt{82}$ [D] 6

585. 060724a, P.I. A.N.3
The expression $\sqrt{28}+\sqrt{63}$ is equivalent to

[A] $13\sqrt{7}$ [B] $6\sqrt{7}$
[C] $\sqrt{91}$ [D] $5\sqrt{7}$

586. 080614a, P.I. A.N.3
What is the sum of $\sqrt{50}$ and $\sqrt{32}$?

[A] $20\sqrt{20}$ [B] $\sqrt{82}$
[C] $9\sqrt{2}$ [D] $\sqrt{2}$

587. 080712a, P.I. A.N.3
What is the sum of $\sqrt{50}$ and $\sqrt{8}$?

[A] $7\sqrt{2}$ [B] $29\sqrt{2}$
[C] $9\sqrt{2}$ [D] $\sqrt{58}$

588. 080524a, P.I. A.N.3
What is the sum of $5\sqrt{7}$ and $3\sqrt{28}$?

[A] $9\sqrt{7}$ [B] $60\sqrt{7}$
[C] $8\sqrt{35}$ [D] $11\sqrt{7}$

589. 010826a, P.I. A.N.3
The expression $\sqrt{28}-\sqrt{7}$ is equivalent to

[A] 4 [B] $\sqrt{7}$ [C] $3\sqrt{7}$ [D] 2

590. 080016a, P.I. A.N.3
The expression $2\sqrt{50}-\sqrt{2}$ is equivalent to

[A] $9\sqrt{2}$ [B] 10
[C] $2\sqrt{48}$ [D] $49\sqrt{2}$

591. 060627a, P.I. A.N.3
Expressed in simplest radical form, the product of $\sqrt{6}\cdot\sqrt{15}$ is

[A] $3\sqrt{10}$ [B] $\sqrt{90}$
[C] $9\sqrt{10}$ [D] $3\sqrt{15}$

592. 010103a, P.I. A2.A.13
If $x>0$, the expression $(\sqrt{x})(\sqrt{2x})$ is equivalent to

[A] $2x$ [B] $x^2\sqrt{2}$
[C] $x\sqrt{2}$ [D] $\sqrt{2x}$

593. 010622a, P.I. A.N.3
The expression $\dfrac{6\sqrt{20}}{3\sqrt{5}}$ is equivalent to

[A] $3\sqrt{15}$ [B] 8 [C] $2\sqrt{15}$ [D] 4

594. 060218a, P.I. A.N.3
The expression $\sqrt{90}\cdot\sqrt{40}-\sqrt{8}\cdot\sqrt{18}$ simplifies to

[A] 48 [B] 22.9 [C] 3,456 [D] 864

RATIONALS

MULTIPLICATION AND DIVISION OF RATIONALS

595. 080022a, P.I. A.A.18
Perform the indicated operation and express the result in simplest terms: $\dfrac{x}{x+3}\div\dfrac{3x}{x^2-9}$

ADDITION AND SUBTRACTION OF RATIONALS

596. 060412a
What is the least common denominator of $\dfrac{1}{2}$, $\dfrac{2}{7x}$, and $\dfrac{5}{x}$?

[A] $9x$ [B] $14x$ [C] $2x$ [D] $14x^2$

597. 089911a, P.I. A.A.17

Which expression is equivalent to $\frac{a}{x}+\frac{b}{2x}$?

[A] $\frac{a+b}{2x}$ [B] $\frac{a+b}{3x}$

[C] $\frac{2a+b}{x}$ [D] $\frac{2a+b}{2x}$

598. 080207a, P.I. A.A.17

The sum of $\frac{3}{x}+\frac{2}{5}$, $x \neq 0$, is

[A] $\frac{5}{x+5}$ [B] $\frac{1}{x}$

[C] $\frac{2x+15}{5x}$ [D] $\frac{2x+15}{x+5}$

599. 010423a, P.I. A.A.17

What is the sum of $\frac{2}{x}$ and $\frac{x}{2}$?

[A] $\frac{4+x^2}{2x}$ [B] $\frac{4+x}{2x}$

[C] 1 [D] $\frac{2+x}{2x}$

600. 060727a, P.I. A.A.17

What is the sum of $\frac{3}{7n}$ and $\frac{7}{3n}$?

[A] $\frac{10}{21n}$ [B] $\frac{42}{21n}$ [C] $\frac{58}{21n}$ [D] $\frac{1}{n}$

601. 010016a, P.I. A.A.17

The expression $\frac{y}{x}-\frac{1}{2}$ is equivalent to

[A] $\frac{x-2y}{2x}$ [B] $\frac{2y-x}{2x}$

[C] $\frac{1-y}{2x}$ [D] $\frac{y-1}{x-2}$

602. 069906a, P.I. A.A.16

Expressed as a single fraction, what is $\frac{1}{x+1}+\frac{1}{x}$, $x \neq 0,-1$?

[A] $\frac{3}{x^2}$ [B] $\frac{2x+1}{x^2+x}$

[C] $\frac{2}{2x+1}$ [D] $\frac{2x+3}{x^2+x}$

SOLVING RATIONALS

603. 060612a, P.I. A.A.26

What is the value of x in the equation $\frac{x}{2x+1}=\frac{4}{3}$?

[A] $-\frac{1}{5}$ [B] $-\frac{5}{4}$ [C] $-\frac{4}{5}$ [D] -5

604. 010131a, P.I. A.A.26

Solve algebraically for x: $\frac{1}{x}=\frac{x+1}{6}$

605. 080439a, P.I. A.A.26

Solve for all values of x that satisfy the equation $\frac{x}{x+3}=\frac{5}{x+7}$.

606. 010825a, P.I. A.A.26

If $\frac{5}{n}-\frac{1}{2}=\frac{3}{6n}$, what is the value of n?

[A] 9 [B] -2 [C] 2 [D] $\frac{2}{7}$

RATIONAL EXPRESSIONS

607. 080422a, P.I. A.A.15

For which value of x is the expression $\frac{x-7}{x+2}$ undefined?

[A] 2 [B] -2 [C] 0 [D] 7

608. 010822a, P.I. A.A.15

For which value of x is the expression $\frac{6-x}{x+2}$ undefined?

[A] 6 [B] -2 [C] 2 [D] 0

609. 060319a, P.I. A.A.15

For which value of x is the expression $\frac{3x-6}{x-4}$ undefined?

[A] -4 [B] 2 [C] 0 [D] 4

610. 080610a, P.I. A.A.15

For which value of x is the expression $\frac{3}{x-2}$ undefined?

[A] 3 [B] -2 [C] 2 [D] 0

611. 010607a, P.I. A.A.15

For which value of x will the fraction $\frac{3}{2x+4}$ be undefined?

[A] -2 [B] -4 [C] 2 [D] 0

612. 010716a, P.I. A.A.15

Which expression is undefined when $w = 3$?

[A] $\frac{w-3}{w+1}$ [B] $\frac{w+1}{w^2-3w}$

[C] $\frac{w^2+2w}{5w}$ [D] $\frac{3w}{3w^2}$

613. 010109a, P.I. A.A.14

If $x \neq 0$, the expression $\frac{x^2+2x}{x}$ is equivalent to

[A] 4 [B] $3x$ [C] 2 [D] $x+2$

614. 060102a, P.I. A.A.14

Which polynomial is the quotient of $\frac{6x^3+9x^2+3x}{3x}$?

[A] $2x+3$ [B] $2x^2+3x+1$

[C] $2x^2+3x$ [D] $6x^2+9x$

615. 010631a, P.I. A.A.16

Simplify: $\frac{x^2+6x+5}{x^2-25}$

616. 069924a, P.I. A.A.16

Simplify: $\frac{9x^2-15xy}{9x^2-25y^2}$

ANGLES

CONSTRUCTIONS

1.

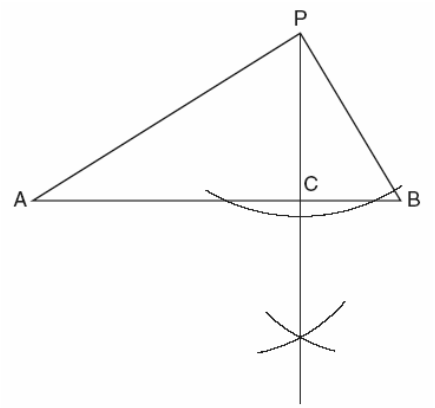

010420a, P.I. G.G.19
In the accompanying diagram of a construction, what does $\overline{PC}$ represent?

[A] an altitude drawn to $\overline{AB}$

[B] the perpendicular bisector of $\overline{AB}$

[C] the bisector of $\angle APB$

[D] a median drawn to $\overline{AB}$

2.

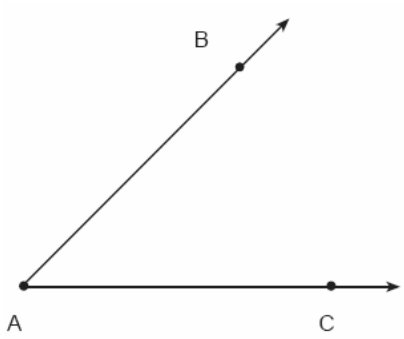

060022a, P.I. G.G.17
Using only a ruler and compass, construct the bisector of angle BAC in the accompanying diagram.

3.

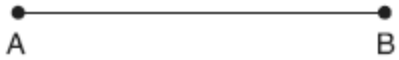

060734a, P.I. G.G.18
Using a compass and straightedge, construct the perpendicular bisector of $\overline{AB}$ shown below. Show all construction marks.

4.

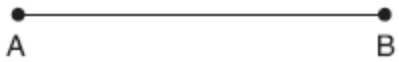

060435a, P.I. G.G.18
Using only a compass and a straightedge, construct the perpendicular bisector of $\overline{AB}$ and label it c. [Leave all construction marks.]

5.

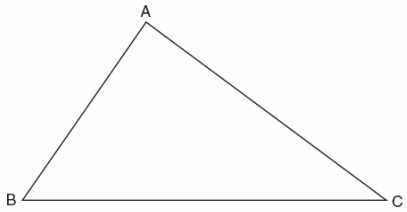

060325a
On the accompanying diagram of ΔABC, use a compass and a straightedge to construct a median from A to $\overline{BC}$.

6.

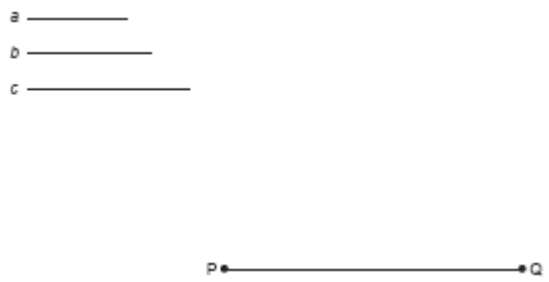

010225a
Construct a triangle with sides of lengths *a*, *b*, and *c*, as shown below. Be sure the longest side of your triangle lies on $\overline{PQ}$ and that point *P* is one of the triangle's vertices. [*Show all arcs necessary for a valid construction.*]

COMPLEMENTARY SUPPLEMENTARY AND VERTICAL ANGLES

7.

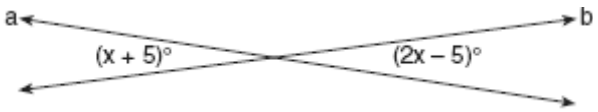

060601a, P.I. 8.G.1
In the accompanying diagram, line *a* intersects line *b*.

What is the value of *x*?

[A] -10 [B] 10 [C] 90 [D] 5

8.

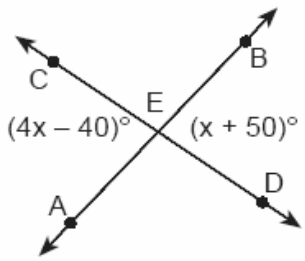

010229a, P.I. 8.G.1
In the accompanying diagram, $\overline{AB}$ and $\overline{CD}$ intersect at *E*. If $m\angle AEC = 4x - 40$ and $m\angle BED = x + 50$, find the number of degrees in $\angle AEC$.

9.

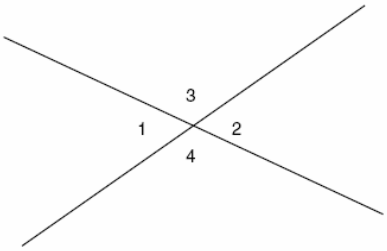

010128a, P.I. 8.G.3
In the accompanying figure, two lines intersect, $m\angle 3 = 6t + 30$, and $m\angle 2 = 8t - 60$. Find the number of degrees in $m\angle 4$.

10.

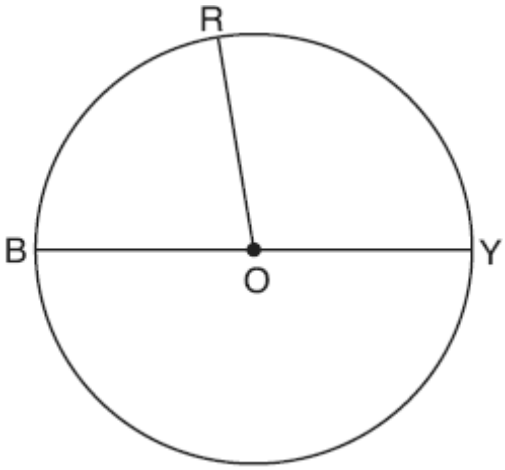

010836a, P.I. 8.G.3
In the accompanying diagram, $\overline{BY}$ is a diameter of circle *O*, the measure of central angle *ROY* is $(x + 60)°$, and the measure of central angle *ROB* is $(3x - 20)°$. Find the number of degrees in the measure of central angle *ROY*.

11. 080407a, P.I. 8.G.1
$\overleftrightarrow{AB}$ and $\overleftrightarrow{CD}$ intersect at point *E*, $m\angle AEC = 6x + 20$, and $m\angle DEB = 10x$. What is the value of *x*?

[A] $4\frac{3}{8}$ [B] 5 [C] 10 [D] $21\frac{1}{4}$

12. 080638a, P.I. 8.G.1
$\overleftrightarrow{AB}$ and $\overleftrightarrow{CD}$ intersect at *E*. If $m\angle AEC = 5x - 20$ and $m\angle BED = x + 50$, find, in degrees, $m\angle CEB$.

13. 010313a, P.I. 8.G.3
If the measure of an angle is represented by $2x$, which expression represents the measure of its complement?

[A] $88x$ [B] $90 - 2x$

[C] $90 + 2x$ [D] $180 - 2x$

14. 060621a, P.I. 8.G.3
The measures of two complementary angles are represented by $(3x+15)$ and $(2x-10)$. What is the value of x?

[A] 19 [B] 37 [C] 17 [D] 35

15. 010823a, P.I. 8.G.3
Two angles are complementary. The measure of one angle is 15° more than twice the other. What is the measure of the *smaller* angle?

[A] 55° [B] 25° [C] 65° [D] 35°

16. 060414a, P.I. 8.G.3
The ratio of two supplementary angles is 2:7. What is the measure of the *smaller* angle?

[A] 40° [B] 14° [C] 20° [D] 10°

17. 010624a, P.I. 8.G.3
The ratio of two supplementary angles is 3:6. What is the measure of the *smaller* angle?

[A] 20° [B] 30° [C] 10° [D] 60°

18. 080431a, P.I. 8.G.3
Two angles are complementary. One angle has a measure that is five times the measure of the other angle. What is the measure, in degrees, of the larger angle?

ANGLES INVOLVING PARALLEL LINES

19.

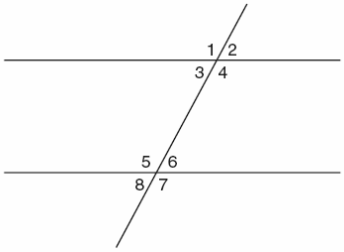

010320a, P.I. 8.G.4
In the accompanying figure, what is one pair of alternate interior angles?

[A] $\angle 1$ and $\angle 2$ [B] $\angle 4$ and $\angle 6$

[C] $\angle 6$ and $\angle 8$ [D] $\angle 4$ and $\angle 5$

20.

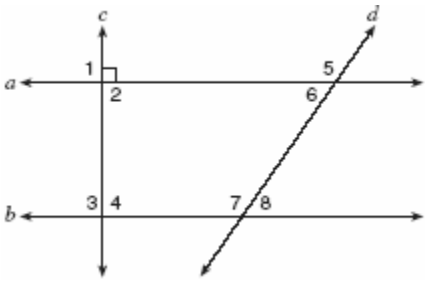

010502a, P.I. 8.G.4
In the accompanying diagram, lines a and b are parallel, and lines c and d are transversals.

Which angle is congruent to angle 8?

[A] 6 [B] 3 [C] 4 [D] 5

21.

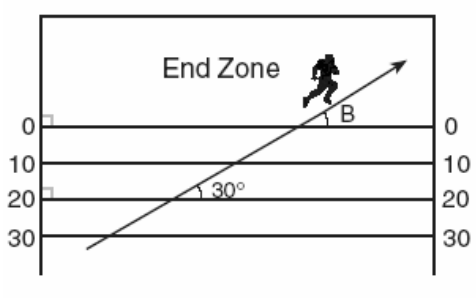

080421a, P.I. 8.G.4
The accompanying diagram shows a football player crossing the 20-yard line at an angle of 30° and continuing along the same path.

What is the measure of angle B, where the player crosses into the end zone?

[A] 30° [B] 150° [C] 60° [D] 180°

22.

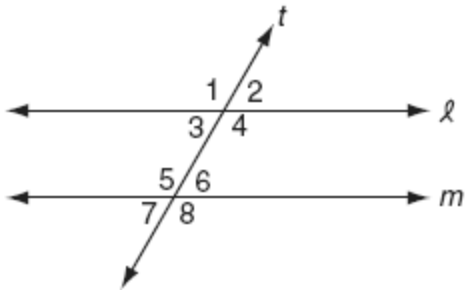

080613a, P.I. 8.G.4
In the accompanying diagram, line ℓ is parallel to line *m*, and line *t* is a transversal.

Which must be a true statement?

[A] $m\angle 2 + m\angle 5 = 180$

[B] $m\angle 1 + m\angle 8 = 180$

[C] $m\angle 3 + m\angle 6 = 180$

[D] $m\angle 1 + m\angle 4 = 180$

23.

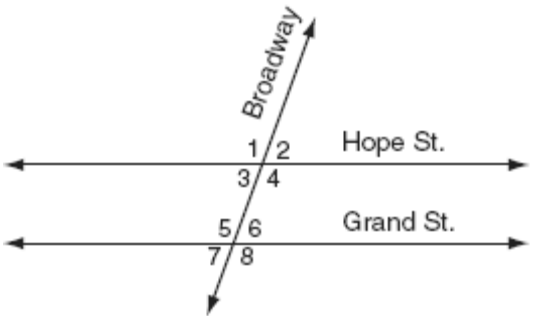

010702a, P.I. 8.G.5
The accompanying diagram shows two parallel roads, Hope Street and Grand Street, crossed by a transversal road, Broadway.

If $m\angle 1 = 110$, what is the measure of $\angle 7$?

[A] 40° [B] 110° [C] 70° [D] 180°

24.

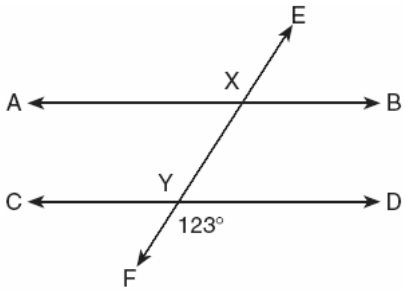

060122a, P.I. 8.G.5
In the accompanying diagram, parallel lines $\overline{AB}$ and $\overline{CD}$ are intersected by transversal $\overline{EF}$ at points *X* and *Y*, and $m\angle FYD = 123$. Find $m\angle AXY$.

25.

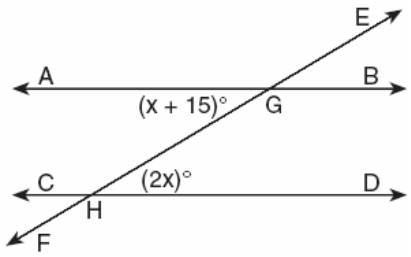

010402a, P.I. 8.A.12
In the accompanying diagram, parallel lines $\overleftrightarrow{AB}$ and $\overleftrightarrow{CD}$ are intersected by transversal $\overleftrightarrow{EF}$ at points G and H, respectively, $m\angle AGH = x + 15$, and $m\angle GHD = 2x$.

Which equation can be used to find the value of x?

[A] $2x + x + 15 = 90$

[B] $2x = x + 15$ [C] $2x + x + 15 = 180$

[D] $2x(x + 15) = 0$

26.

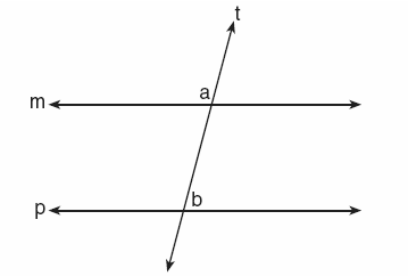

060324a, P.I. 8.A.12
In the accompanying diagram, line m is parallel to line p, line t is a transversal, $m\angle a = 3x + 12$, and $m\angle b = 2x + 13$. Find the value of x.

27.

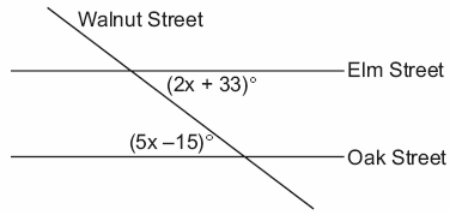

060226a, P.I. 8.A.12
Two parallel roads, Elm Street and Oak Street, are crossed by a third, Walnut Street, as shown in the accompanying diagram. Find the number of degrees in the acute angle formed by the intersection of Walnut Street and Elm Street.

28.

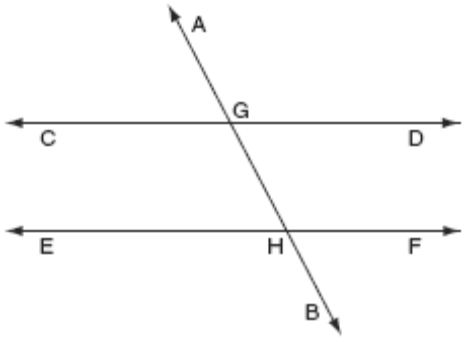

010639a, P.I. 8.A.12
In the accompanying diagram, $\overleftrightarrow{CD} \parallel \overleftrightarrow{EF}$, $\overleftrightarrow{AB}$ is a transversal, $m\angle DGH = 2x$, and $m\angle FHB = 5x - 51$. Find the measure, in degrees, of $\angle BHE$.

29.

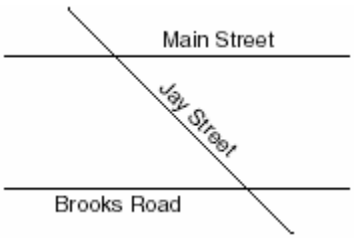

080510a, P.I. 8.A.12
The accompanying diagram shows two parallel streets, Main Street and Brooks Road, intersected by Jay Street. The obtuse angle that Jay Street forms with Brooks Road is three times the measure of the acute angle that Jay Street forms with Main Street.

What is the measure of the acute angle formed by Jay Street and Main Street?

[A] 45° [B] 135° [C] 90° [D] 60°

TRIANGLES

INTERIOR AND EXTERIOR ANGLES OF TRIANGLES

30.

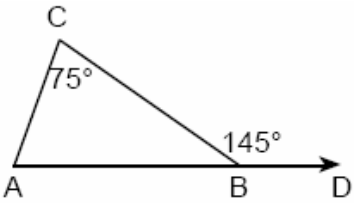

069912a, P.I. G.G.32
In the accompanying diagram of ΔABC, $\overline{AB}$ is extended to D, exterior angle CBD measures 145°, and $m\angle C = 75$.

What is $m\angle CAB$?

[A] 110 [B] 220 [C] 35 [D] 70

31.

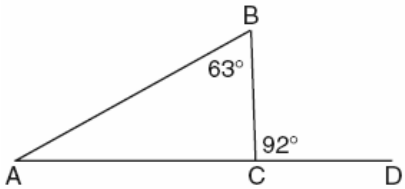

080121a, P.I. G.G.32
Triangle ABC, with side $\overline{AC}$ extended to D, is shown in the accompanying diagram. If $m\angle ABC = 63$ and $m\angle BCD = 92$, what is $m\angle BAC$?

32.

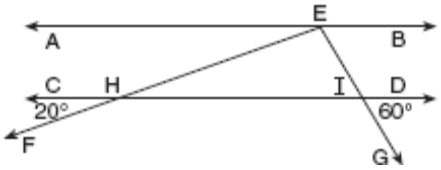

060606a, P.I. G.G.36
In the accompanying diagram, $\overleftrightarrow{AB} \parallel \overleftrightarrow{CD}$. From point E on $\overleftrightarrow{AB}$, transversals $\overrightarrow{EF}$ and $\overrightarrow{EG}$ are drawn, intersecting $\overleftrightarrow{CD}$ at H and I, respectively.

If $m\angle CHF = 20$ and $m\angle DIG = 60$, what is $m\angle HEI$?

[A] 100 [B] 80 [C] 60 [D] 120

33.

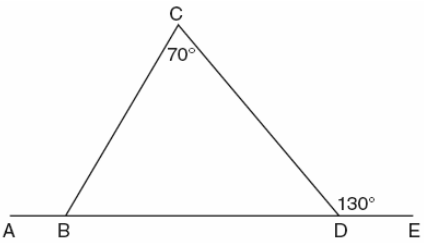

060431a, P.I. G.G.32
In the accompanying diagram of ΔBCD, $m\angle C = 70$, $m\angle CDE = 130$, and side $\overline{BD}$ is extended to A and to E. Find $m\angle CBA$.

34.

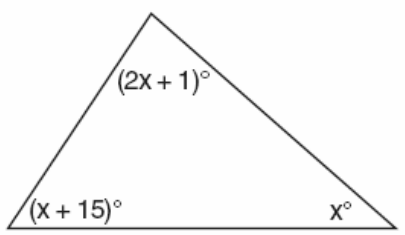

080216a, P.I. G.G.30
What is the measure of the largest angle in the accompanying triangle?

[A] 41 [B] 83 [C] 56 [D] 46.5

35. 010538a, P.I. G.G.30
In ΔABC, the measure of $\angle B$ is 21 less than four times the measure of $\angle A$, and the measure of $\angle C$ is 1 more than five times the measure of $\angle A$. Find the measure, in degrees, of *each* angle of ΔABC.

36.

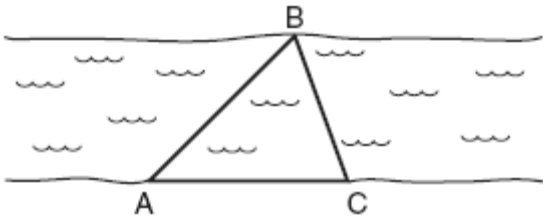

060629a, P.I. G.G.34
On the banks of a river, surveyors marked locations *A*, *B*, and *C*. The measure of $\angle ACB = 70°$ and the measure of $\angle ABC = 65°$.

Which expression shows the relationship between the lengths of the sides of this triangle?

[A] $BC < AC < AB$ [B] $BC < AB < AC$

[C] $AB < BC < AC$ [D] $AC < AB < BC$

37.

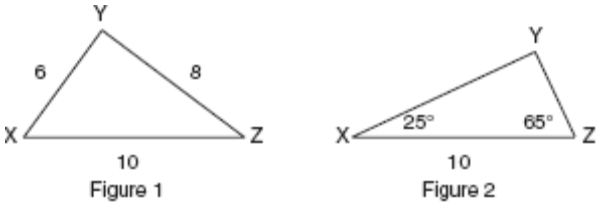

010119a, P.I. G.G.30, G.G.48
In which of the accompanying figures are segments *XY* and *YZ* perpendicular?

[A] both figure 1 and figure 2

[B] neither figure 1 nor figure 2

[C] figure 1, only [D] figure 2 only

38.

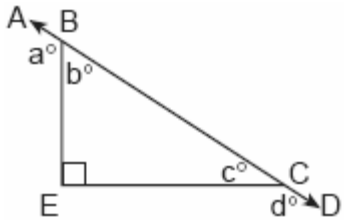

010216a, P.I. G.G.36
In the accompanying diagram, $\overleftrightarrow{ABCD}$ is a straight line, and angle *E* in triangle *BEC* is a right angle.

What does $a° + d°$ equal?

[A] 135° [B] 270°

[C] 160° [D] 180°

SPECIAL TRIANGLES

39. 060417a
Which phrase does *not* describe a triangle?

[A] obtuse right [B] isosceles right

[C] acute scalene

[D] equilateral equiangular

40. 010102a
In right triangle ABC, $m\angle C = 3y - 10$, $m\angle B = y + 40$, and $m\angle A = 90$. What type of right triangle is triangle ABC?

[A] scalene [B] obtuse

[C] isosceles [D] equilateral

41. 010722a
If the measures of the angles of a triangle are represented by $2x$, $3x - 15$, and $7x + 15$, the triangle is

[A] a right triangle

[B] an equiangular triangle

[C] an acute triangle

[D] an isosceles triangle

42. 010810a
If the measures, in degrees, of the three angles of a triangle are x, $x + 10$, and $2x - 6$, the triangle must be

[A] equilateral [B] isosceles

[C] right [D] scalene

43. 010223a, P.I. G.G.30
Vertex angle A of isosceles triangle ABC measures 20° more than three times $m\angle B$. Find $m\angle C$.

44. 060107a, P.I. G.G.30
In isosceles triangle DOG, the measure of the vertex angle is three times the measure of one of the base angles. Which statement about ΔDOG is true?

[A] ΔDOG is an obtuse triangle.

[B] ΔDOG is a right triangle.

[C] ΔDOG is a scalene triangle.

[D] ΔDOG is an acute triangle.

45.

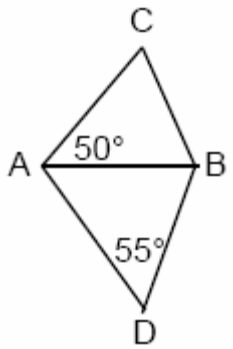

069930a, P.I. G.G.31
In the accompanying diagram, ΔABC and ΔABD are isosceles triangles with $m\angle CAB = 50$ and $m\angle BDA = 55$. If $AB=AC$ and $AB=BD$, what is $m\angle CBD$?

46.

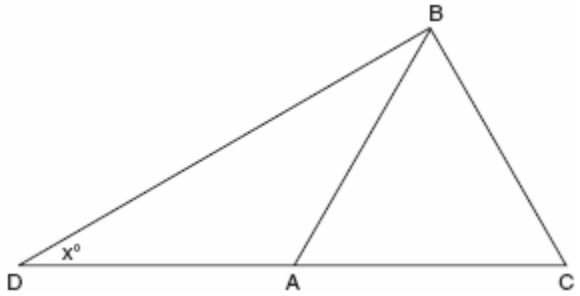

080221a, P.I. G.G.31
In the accompanying diagram of ΔBCD, ΔABC is an equilateral triangle and $AD = AB$. What is the value of x, in degrees?

47.

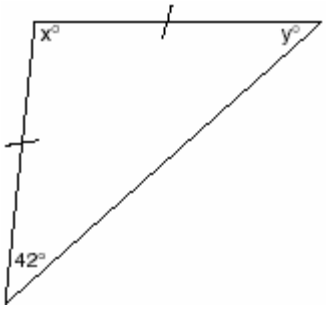

060510a, P.I. G.G.31
Tina wants to sew a piece of fabric into a scarf in the shape of an isosceles triangle, as shown in the accompanying diagram.

What are the values of x and y?

[A] $x = 69$ and $y = 69$

[B] $x = 42$ and $y = 96$

[C] $x = 90$ and $y = 48$

[D] $x = 96$ and $y = 42$

48.

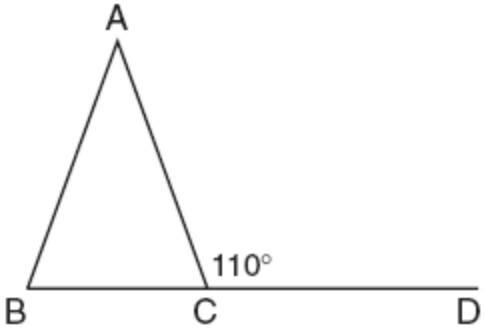

080734a, P.I. G.G.31
In the accompanying diagram of isosceles triangle ABC, $\overline{AB} \cong \overline{AC}$, and exterior angle $ACD = 110°$. What is $m\angle BAC$?

49.

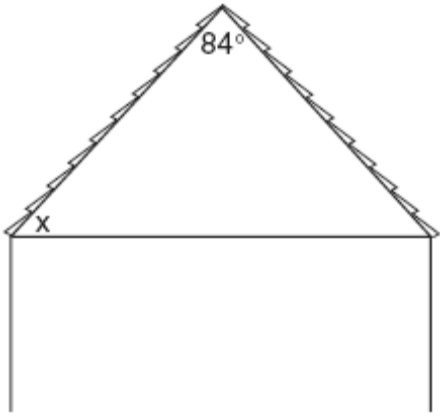

060615a, P.I. G.G.31
The accompanying diagram shows the roof of a house that is in the shape of an isosceles triangle. The vertex angle formed at the peak of the roof is 84°.

What is the measure of x?

[A] 84° [B] 138° [C] 48° [D] 96°

50. 010613a, P.I. G.G.31

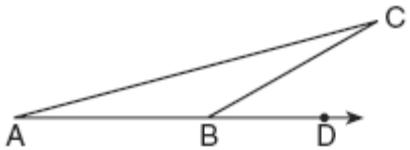

In the accompanying diagram of ΔABC, $\overline{AB}$ is extended through D, $m\angle CBD = 30$, and $\overline{AB} \cong \overline{BC}$.

What is the measure of $\angle A$?

[A] 30° [B] 150° [C] 75° [D] 15°

51. 080433a, P.I. G.G.31
Dylan says that all isosceles triangles are acute triangles. Mary Lou wants to prove that Dylan is *not* correct. Sketch an isosceles triangle that Mary Lou could use to show that Dylan's statement is not true. In your sketch, state the measure of *each* angle of the isosceles triangle.

52. 060027a, P.I. G.G.31
Hersch says if a triangle is an obtuse triangle, then it cannot also be an isosceles triangle. Using a diagram, show that Hersch is incorrect, and indicate the measures of all the angles and sides to justify your answer.

PYTHAGORAS

53. 060009a, P.I. G.G.48
The set of integers {3,4,5} is a Pythagorean triple. Another such set is

[A] {8,15,17} [B] {6,8,12}
[C] {6,7,8} [D] {6,12,13}

54. 010827a, P.I. G.G.48
Which set of numbers could be the lengths of the sides of a right triangle?

[A] {10,24,26} [B] {4,7,8}
[C] {12,16,30} [D] {3,4,6}

55. 010615a, P.I. G.G.48
A builder is building a rectangular deck with dimensions of 16 feet by 30 feet. To ensure that the sides form 90° angles, what should each diagonal measure?

[A] 30 ft [B] 46 ft [C] 34 ft [D] 16 ft

56. 010202a, P.I. A.A.45
If the length of the legs of a right triangle are 5 and 7, what is the length of the hypotenuse?

[A] $2\sqrt{3}$ [B] $2\sqrt{6}$
[C] $\sqrt{2}$ [D] $\sqrt{74}$

57. 060710a, P.I. A.A.45
If the length of a rectangular television screen is 20 inches and its height is 15 inches, what is the length of its diagonal, in inches?

[A] 13.2 [B] 5 [C] 25 [D] 35

58. 010736a, P.I. G.G.48
The perimeter of a square is 56. Express the length of a diagonal of the square in simplest radical form.

59. 010508a, P.I. A.A.45

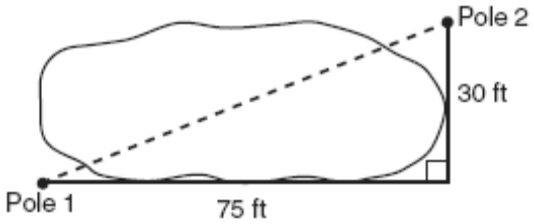

The NuFone Communications Company must run a telephone line between two poles at opposite ends of a lake, as shown in the accompanying diagram. The length and width of the lake are 75 feet and 30 feet, respectively.

What is the distance between the two poles, to the *nearest foot*?

[A] 69 [B] 105 [C] 81 [D] 45

60. 010023a, P.I. A.A.45

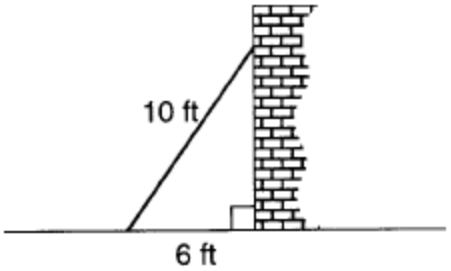

A wall is supported by a brace 10 feet long, as shown in the diagram below. If one end of the brace is placed 6 feet from the base of the wall, how many feet up the wall does the brace reach?

61. 080531a, P.I. A.A.45

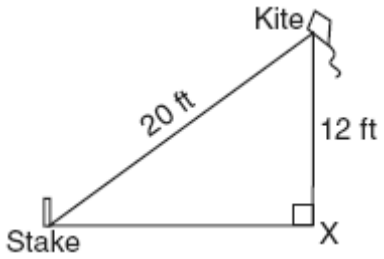

The accompanying diagram shows a kite that has been secured to a stake in the ground with a 20-foot string. The kite is located 12 feet from the ground, directly over point *X*. What is the distance, in feet, between the stake and point *X*?

62. 080122a, P.I. A.A.45
How many feet from the base of a house must a 39-foot ladder be placed so that the top of the ladder will reach a point on the house 36 feet from the ground?

63. 060115a, P.I. A.A.45
A woman has a ladder that is 13 feet long. If she sets the base of the ladder on level ground 5 feet from the side of a house, how many feet above the ground will the top of the ladder be when it rests against the house?

[A] 8 [B] 9 [C] 12 [D] 11

64. 080707a, P.I. A.A.45
A cable 20 feet long connects the top of a flagpole to a point on the ground that is 16 feet from the base of the pole. How tall is the flagpole?

[A] 12 ft [B] 26 ft [C] 8 ft [D] 10 ft

65. 080633a, P.I. A.A.45

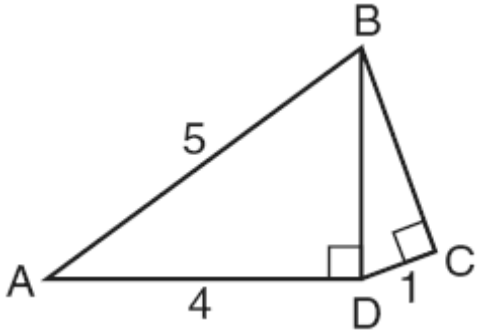

In the accompanying diagram of right triangles *ABD* and *DBC*, $AB = 5$, $AD = 4$, and $CD = 1$. Find the length of $\overline{BC}$, to the *nearest tenth*.

66. 060230a, P.I. G.G.48

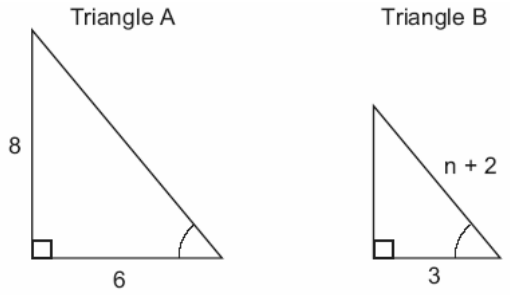

In the accompanying diagram, triangle *A* is similar to triangle *B*. Find the value of *n*.

67. 060334a, G.G.48

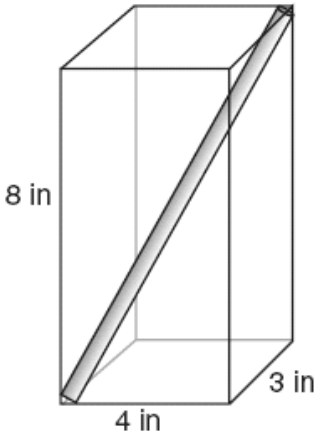

A straw is placed into a rectangular box that is 3 inches by 4 inches by 8 inches, as shown in the accompanying diagram. If the straw fits exactly into the box diagonally from the bottom left front corner to the top right back corner, how long is the straw, to the *nearest tenth of an inch*?

DISTANCE

68. 010524a, P.I. G.G.67
The coordinates of point *R* are (-3,2) and the coordinates of point *T* are (4,1). What is the length of $\overline{RT}$?

[A] $2\sqrt{2}$ [B] $\sqrt{10}$

[C] $4\sqrt{3}$ [D] $5\sqrt{2}$

69. 080726a, P.I. G.G.67
What is the length of the line segment that joins the points whose coordinates are $(4,7)$ and $(-3,5)$?

[A] $\sqrt{193}$ [B] $\sqrt{53}$

[C] $\sqrt{5}$ [D] $3\sqrt{6}$

70. 080030a
Katrina hikes 5 miles north, 7 miles east, and then 3 miles north again. To the *nearest tenth of a mile*, how far, in a straight line, is Katrina from her starting point?

71.

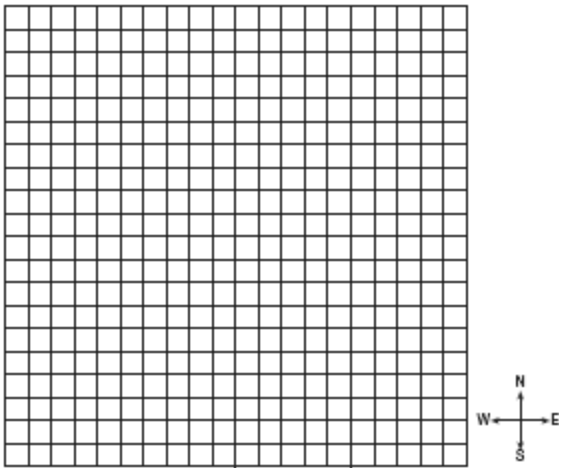

060330a
To get from his high school to his home, Jamal travels 5.0 miles east and then 4.0 miles north. When Sheila goes to her home from the same high school, she travels 8.0 miles east and 2.0 miles south. What is the measure of the shortest distance, to the *nearest tenth of a mile*, between Jamal's home and Sheila's home? [The use of the accompanying grid is optional.]

72.

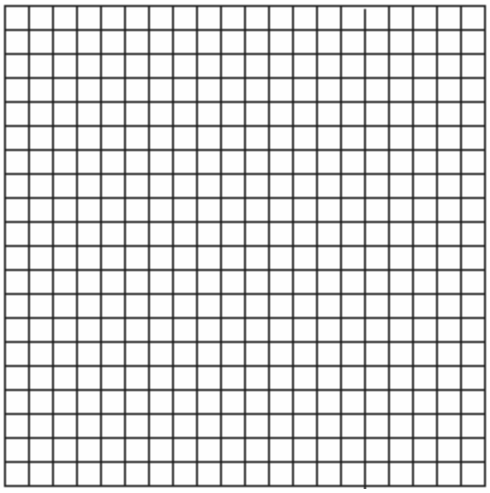

060633a
Two hikers started at the same location. One traveled 2 miles east and then 1 mile north. The other traveled 1 mile west and then 3 miles south. At the end of their hikes, how many miles apart are the two hikers? [The use of the accompanying grid is optional.]

73.

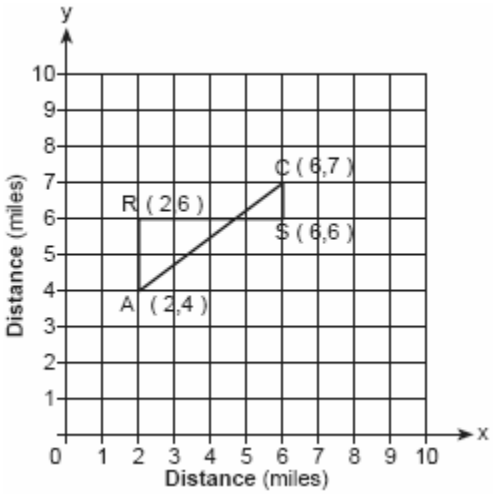

010226a, P.I. G.G.67
Jerry and Jean Jogger start at the same time from point A shown on the accompanying set of axes. Jerry jogs at a rate of 5 miles per hour traveling from point A to point R to point S and then to point C. Jean jogs directly from point A to point C on $\overline{AC}$ at the rate of 3 miles per hour. Which jogger reaches point C first? Explain or show your reasoning.

74.

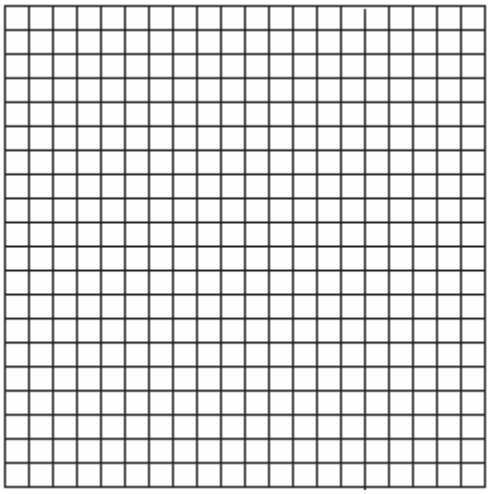

080235a, P.I. G.G.68
Determine the distance between point $A(-1,-3)$ and point $B(5,5)$. Write an equation of the perpendicular bisector of $\overline{AB}$. [The use of the accompanying grid is optional.]

PERIMETER AND AREA OF TRIANGLES

75. 060611a, P.I. A.G.1
The second side of a triangle is two more than the first side, and the third side is three less than the first side. Which expression represents the perimeter of the triangle?

[A] $x+5$ [B] x^2-x-6
[C] $3x-1$ [D] $2x-1$

76. 060713a, P.I. A.G.1
If the base of a triangle is represented by $x+4$ and the height is represented by $2x$, which expression represents the area of the triangle?

[A] $(x+4)(2x)$ [B] $\frac{1}{2}((x+4)+(2x))$
[C] $\frac{1}{2}(x+4)(2x)$ [D] $(x+4)+(2x)$

77.

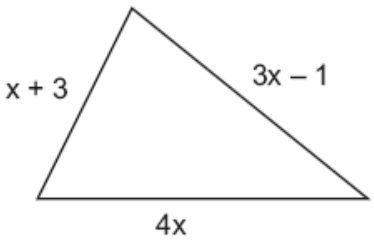

060227a, P.I. G.G.33
The plot of land illustrated in the accompanying diagram has a perimeter of 34 yards. Find the length, in yards, of *each* side of the figure. Could these measures actually represent the measures of the sides of a triangle? Explain your answer.

78. 089920a, P.I. A.G.1
What is the perimeter of an equilateral triangle whose height is $2\sqrt{3}$?

[A] $6\sqrt{3}$ [B] $12\sqrt{3}$ [C] 6 [D] 12

79. 060733a
The perimeter of an isosceles triangle is 71 centimeters. The measure of one of the sides is 22 centimeters. What are all the possible measures of the other two sides?

80.

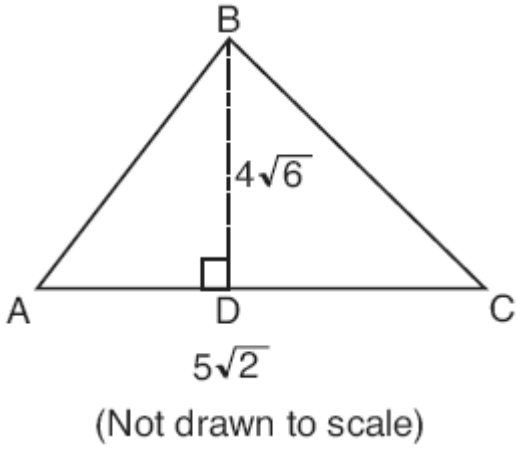

010833a, P.I. A.G.1
In the accompanying diagram of ΔABC, altitude $BD = 4\sqrt{6}$ and $AC = 5\sqrt{2}$. Find the area of the triangle to the *nearest tenth of a square unit.*

81. 010517a, P.I. A.A.23
Sean knows the length of the base, *b*, and the area, *A*, of a triangular window in his bedroom. Which formula could he use to find the height, *h*, of this window?

[A] $h = 2A - b$ [B] $h = (2A)(b)$

[C] $h = \frac{A}{2b}$ [D] $h = \frac{2A}{b}$

82. 010521a, P.I. G.G.42
If the midpoints of the sides of a triangle are connected, the area of the triangle formed is what part of the area of the original triangle?

[A] $\frac{1}{3}$ [B] $\frac{3}{8}$ [C] $\frac{1}{4}$ [D] $\frac{1}{2}$

83. 010335a, P.I. A.G.1

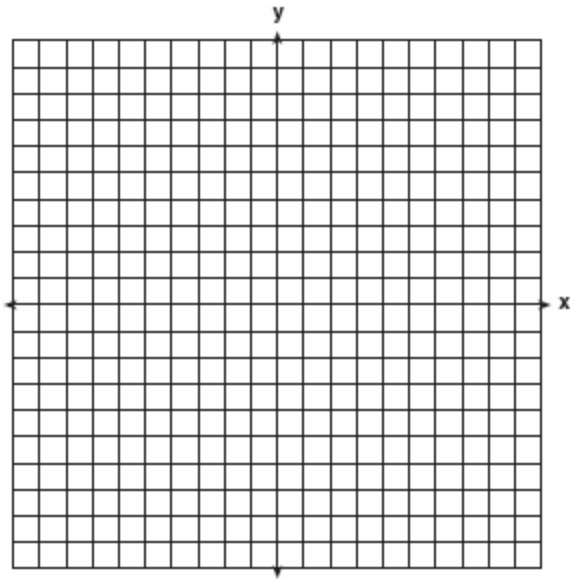

On the accompanying set of axes, graph and label the following lines:

$$y = 5$$
$$x = -4$$
$$y = \frac{5}{4}x + 5$$

Calculate the area, in square units, of the triangle formed by the three points of intersection.

84.

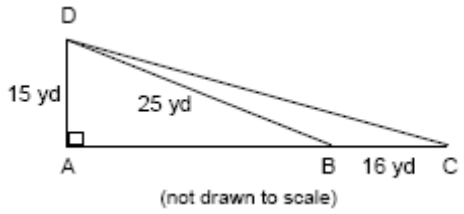

089934a, P.I. A.G.1
Mr. Gonzalez owns a triangular plot of land *BCD* with *DB* = 25 yards and *BC* = 16 yards. He wishes to purchase the adjacent plot of land in the shape of right triangle *ABD*, as shown in the accompanying diagram, with *AD* = 15 yards. If the purchase is made, what will be the total number of square yards in the area of his plot of land, ΔACD?

85.

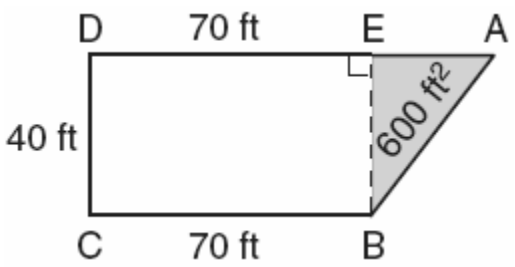

060134a, P.I. A.G.1
The plan of a parcel of land is represented by trapezoid *ABCD* in the accompanying diagram. If the area of ΔABE is 600 square feet, find the minimum number of feet of fence needed to completely enclose the entire parcel of land, *ABCD*.

TRIANGLE INEQUALITIES

86. 080214a, P.I. G.G.33
If the lengths of two sides of a triangle are 4 and 10, what could be the length of the third side?

[A] 6 [B] 8 [C] 16 [D] 14

87. 080018a, P.I. G.G.33
If two sides of a triangle are 1 and 3, the third side may be

[A] 4 [B] 3 [C] 2 [D] 5

88. 080520a, P.I. G.G.33
Sara is building a triangular pen for her pet rabbit. If two of the sides measure 8 feet and 15 feet, the length of the third side could be

[A] 23 ft [B] 13 ft [C] 3 ft [D] 7 ft

89. 069905a, P.I. G.G.33
The direct distance between city *A* and city *B* is 200 miles. The direct distance between city *B* and city *C* is 300 miles. Which could be the direct distance between city *C* and city *A*?

[A] 650 miles [B] 50 miles

[C] 550 miles [D] 350 miles

90. 080425a, P.I. G.G.33
Which set can *not* represent the lengths of the sides of a triangle?

[A] {5,5,11} [B] {7,7,12}

[C] {8,8,8} [D] {4,5,6}

91. 060515a, P.I. G.G.33
Which set could *not* represent the lengths of the sides of a triangle?

[A] {2,5,9} [B] {5,10,12}

[C] {7,9,11} [D] {3,4,5}

92.

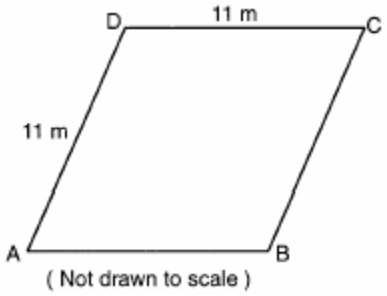

010010a, P.I. G.G.33
A plot of land is in the shape of rhombus *ABCD* as shown below.

Which can *not* be the length of diagonal *AC*?

[A] 24 m [B] 11 m [C] 18 m [D] 4 m

93. 010534a, P.I. G.G.33
José wants to build a triangular pen for his pet rabbit. He has three lengths of boards already cut that measure 7 feet, 8 feet, and 16 feet. Explain why José cannot construct a pen in the shape of a triangle with sides of 7 feet, 8 feet, and 16 feet.

BASIC TRIGONOMETRIC RATIOS

94.

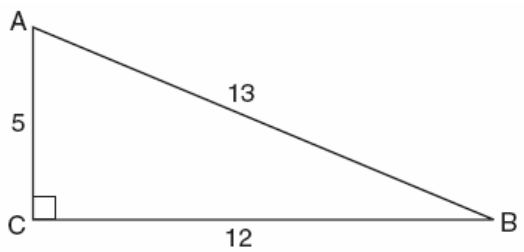

080414a, P.I. A.A.42
Which ratio represents $\cos A$ in the accompanying diagram of ΔABC?

[A] $\frac{5}{13}$ [B] $\frac{13}{5}$ [C] $\frac{12}{13}$ [D] $\frac{12}{5}$

95.

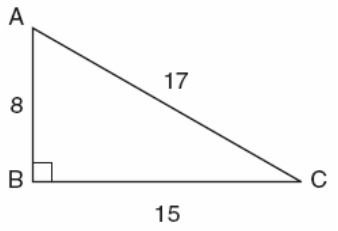

010316a, P.I. A.A.42
In the accompanying diagram of right triangle ABC, $AB = 8$, $BC = 15$, $AC = 17$, and $m\angle ABC = 90$.

What is $\tan\angle C$?

[A] $\frac{15}{17}$ [B] $\frac{8}{15}$ [C] $\frac{8}{17}$ [D] $\frac{17}{15}$

96. 060419a, P.I. A.A.44
The angle of elevation from a point 25 feet from the base of a tree on level ground to the top of the tree is 30°. Which equation can be used to find the height of the tree?

[A] $\tan 30° = \frac{x}{25}$ [B] $\sin 30° = \frac{x}{25}$

[C] $30^2 + 25^2 = x^2$ [D] $\cos 30° = \frac{x}{25}$

97.

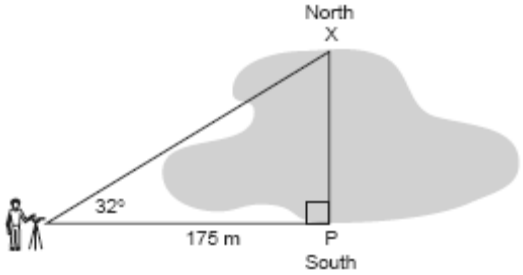

060030a, P.I. A.A.44
A surveyor needs to determine the distance across the pond shown in the accompanying diagram. She determines that the distance from her position to point *P* on the south shore of the pond is 175 meters and the angle from her position to point *X* on the north shore is 32°. Determine the distance, *PX*, across the pond, rounded to the *nearest meter*.

98.

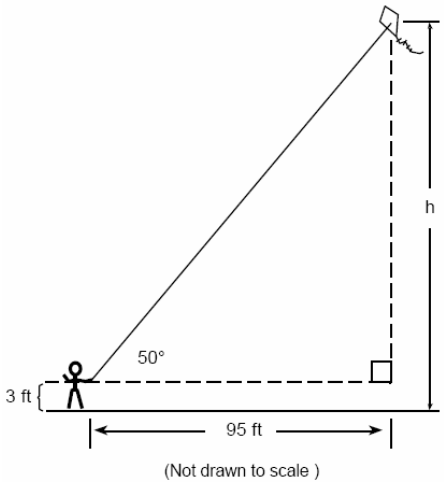

069934a, P.I. A.A.44
Joe is holding his kite string 3 feet above the ground, as shown in the accompanying diagram. The distance between his hand and a point directly under the kite is 95 feet. If the angle of elevation to the kite is 50°, find the height, *h*, of his kite, to the *nearest foot*.

99.

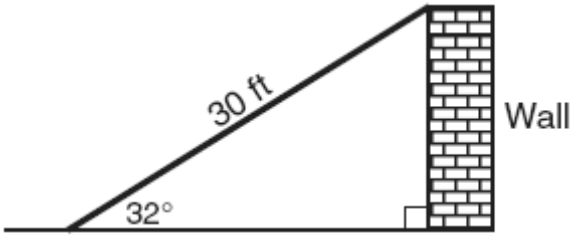

080724a, P.I. A.A.44
The accompanying diagram shows a ramp 30 feet long leaning against a wall at a construction site.

If the ramp forms an angle of 32° with the ground, how high above the ground, to the *nearest tenth*, is the top of the ramp?

[A] 18.7 ft [B] 15.9 ft

[C] 56.6 ft [D] 25.4 ft

100.

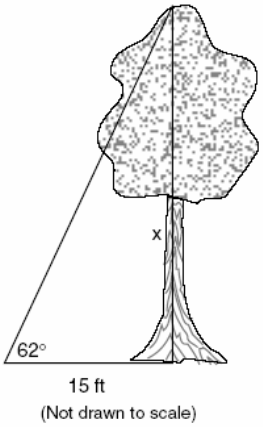

010135a, P.I. A.A.44
Find, to the *nearest tenth of a foot*, the height of the tree represented in the accompanying diagram.

101.

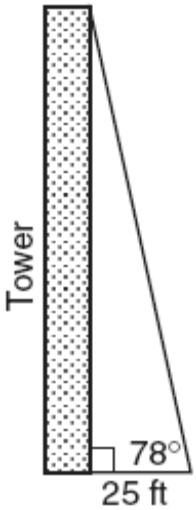

010735a, P.I. A.A.44
From a point on level ground 25 feet from the base of a tower, the angle of elevation to the top of the tower is 78°, as shown in the accompanying diagram. Find the height of the tower, to the *nearest tenth of a foot*.

102.

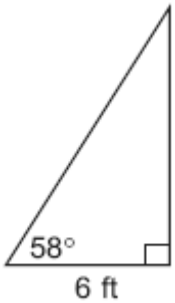

010531a, P.I. A.A.44
In the accompanying diagram, a ladder leaning against a building makes an angle of 58° with level ground. If the distance from the foot of the ladder to the building is 6 feet, find, to the *nearest foot*, how far up the building the ladder will reach.

103. 080536a, P.I. A.A.44
A tree casts a shadow that is 20 feet long. The angle of elevation from the end of the shadow to the top of the tree is 66°. Determine the height of the tree, to the *nearest foot.*

104. 010235a, P.I. A.A.44
Draw and label a diagram of the path of an airplane climbing at an angle of 11° with the ground. Find, to the *nearest foot*, the ground distance the airplane has traveled when it has attained an altitude of 400 feet.

105. 080033a, P.I. A.A.44
A 10-foot ladder is to be placed against the side of a building. The base of the ladder must be placed at an angle of 72° with the level ground for a secure footing. Find, to the *nearest inch*, how far the base of the ladder should be from the side of the building and how far up the side of the building the ladder will reach.

106.

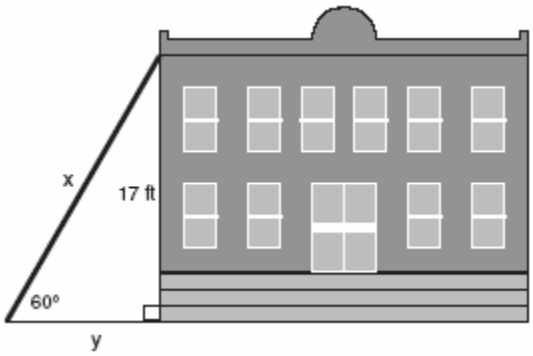

080231a, P.I. A.A.44
In the accompanying diagram, x represents the length of a ladder that is leaning against a wall of a building, and y represents the distance from the foot of the ladder to the base of the wall. The ladder makes a 60° angle with the ground and reaches a point on the wall 17 feet above the ground. Find the number of feet in x and y.

107.

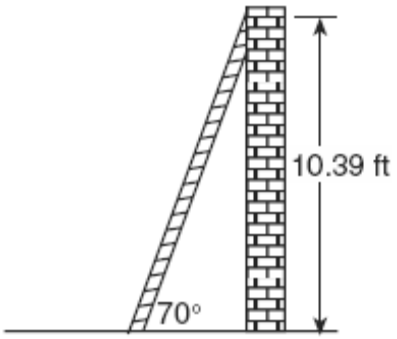

010638a, P.I. A.A.44
As shown in the accompanying diagram, a ladder is leaning against a vertical wall, making an angle of 70° with the ground and reaching a height of 10.39 feet on the wall. Find, to the *nearest foot*, the length of the ladder. Find, to the *nearest foot*, the distance from the base of the ladder to the wall.

108.

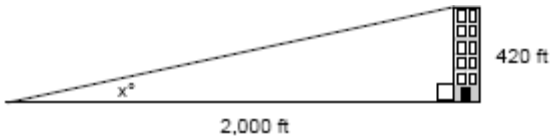

089927a, P.I. A.A.43
A person standing on level ground is 2,000 feet away from the foot of a 420-foot-tall building, as shown in the accompanying diagram. To the *nearest degree*, what is the value of x?

109.

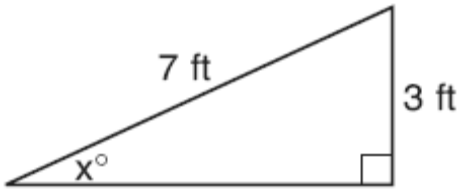

060735a, P.I. A.A.43
Ron and Francine are building a ramp for performing skateboard stunts, as shown in the accompanying diagram. The ramp is 7 feet long and 3 feet high. What is the measure of the angle, x, that the ramp makes with the ground, to the *nearest tenth of a degree*?

110.

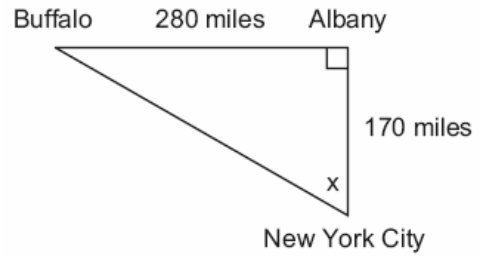

060231a, P.I. A.A.43, G.G.48
As seen in the accompanying diagram, a person can travel from New York City to Buffalo by going north 170 miles to Albany and then west 280 miles to Buffalo.

a If an engineer wants to design a highway to connect New York City directly to Buffalo, at what angle, *x*, would she need to build the highway? Find the angle to the *nearest degree*.
b To the *nearest mile*, how many miles would be saved by traveling directly from New York City to Buffalo rather than by traveling first to Albany and then to Buffalo?

111.

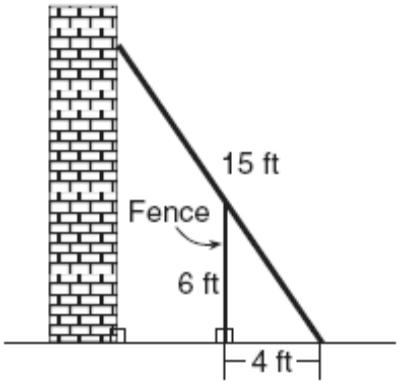

010438a, P.I. A.A.43
In the accompanying diagram, the base of a 15-foot ladder rests on the ground 4 feet from a 6-foot fence.

a If the ladder touches the top of the fence and the side of a building, what angle, to the *nearest degree*, does the ladder make with the ground?
b Using the angle found in part *a*, determine how far the top of the ladder reaches up the side of the building, to the *nearest foot*.

112.

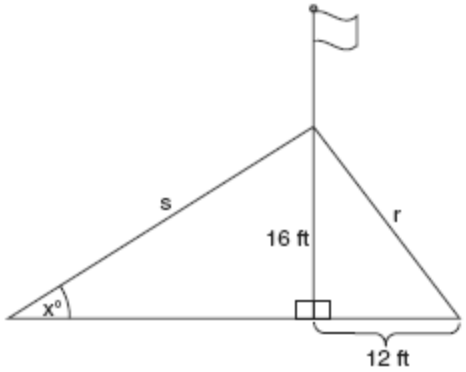

060539a, P.I. A.A.43
The accompanying diagram shows a flagpole that stands on level ground. Two cables, *r* and *s*, are attached to the pole at a point 16 feet above the ground. The combined length of the two cables is 50 feet. If cable *r* is attached to the ground 12 feet from the base of the pole, what is the measure of the angle, *x*, to the *nearest degree*, that cable *s* makes with the ground?

113. 080133a, P.I. A.A.44
A ship on the ocean surface detects a sunken ship on the ocean floor at an angle of depression of 50°. The distance between the ship on the surface and the sunken ship on the ocean floor is 200 meters. If the ocean floor is level in this area, how far above the ocean floor, to the *nearest meter*, is the ship on the surface?

114. 060639a, P.I. A.A.44
A person measures the angle of depression from the top of a wall to a point on the ground. The point is located on level ground 62 feet from the base of the wall and the angle of depression is 52°. How high is the wall, to the *nearest tenth of a foot*?

115.

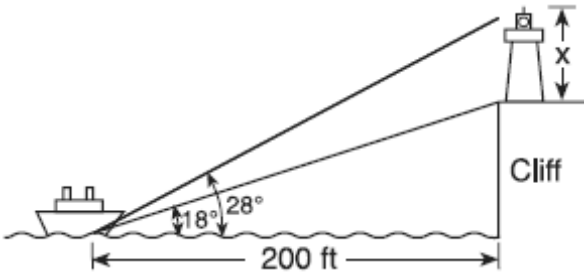

010838a, P.I. A.A.44
A lighthouse is built on the edge of a cliff near the ocean, as shown in the accompanying diagram. From a boat located 200 feet from the base of the cliff, the angle of elevation to the top of the cliff is 18° and the angle of elevation to the top of the lighthouse is 28°. What is the height of the lighthouse, *x*, to the *nearest tenth of a foot*?

OTHER POLYGONS

INTERIOR AND EXTERIOR ANGLES OF OTHER POLYGONS

116. 080428a, P.I. G.G.36
What is the sum, in degrees, of the measures of the interior angles of a stop sign, which is in the shape of an octagon?

[A] 1,440 [B] 360
[C] 1,080 [D] 1,880

117. 080109a, P.I. G.G.36
The sum of the measures of the interior angles of an octagon is

[A] 1,080° [B] 540°
[C] 360° [D] 180°

118. 010514a, P.I. G.G.36
What is the sum, in degrees, of the measures of the interior angles of a pentagon?

[A] 180 [B] 540 [C] 360 [D] 900

119.

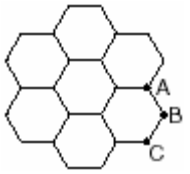

060516a, P.I. G.G.37
The accompanying figure represents a section of bathroom floor tiles shaped like regular hexagons.

What is the measure of angle *ABC*?

[A] 150° [B] 90°
[C] 60° [D] 120°

120. 060213a, P.I. G.G.37
What is the measure, in degrees, of each exterior angle of a regular hexagon?

[A] 45 [B] 120 [C] 135 [D] 60

121.

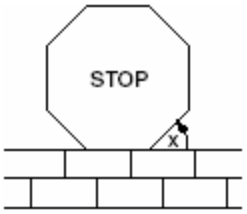

080507a, P.I. G.G.37
A stop sign in the shape of a regular octagon is resting on a brick wall, as shown in the accompanying diagram.

What is the measure of angle *x*?

[A] 45° [B] 120° [C] 135° [D] 60°

122.

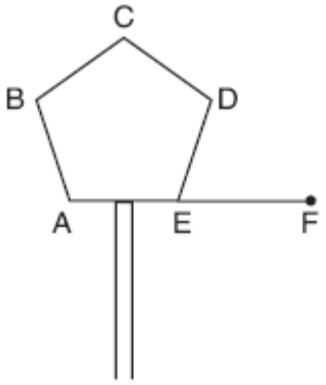

060718a, P.I. G.G.37
One piece of the birdhouse that Natalie is building is shaped like a regular pentagon, as shown in the accompanying diagram.

If side *AE* is extended to point *F*, what is the measure of exterior angle *DEF*?

[A] 36° [B] 72° [C] 144° [D] 108°

123. 060423a, P.I. G.G.37
Melissa is walking around the outside of a building that is in the shape of a regular polygon. She determines that the measure of one exterior angle of the building is 60°. How many sides does the building have?

[A] 12 [B] 6 [C] 9 [D] 3

SPECIAL QUADRILATERALS

124. 010404a
Which statement about quadrilaterals is true?

[A] All quadrilaterals have four right angles.

[B] All quadrilaterals have four sides.

[C] All quadrilaterals are parallelograms.

[D] All quadrilaterals have equal sides.

125. 060526a, P.I. G.G.39
Which quadrilateral must have diagonals that are congruent and perpendicular?

[A] rhombus [B] square

[C] trapezoid [D] parallelogram

126. 060106a, P.I. G.G.38
Which statement is *not* always true about a parallelogram?

[A] The opposite angles are congruent.

[B] The opposite sides are parallel.

[C] The diagonals are congruent.

[D] The opposite sides are congruent.

127. 010721a, P.I. G.G.39
A set of five quadrilaterals consists of a square, a rhombus, a rectangle, an isosceles trapezoid, and a parallelogram. Lu selects one of these figures at random. What is the probability that both pairs of the figure's opposite sides are parallel?

[A] $\frac{4}{5}$ [B] $\frac{2}{5}$ [C] $\frac{3}{4}$ [D] 1

128. 080517a, P.I. G.G.39
In a certain quadrilateral, two opposite sides are parallel, and the other two opposite sides are *not* congruent. This quadrilateral could be a

[A] square [B] trapezoid

[C] parallelogram [D] rhombus

129. 010025a, P.I. G.G.39
Al says, "If *ABCD* is a parallelogram, then *ABCD* is a rectangle." Sketch a quadrilateral *ABCD* that shows that Al's statement is not always true. Your sketch must show the length of each side and the measure of each angle for the quadrilateral you draw.

130. 080735a, P.I. G.G.39
In rhombus *ABCD*, the measure, in inches, of $\overline{AB}$ is $3x+2$ and $\overline{BC}$ is $x+12$. Find the number of inches in the length of $\overline{DC}$.

131.

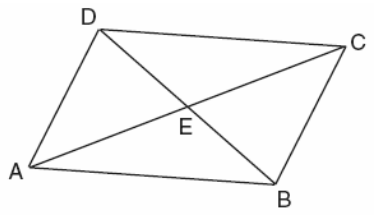

080202a, P.I. G.G.38
In the accompanying diagram of parallelogram $ABCD$, diagonals $\overline{AC}$ and $\overline{DB}$ intersect at E, $AE = 3x - 4$, and $EC = x + 12$.

What is the value of x?

[A] 40 [B] 16 [C] 20 [D] 8

132.

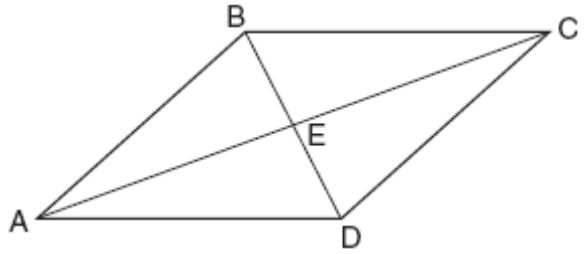

060626a, P.I. G.G.38
In the accompanying diagram of parallelogram $ABCD$, diagonals $\overline{AC}$ and $\overline{BD}$ intersect at E, $BE = \frac{2}{3}x$, and $ED = x - 10$.

What is the value of x?

[A] 6 [B] 30 [C] -6 [D] -30

133. 010533a, P.I. G.G.39
In rectangle $ABCD$, $AC = 3x + 15$ and $BD = 4x - 5$. Find the length of $\overline{AC}$.

134.

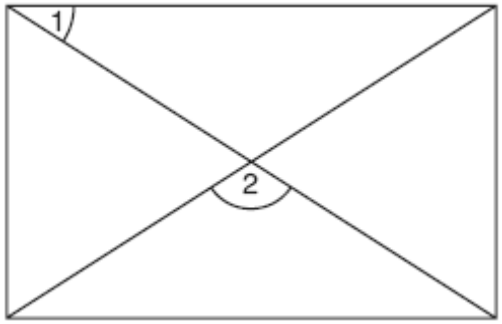

010835a, P.I. G.G.38
As shown in the accompanying diagram, a rectangular gate has two diagonal supports. If $m\angle 1 = 42$, what is $m\angle 2$?

135.

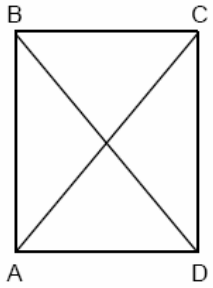

089909a, P.I. G.G.39
In the accompanying diagram of rectangle ABCD, $m\angle BAC = 3x + 4$ and $m\angle ACD = x + 28$.

What is $m\angle CAD$?

[A] 37 [B] 50 [C] 40 [D] 12

136.

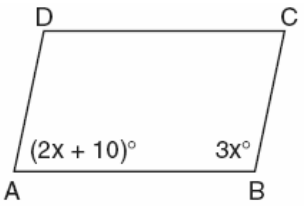

060126a, P.I. G.G.38
In the accompanying diagram of parallelogram $ABCD$, $m\angle A = (2x + 10)$ and $m\angle B = 3x$. Find the number of degrees in $m\angle B$.

137.

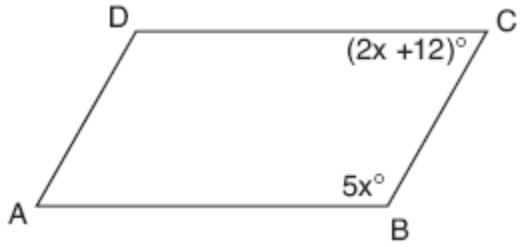

060736a, P.I. G.G.38
In the accompanying diagram of parallelogram $ABCD$, $m\angle B = 5x$ and $m\angle C = 2x + 12$. Find the number of degrees in $\angle D$.

138. 080618a, P.I. G.G.38
The measures of two consecutive angles of a parallelogram are in the ratio 5:4. What is the measure of an obtuse angle of the parallelogram?

[A] 80° [B] 160° [C] 100° [D] 20°

139.

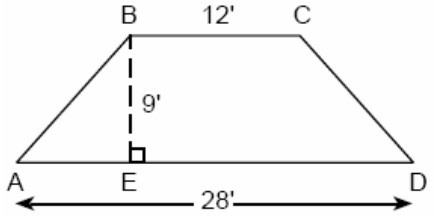

069933a, P.I. G.G.40
The cross section of an attic is in the shape of an isosceles trapezoid, as shown in the accompanying figure. If the height of the attic is 9 feet, BC = 12 feet, and AD = 28 feet, find the length of $\overline{AB}$ to the *nearest foot*.

PERIMETER AND AREA OF OTHER POLYGONS

140. 089905a, P.I. A.G.1
The Pentagon building in Washington, D.C., is shaped like a regular pentagon. If the length of one side of the Pentagon is represented by $n + 2$, its perimeter would be represented by

[A] $5n + 10$ [B] $5n + 2$
[C] $10n$ [D] $n + 10$

141.

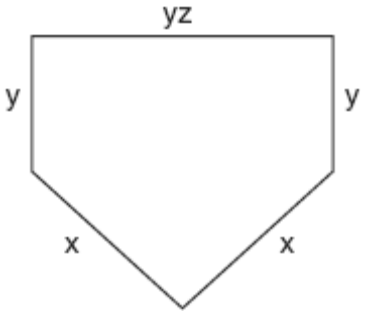

010603a, P.I. A.G.1
The lengths of the sides of home plate in a baseball field are represented by the expressions in the accompanying figure.

Which expression represents the perimeter of the figure?

[A] $2x + 3yz$ [B] $2x + 2y + yz$
[C] $x^2 + y^3z$ [D] $5xyz$

142. 080124a, P.I. A.G.1
An engineer measured the dimensions for a rectangular site by using a wooden pole of unknown length x. The length of the rectangular site is 2 pole measures increased by 3 feet, while the width is 1 pole measure decreased by 4 feet. Write an algebraic representation, in terms of x, for the perimeter of the site.

143. 060527a, P.I. A.G.1
The length of a side of a square window in Jessica's bedroom is represented by $2x - 1$. Which expression represents the area of the window?

[A] $4x^2 + 4x - 1$ [B] $4x^2 + 1$
[C] $4x^2 - 4x + 1$ [D] $2x^2 + 1$

144. 010212a, P.I. A.G.1
What is the area of a square whose perimeter is represented by $12x$?

[A] $6x\sqrt{2}$ [B] $144x^2$
[C] $12x^2$ [D] $9x^2$

145.

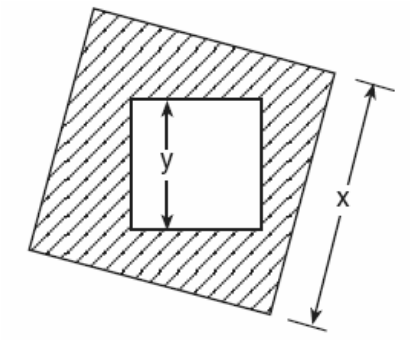

060302a, P.I. A.G.1
The accompanying diagram shows a square with side y inside a square with side x.

Which expression represents the area of the shaded region?

[A] x^2 [B] y^2

[C] $x^2 - y^2$ [D] $y^2 - x^2$

146.

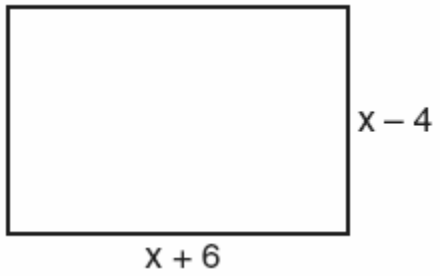

060437a, P.I. A.G.1
Express both the perimeter and the area of the rectangle shown in the accompanying diagram as polynomials in simplest form.

147.

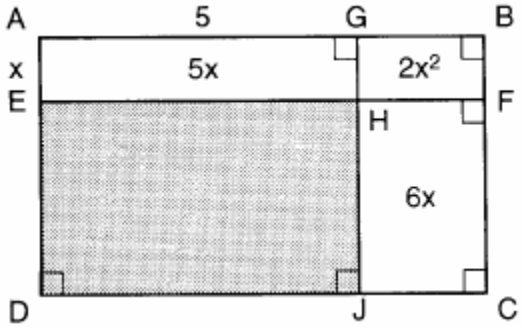

010028a, P.I. A.G.1
In the figure below, the large rectangle, $ABCD$, is divided into four smaller rectangles. The area of rectangle $AEHG = 5x$, the area of rectangle $GHFB = 2x^2$, the area of rectangle $HJCF = 6x$, segment $AG = 5$, and segment $AE = x$.

a Find the area of the shaded region.
b Write an expression for the area of the rectangle $ABCD$ in terms of x.

148. 080206a
If the area of a square garden is 48 square feet, what is the length, in feet, of one side of the garden?

[A] $16\sqrt{3}$ [B] $4\sqrt{6}$

[C] $4\sqrt{3}$ [D] $12\sqrt{2}$

149.

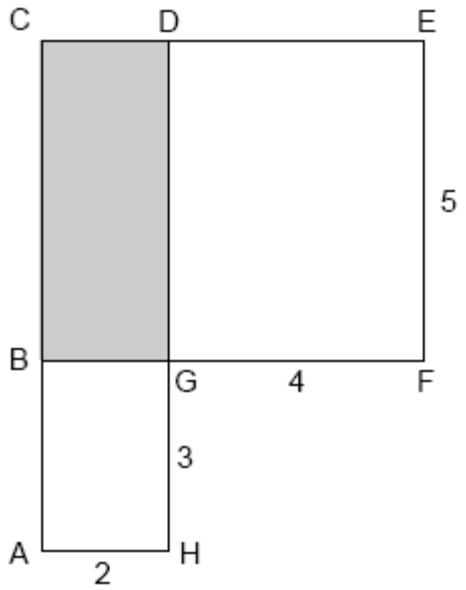

069916a, P.I. A.G.1
In the accompanying figure, *ACDH* and *BCEF* are rectangles, $AH = 2$, $GH = 3$, $GF = 4$, and $FE = 5$.

What is the area of *BCDG*?

[A] 6 [B] 20 [C] 10 [D] 8

150. 080031a, P.I. A.G.1
Mr. Santana wants to carpet exactly half of his rectangular living room. He knows that the perimeter of the room is 96 feet and that the length of the room is 6 feet longer than the width. How many square feet of carpeting does Mr. Santana need?

151. 080023a, P.I. A.G.1
Kerry is planning a rectangular garden that has dimensions of 4 feet by 6 feet. Kerry wants one-half of the garden to have roses, and she says that the rose plot will have dimensions of 2 feet by 3 feet. Is she correct? Explain.

152. 060631a, P.I. A.G.1
Determine the area, in square feet, of the *smallest* square that can contain a circle with a radius of 8 feet.

153.

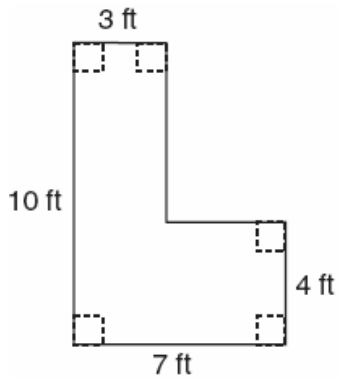

060132a, P.I. A.G.1
Keesha wants to tile the floor shown in the accompanying diagram. If each tile measures 1 foot by 1 foot and costs $2.99, what will be the total cost, including an 8% sales tax, for tiling the floor?

154.

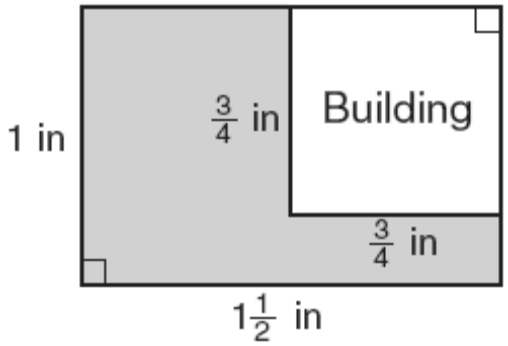

080738a, P.I. A.G.1
The accompanying diagram represents a scale drawing of the property where Brendan's business is located. He needs to purchase rock salt to melt the ice on the parking lot (shaded area) around his building. A bag of rock salt covers an area of 1,500 square feet. How many bags of rock salt does Brendan need to purchase to salt the entire parking lot?

Scale: $\frac{1}{4}$ in = 18 ft

155.

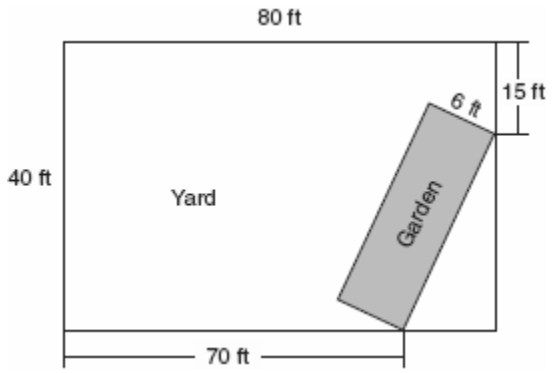

010330a, P.I. A.G.1
A rectangular garden is going to be planted in a person's rectangular backyard, as shown in the accompanying diagram. Some dimensions of the backyard and the width of the garden are given. Find the area of the garden to the *nearest square foot*.

156. 060536a, P.I. A.A.8
Mr. James wanted to plant a garden that would be in the shape of a rectangle. He was given 80 feet of fencing to enclose his garden. He wants the length to be 10 feet more than twice the width. What are the dimensions, in feet, for a rectangular garden that will use exactly 80 feet of fencing?

157.

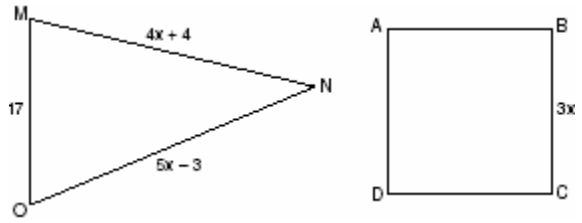

080537a
In the accompanying diagram, the perimeter of ΔMNO is equal to the perimeter of square ABCD. If the sides of the triangle are represented by $4x + 4$, $5x - 3$, and 17, and one side of the square is represented by $3x$, find the length of a side of the square.

158. 080639a
Manuel plans to install a fence around the perimeter of his yard. His yard is shaped like a square and has an area of 40,000 square feet. The company that he hires charges \$2.50 per foot for the fencing and \$50.00 for the installation fee. What will be the cost of the fence, in dollars?

159. 010608a, P.I. A.G.1
The equation $A = \frac{1}{2}(12)(3+7)$ is used to find the area of a trapezoid. Which calculation would *not* result in the correct area?

[A] $\frac{12}{2} \times \frac{10}{2}$ [B] $\frac{12(3+7)}{2}$

[C] $6(3+7)$ [D] $0.5(12)(10)$

CONICS

CIRCLE GRAPHS

160.

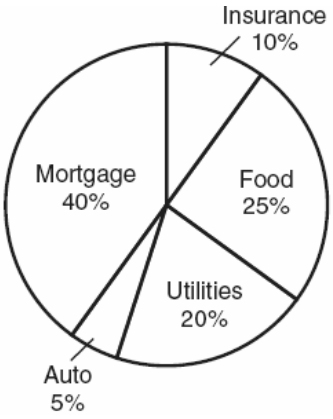

060422a, P.I. 7.S.6
The accompanying circle graph shows how the Marino family spends its income each month.

What is the measure, in degrees, of the central angle that represents the percentage of income spent on food?

[A] 360 [B] 50 [C] 90 [D] 25

161.

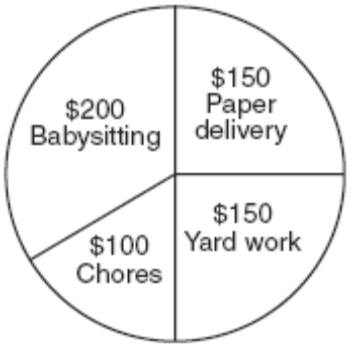

010611a, P.I. 7.S.6
The accompanying circle graph shows how Shannon earned $600 during her summer vacation.

What is the measure of the central angle of the section labeled "Chores"?

[A] 90° [B] 120° [C] 30° [D] 60°

162.

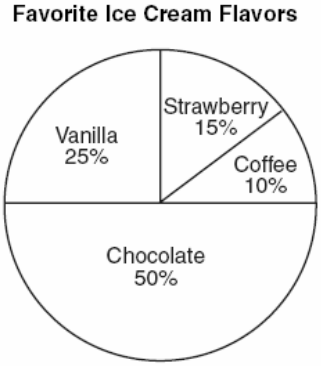

010325a, P.I. 7.S.6
Mr. Smith's class voted on their favorite ice cream flavors, and the results are shown in the accompanying diagram. If there are 20 students in Mr. Smith's class, how many students chose coffee ice cream as their favorite flavor?

163.

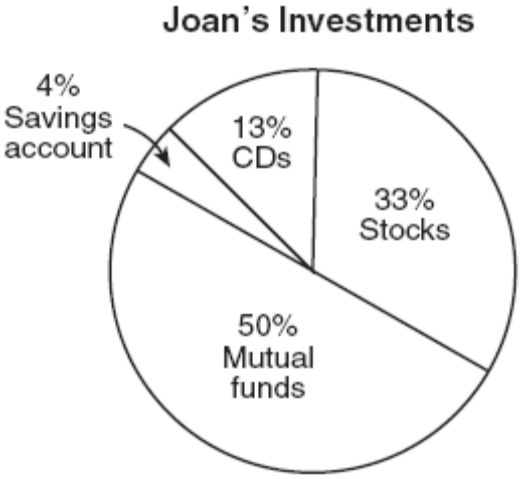

080702a, P.I. 7.S.6
The accompanying circle graph shows how Joan invested her money.

If she invested a total of $12,000, how much money did she invest in CDs?

[A] $92,308 [B] $9,230

[C] $1,560 [D] $15,600

164.

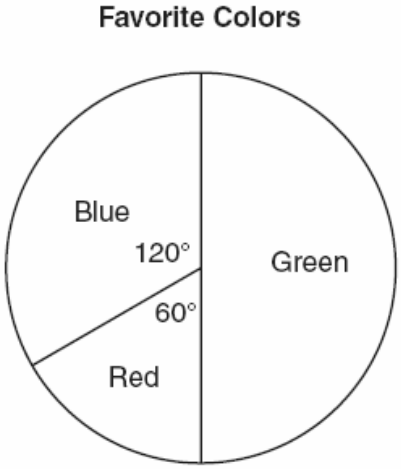

080435a, P.I. 7.S.6
The accompanying circle graph shows the favorite colors of the 300 students in the ninth grade. How many students chose red as their favorite color?

165.

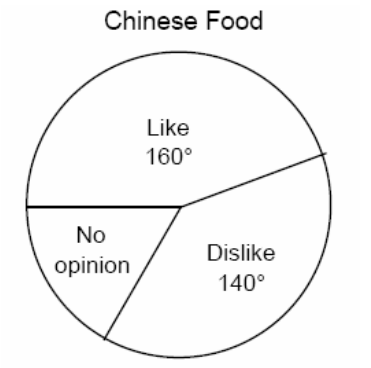

089924a, P.I. 7.S.6
In a recent poll, 600 people were asked whether they liked Chinese food. A circle graph was constructed to show the results. The central angles for two of the three sectors are shown in the accompanying diagram. How many people had no opinion?

166.

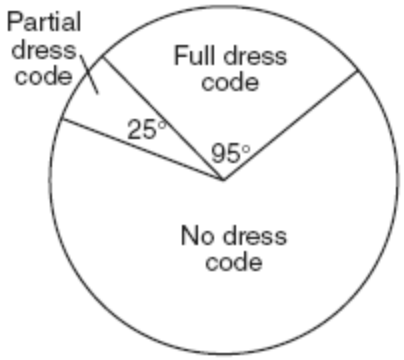

080534a, P.I. 7.S.6
Nine hundred students were asked whether they thought their school should have a dress code. A circle graph was constructed to show the results. The central angles for two of the three sectors are shown in the accompanying diagram. What is the number of students who felt that the school should have no dress code?

167.

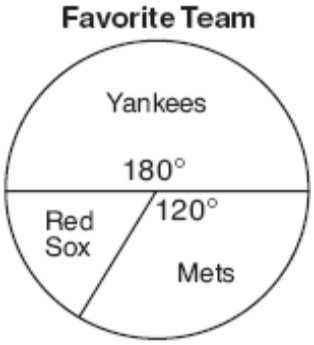

060715a, P.I. 7.S.6
In a recent poll in Syracuse, New York, 3,000 people were asked to pick their favorite baseball team. The accompanying circle graph shows the results of that poll.

How many of the people polled picked the Red Sox as their favorite team?

[A] 300 [B] 500 [C] 1,800 [D] 1,200

168.

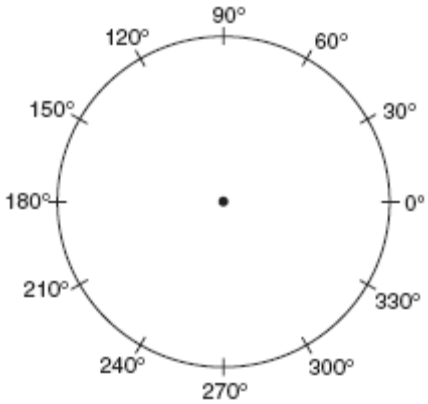

GRAPHING CIRCLES

060538a, P.I. 7.S.2
In a class of 24 students, 10 have brown hair, 8 have black hair, 4 have blond hair, and 2 have red hair. On the accompanying diagram, construct a circle graph to show the students' hair color.

169. 010208a
What is the greatest possible number of points of intersection of a triangle and a circle?

[A] 3 [B] 2 [C] 6 [D] 4

170.

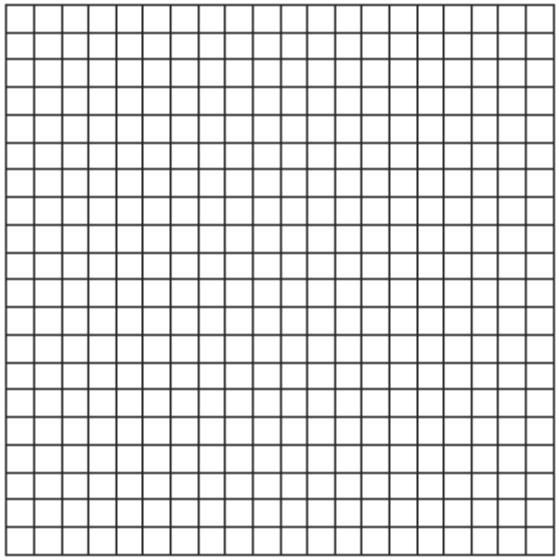

010633a
In a circle whose center is (2,3), one endpoint of a diameter is (-1,5). Find the coordinates of the other endpoint of that diameter. [The use of the accompanying grid is optional.]

171. 010426a
In the coordinate plane, the points (2,2) and (2,12) are the endpoints of a diameter of a circle. What is the length of the radius of the circle?

[A] 7 [B] 10 [C] 5 [D] 6

172.

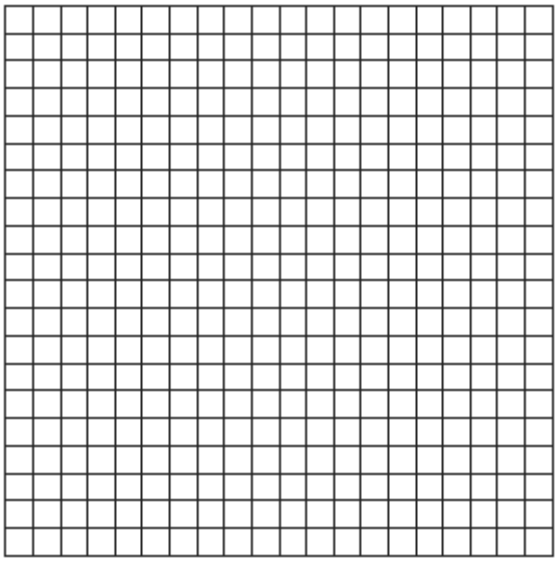

080230a
On the accompanying grid, graph a circle whose center is at (0,0) and whose radius is 5. Determine if the point (5,-2) lies on the circle.

CIRCUMFERENCE AND AREA

173. 080108a, P.I. A.G.1
What is the approximate circumference of a circle with radius 3?

[A] 28.27 [B] 7.07
[C] 9.42 [D] 18.85

174. 069914a, P.I. 7.G.1
What is the diameter of a circle whose circumference is 5?

[A] $\frac{2.5}{\pi}$ [B] $\frac{5}{\pi^2}$ [C] $\frac{2.5}{\pi^2}$ [D] $\frac{5}{\pi}$

175. 010437a, P.I. A.G.1
A wheel has a radius of 5 feet. What is the minimum number of *complete* revolutions that the wheel must make to roll at least 1,000 feet?

176. 080027a, P.I. A.G.1
To measure the length of a hiking trail, a worker uses a device with a 2-foot-diameter wheel that counts the number of revolutions the wheel makes. If the device reads 1,100.5 revolutions at the end of the trail, how many miles long is the trail, to the *nearest tenth of a mile*?

177. 010012a
If the circumference of a circle is 10π inches, what is the area, in square inches, of the circle?

[A] 100π [B] 50π
[C] 25π [D] 10π

178. 010831a
The circumference of a circle measures 22π units. Find the number of square units in the area of the circle. Express your answer in terms of π.

179. 010617a, P.I. A.G.1
A dog is tied with a rope to a stake in the ground. The length of the rope is 5 yards. What is the area, in square yards, in which the dog can roam?

[A] 25π [B] 10π [C] 20 [D] 25

180. 010717a, P.I. A.G.1
A circular garden has a diameter of 12 feet. How many bags of topsoil must Linda buy to cover the garden if one bag covers an area of 3 square feet?

[A] 38 [B] 40 [C] 13 [D] 151

181.

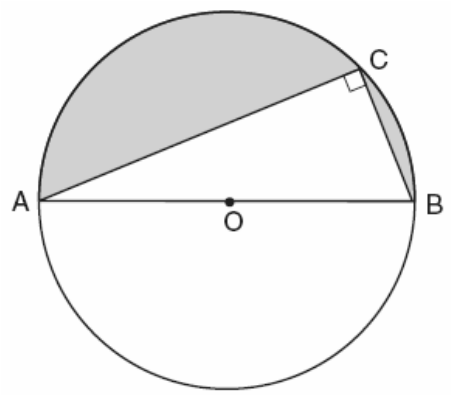

080438a
In the accompanying diagram, right triangle *ABC* is inscribed in circle *O*, diameter $AB = 26$, and $CB = 10$. Find, to the *nearest square unit*, the area of the shaded region.

182.

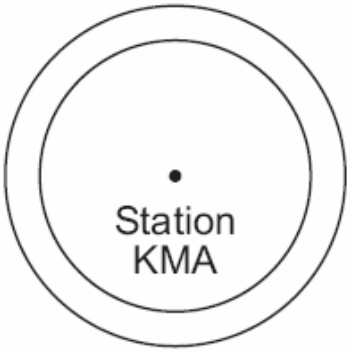

060228a, P.I. A.G.1
As shown in the accompanying diagram, radio station KMA is increasing its radio listening radius from 40 miles to 50 miles. How many additional square miles of listening area, to the *nearest tenth*, will the radio station gain?

183.

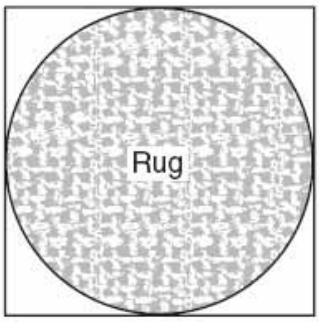

060129a, P.I. A.G.1
Virginia has a circular rug on her square living room floor, as represented in the accompanying diagram. If her entire living room floor measures 100 square feet, what is the area of the part of the floor covered by the rug?

184.

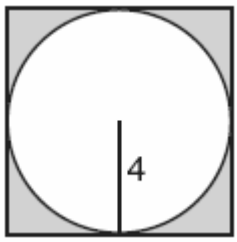

080105a, P.I. A.G.1
In the accompanying diagram, a circle with radius 4 is inscribed in a square.

What is the area of the shaded region?

[A] $64-16\pi$ [B] $16-16\pi$

[C] $64\pi-8\pi$ [D] $16-8\pi$

185.

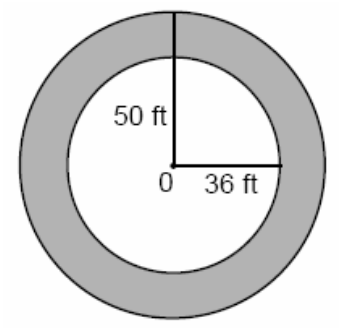

089932a, P.I. A.G.1
If asphalt pavement costs $0.78 per square foot, determine, to the *nearest cent*, the cost of paving the shaded circular road with center O , an outside radius of 50 feet, and an inner radius of 36 feet, as shown in the accompanying diagram.

186.

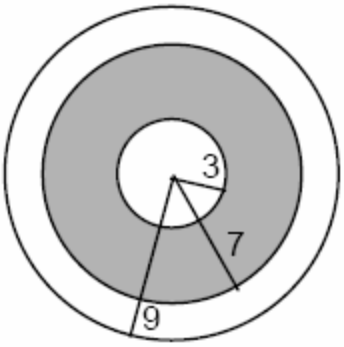

069931a, P.I. A.G.1
A target shown in the accompanying diagram consists of three circles with the same center. The radii of the circles have lengths of 3 inches, 7 inches, and 9 inches.

a What is the area of the shaded region to the *nearest tenth of a square inch*?
b To the *nearest percent*, what percent of the target is shaded?

187.

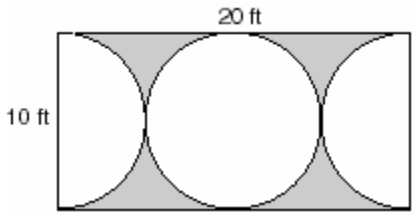

080539a, P.I. A.G.1
Mr. Petri has a rectangular plot of land with length = 20 feet and width = 10 feet. He wants to design a flower garden in the shape of a circle with two semicircles at each end of the center circle, as shown in the accompanying diagram. He will fill in the shaded area with wood chips. If one bag of wood chips covers 5 square feet, how many bags must he buy?

EQUATIONS OF CIRCLES

188. 010625a
Which point is on the circle whose equation is $x^2 + y^2 = 289$?

[A] (-12,12) [B] (-1,-16)
[C] (8,-15) [D] (7,-10)

189. 060008a
Which equation represents a circle whose center is (3, -2)?

[A] $(x+3)^2 + (y-2)^2 = 4$

[B] $(x-2)^2 + (y+3)^2 = 4$

[C] $(x-3)^2 + (y+2)^2 = 4$

[D] $(x+2)^2 + (y-3)^2 = 4$

190. 010133a, P.I. G.G.74
John uses the equation $x^2 + y^2 = 9$ to represent the shape of a garden on graph paper.

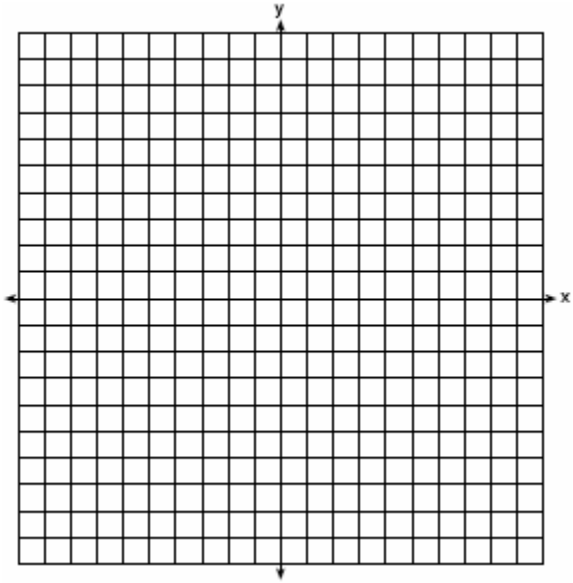

a Graph $x^2 + y^2 = 9$ on the accompanying grid.

b What is the area of the garden to the *nearest square unit*?

SOLIDS & SIMILARITY

CLASSIFYING SOLIDS

191. 080215a
Which piece of paper can be folded into a pyramid?

[A] 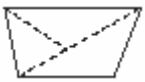
[B] 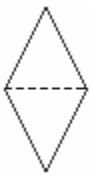
[C] 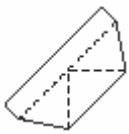
[D] 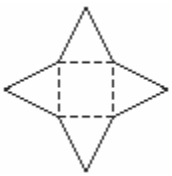

192.

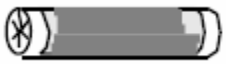

089901a
A roll of candy is shown in the accompanying diagram.

The shape of the candy is best described as a

[A] rectangular solid [B] cone

[C] cylinder [D] pyramid

193.

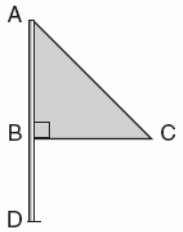

010417a
Triangle *ABC* represents a metal flag on pole *AD*, as shown in the accompanying diagram. On a windy day the triangle spins around the pole so fast that it looks like a three-dimensional shape.

Which shape would the spinning flag create?

[A] pyramid [B] cone

[C] sphere [D] right circular cylinder

VOLUME

194. 080403a
Which diagram represents the figure with the greatest volume?

[A]

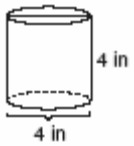

[B]

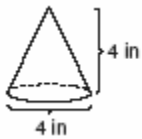

[C]

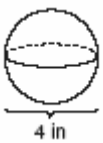

[D]

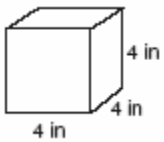

195.

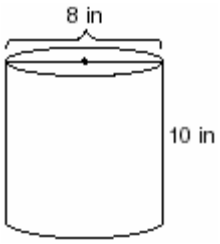

060530a, P.I. A.G.2
A storage container in the shape of a right circular cylinder is shown in the accompanying diagram.

What is the volume of this container, to the *nearest hundredth*?

[A] 251.33 in^3 [B] 502.65 in^3

[C] 56.55 in^3 [D] 125.66 in^3

196. 010802a, P.I. A.G.2
A block of wood is 5 inches long, 2 inches wide, and 3 inches high. What is the volume of this block of wood?

[A] 30 in^3 [B] 10 in^3

[C] 25 in^3 [D] 38 in^3

197. 010123a, P.I. A.G.2
A cardboard box has length $x-2$, width $x+1$, and height $2x$.
a Write an expression, in terms of *x*, to represent the volume of the box.
b If $x = 8$ centimeters, what is the number of cubic centimeters in the volume of the box?

198. 060103a
If the length of a rectangular prism is doubled, its width is tripled, and its height remains the same, what is the volume of the new rectangular prism?

[A] six times the original volume

[B] triple the original volume

[C] nine times the original volume

[D] double the original volume

199. 060427a
A box in the shape of a cube has a volume of 64 cubic inches. What is the length of a side of the box?

[A] 4 in [B] $21.\overline{3}$ in

[C] 8 in [D] 16 in

200. 080007a
The volume of a cube is 64 cubic inches. Its total surface area, in square inches, is

[A] 96 [B] 576 [C] 48 [D] 16

201. 010030a
The volume of a rectangular pool is 1,080 cubic meters. Its length, width, and depth are in the ratio 10:4:1. Find the number of meters in each of the three dimensions of the pool.

202. 010324a
A fish tank with a rectangular base has a volume of 3,360 cubic inches. The length and width of the tank are 14 inches and 12 inches, respectively. Find the height, in inches, of the tank.

203. 010711a
A planned building was going to be 100 feet long, 75 feet deep, and 30 feet high. The owner decides to increase the volume of the building by 10% without changing the dimensions of the depth and the height. What will be the new length of this building?

[A] 110 ft [B] 112 ft

[C] 108 ft [D] 106 ft

204. 069927a
The dimensions of a brick, in inches, are 2 by 4 by 8. How many such bricks are needed to have a total volume of exactly 1 cubic foot?

205. 060327a
Tina's preschool has a set of cardboard building blocks, each of which measures 9 inches by 9 inches by 4 inches. How many of these blocks will Tina need to build a wall 4 inches thick, 3 feet high, and 12 feet long?

206.

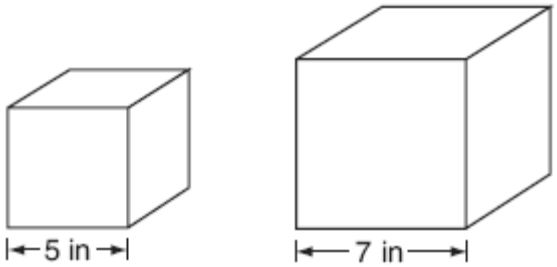

060737a
Tracey has two empty cube-shaped containers with sides of 5 inches and 7 inches, as shown in the accompanying diagram. She fills the smaller container completely with water and then pours all the water from the smaller container into the larger container. How deep, to the *nearest tenth of an inch*, will the water be in the larger container?

207.

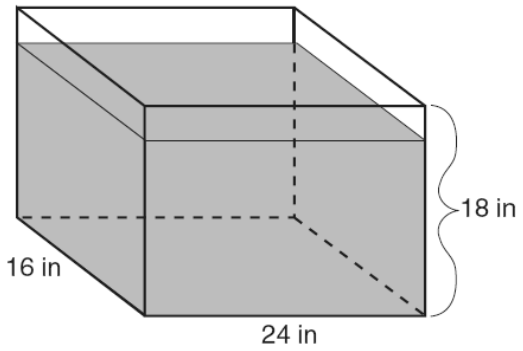

010537a
As shown in the accompanying diagram, the length, width, and height of Richard's fish tank are 24 inches, 16 inches, and 18 inches, respectively. Richard is filling his fish tank with water from a hose at the rate of 500 cubic inches per minute. How long will it take, to the *nearest minute*, to fill the tank to a depth of 15 inches?

(Not drawn to scale)

208.

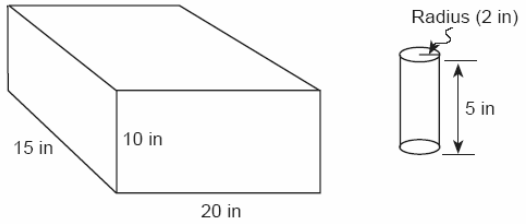

010227a, P.I. A.G.2
In the accompanying diagram, a rectangular container with the dimensions 10 inches by 15 inches by 20 inches is to be filled with water, using a cylindrical cup whose radius is 2 inches and whose height is 5 inches. What is the maximum number of full cups of water that can be placed into the container without the water overflowing the container?

209. 060028a, P.I. G.G.16
Tamika has a hard rubber ball whose circumference measures 13 inches. She wants to box it for a gift but can only find cube-shaped boxes of sides 3 inches, 4 inches, 5 inches, or 6 inches. What is the *smallest* box that the ball will fit into with the top on?

210. 060331a

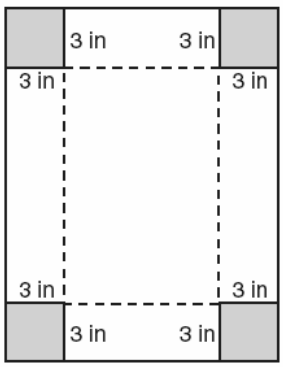

Deborah built a box by cutting 3-inch squares from the corners of a rectangular sheet of cardboard, as shown in the accompanying diagram, and then folding the sides up. The volume of the box is 150 cubic inches, and the longer side of the box is 5 inches more than the shorter side. Find the number of inches in the shorter side of the *original* sheet of cardboard.

SIMILARITY

211. 010410a, P.I. G.G.45

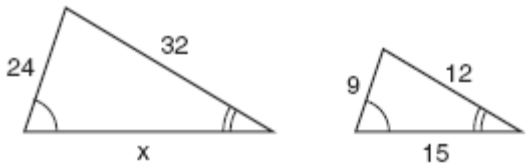

The accompanying diagram shows two similar triangles.

Which proportion could be used to solve for x?

[A] $\frac{32}{x}=\frac{12}{15}$ [B] $\frac{x}{24}=\frac{9}{15}$

[C] $\frac{24}{9}=\frac{15}{x}$ [D] $\frac{32}{12}=\frac{15}{x}$

212. 060024a, P.I. G.G.45

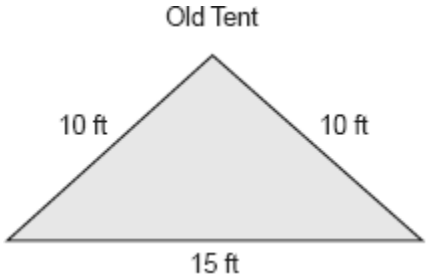

The Rivera family bought a new tent for camping. Their old tent had equal sides of 10 feet and a floor width of 15 feet, as shown in the accompanying diagram.

If the new tent is similar in shape to the old tent and has equal sides of 16 feet, how wide is the floor of the new tent?

213. 060307a, P.I. G.G.45
A triangle has sides whose lengths are 5, 12, and 13. A similar triangle could have sides with lengths of

[A] 6, 8, and 10 [B] 3, 4, and 15

[C] 7, 24, and 25 [D] 10, 24, and 26

214. 080021a, P.I. G.G.45

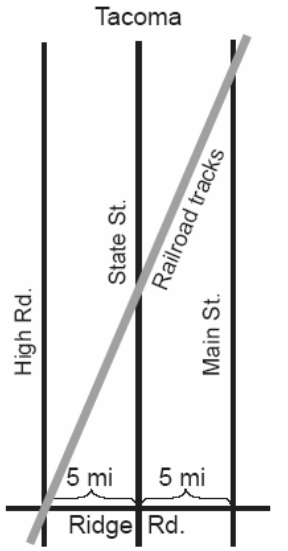

The accompanying diagram shows a section of the city of Tacoma. High Road, State Street, and Main Street are parallel and 5 miles apart. Ridge Road is perpendicular to the three parallel streets. The distance between the intersection of Ridge Road and State Street and where the railroad tracks cross State Street is 12 miles. What is the distance between the intersection of Ridge Road and Main Street and where the railroad tracks cross Main Street?

215. 010532a, P.I. G.G.58
Fran's favorite photograph has a length of 6 inches and a width of 4 inches. She wants to have it made into a poster with dimensions that are similar to those of the photograph. She determined that the poster should have a length of 24 inches. How many inches wide will the poster be?

216. 010505a, P.I. G.G.45
The perimeter of $\Delta A'B'C'$, the image of ΔABC, is twice as large as the perimeter of ΔABC. What type of transformation has taken place?

[A] dilation [B] translation

[C] rotation [D] reflection

217. 060411a, P.I. G.G.45
Delroy's sailboat has two sails that are similar triangles. The larger sail has sides of 10 feet, 24 feet, and 26 feet. If the shortest side of the smaller sail measures 6 feet, what is the perimeter of the *smaller* sail?

[A] 60 ft [B] 100 ft

[C] 15 ft [D] 36 ft

218. 060208a, P.I. G.G.45
Two triangles are similar. The lengths of the sides of the smaller triangle are 3, 5, and 6, and the length of the longest side of the larger triangle is 18. What is the perimeter of the larger triangle?

[A] 14 [B] 18 [C] 42 [D] 24

219. 010704a, P.I. G.G.45
The base of an isosceles triangle is 5 and its perimeter is 11. The base of a similar isosceles triangle is 10. What is the perimeter of the larger triangle?

[A] 22 [B] 110 [C] 15 [D] 21

220. 060524a, P.I. G.G.45
On a scale drawing of a new school playground, a triangular area has sides with lengths of 8 centimeters, 15 centimeters, and 17 centimeters. If the triangular area located on the playground has a perimeter of 120 meters, what is the length of its longest side?

[A] 40 m [B] 45 m

[C] 51 m [D] 24 m

221. 089915a, P.I. G.G.45

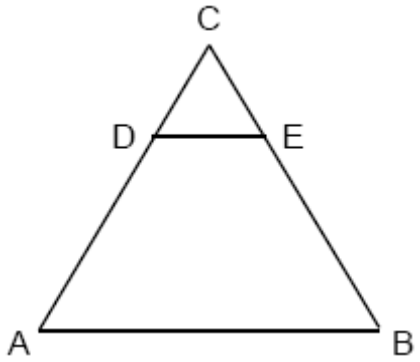

In the accompanying diagram of equilateral triangle *ABC*, $DE = 5$ and $\overline{DE} \parallel \overline{AB}$.

If *AB* is three times as long as *DE*, what is the perimeter of quadrilateral *ABED*?

[A] 20 [B] 40 [C] 30 [D] 35

222. 060322a, P.I. G.G.58
The lengths of the sides of two similar rectangular billboards are in the ratio 5:4. If 250 square feet of material is needed to cover the larger billboard, how much material, in square feet, is needed to cover the smaller billboard?

223. 089918a, P.I. G.G.58
The ratio of the corresponding sides of two similar squares is 1 to 3. What is the ratio of the area of the smaller square to the area of the larger square ?

[A] 1:3 [B] $1:\sqrt{3}$ [C] 1:6 [D] 1:9

224. 080101a, P.I. G.G.45
The perimeter of an equilateral triangle varies directly as the length of a side. When the length of a side is doubled, the perimeter of the triangle is

[A] doubled [B] multiplied by 3

[C] halved [D] divided by 3

225. 080729a, P.I. G.G.45
Which is *not* a property of all similar triangles?

[A] The corresponding sides are congruent.

[B] The altitudes are in the same ratio as the corresponding sides.

[C] The corresponding angles are congruent.

[D] The perimeters are in the same ratio as the corresponding sides.

226. 060215a, P.I. G.G.58
If the circumference of a circle is doubled, the diameter of the circle

[A] increases by 2 [B] is doubled

[C] remains the same

[D] is multiplied by 4

TRANSFORMATIONS

SYMMETRY

227. 060209a
Which letter has point symmetry?

[A] W [B] B [C] A [D] H

228. 060304a
Which shape does *not* have rotational symmetry?

[A] regular pentagon [B] circle

[C] square [D] trapezoid

229. 060701a
Which letter has both point and line symmetry?

[A] H [B] T [C] Z [D] C

230. 010510a
Which letter has point symmetry, but *not* line symmetry?

[A] S [B] T [C] H [D] X

231. 080106a
Which letter below has point symmetry, but does not have line symmetry?

[A] H [B] E [C] A [D] N

232. 080519a
Which letter demonstrates line symmetry but *not* point symmetry?

[A] **N** [B] **T** [C] **S** [D] **H**

233. 010110a
Helen is using a capital H in an art design.

The H has

[A] two lines of symmetry and two points of symmetry

[B] only one line of symmetry

[C] only two points of symmetry

[D] two lines of symmetry and only one point of symmetry

234. 010411a
Which graph is symmetric with respect to the *y*-axis?

[A]
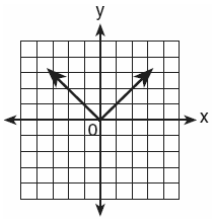

[B]
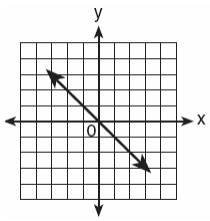

[C]
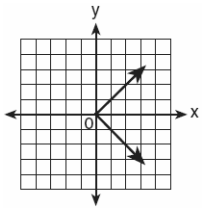

[D]
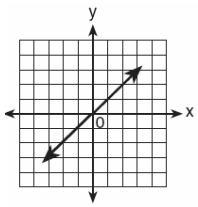

235. 080401a
Which diagram shows a dotted line that is *not* a line of symmetry?

[A]
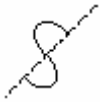

[B]
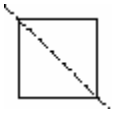

[C]
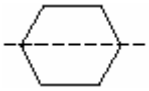

[D]
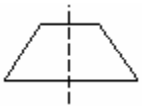

236. 060002a
Which geometric figure has one and only one line of symmetry?

[A]
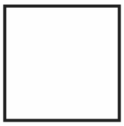
Square

[B]
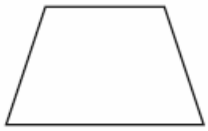
Isosceles trapezoid

[C]
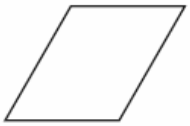
Rhombus

[D]
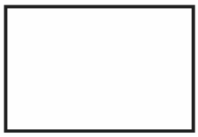
Rectangle

237. 080709a
Which geometric shape does *not* have any lines of symmetry?

[A]
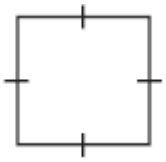

[B]
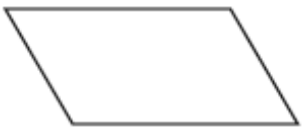

[C]
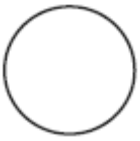

[D]
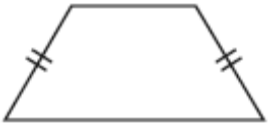

238.

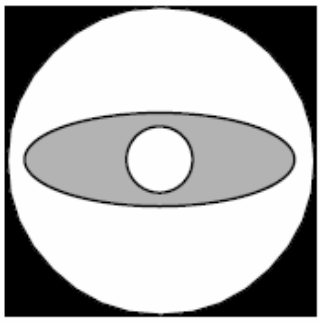

069921a
Draw all the symmetry lines on the accompanying figure.

239.

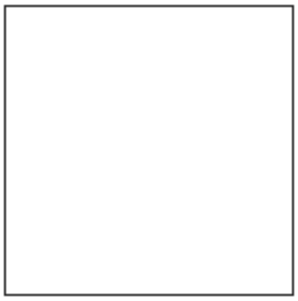

060635a
On the accompanying square, draw all the lines of symmetry.

IDENTIFYING TRANSFORMATIONS

240.

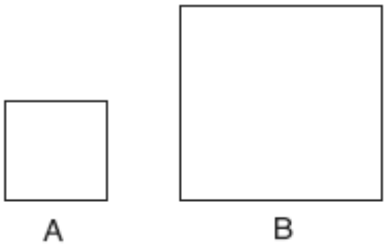

010804a, P.I. G.G.60
In the accompanying diagram, figure *B* is the image of figure *A*.

Which type of transformation was performed?

[A] translation [B] rotation

[C] reflection [D] dilation

241. 010809a
Which transformation produces a figure that is always the mirror image of the original figure?

[A] line reflection [B] translation

[C] dilation [D] rotation

242.

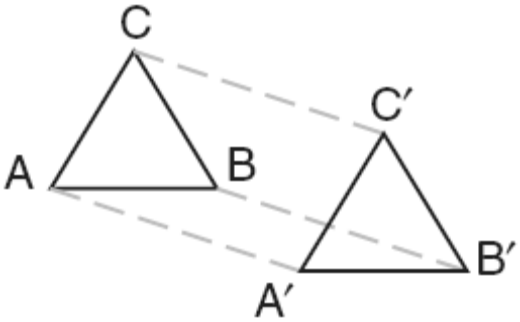

080719a, P.I. G.G.56
In the accompanying diagram, $\Delta A'B'C'$ is the image of ΔABC and $\Delta A'B'C' \cong \Delta ABC$.

Which type of transformation is shown in the diagram?

[A] translation [B] dilation

[C] rotation [D] line reflection

243.

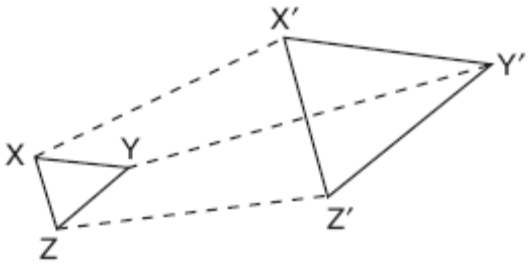

060711a, P.I. G.G.60
The accompanying diagram shows the transformation of ΔXYZ to $\Delta X'Y'Z'$.

This transformation is an example of a

[A] line reflection [B] rotation

[C] dilation [D] translation

244. 080611a
Which transformation does *not* always result in an image that is congruent to the original figure?

[A] reflection [B] translation
[C] dilation [D] rotation

245. 060603a, P.I. G.G.58
One function of a movie projector is to enlarge the image on the film. This procedure is an example of a

[A] line of symmetry [B] translation
[C] line reflection [D] dilation

246.

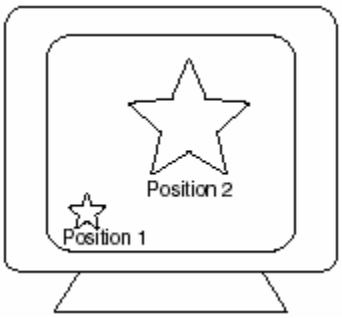

080506a, P.I. G.G.60
As shown in the accompanying diagram, the star in position 1 on a computer screen transforms to the star in position 2.

This transformation is best described as a

[A] rotation [B] line reflection
[C] dilation [D] translation

247.

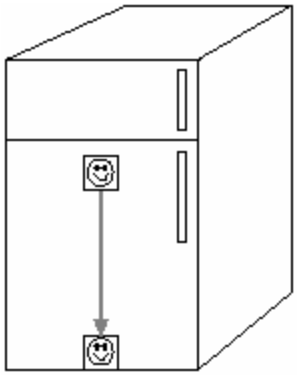

060508a, P.I. G.G.56
A picture held by a magnet to a refrigerator slides to the bottom of the refrigerator, as shown in the accompanying diagram.

This change of position is an example of a

[A] translation [B] reflection
[C] rotation [D] dilation

248.

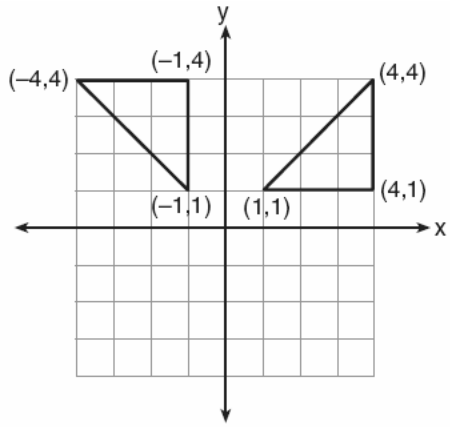

060410a, P.I. G.G.56
Which type of transformation is illustrated in the accompanying diagram?

[A] reflection [B] rotation
[C] dilation [D] translation

249.

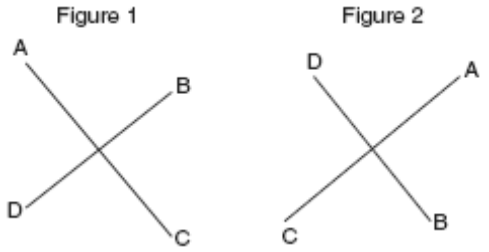

010305a, P.I. G.G.56
The accompanying diagram shows a transformation.

Which transformation performed on figure 1 resulted in figure 2?

[A] translation [B] dilation

[C] reflection [D] rotation

250.

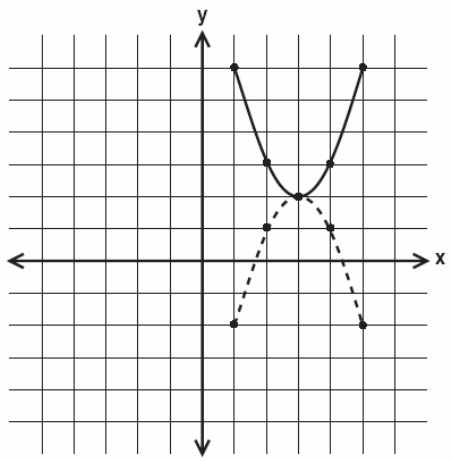

080212a, P.I. G.G.56
In the accompanying diagram, which transformation changes the solid-line parabola to the dotted-line parabola?

[A] translation [B] line reflection, only

[C] rotation, only

[D] line reflection or rotation

251.

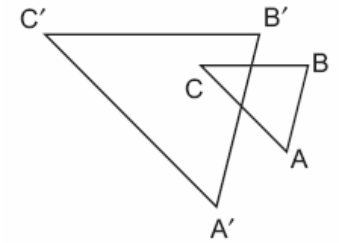

060216a, P.I. G.G.60
In the accompanying diagram, ΔABC is similar to but not congruent to $\Delta A'B'C'$. Which transformation is represented by $\Delta A'B'C'$?

[A] dilation [B] translation

[C] reflection [D] rotation

252. 060013a
Which transformation does *not* always produce an image that is congruent to the original figure?

[A] reflection [B] dilation

[C] translation [D] rotation

253.

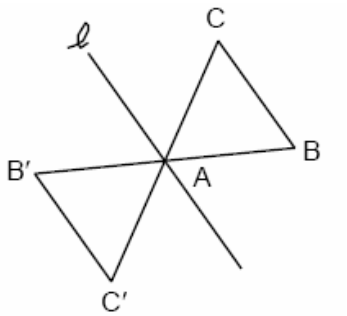

089903a, P.I. G.G.56
The transformation of ΔABC to $\Delta AB'C'$ is shown in the accompanying diagram.

This transformation is an example of a

[A] translation [B] dilation

[C] line reflection in line ℓ

[D] rotation about point A

TRANSLATIONS

254.

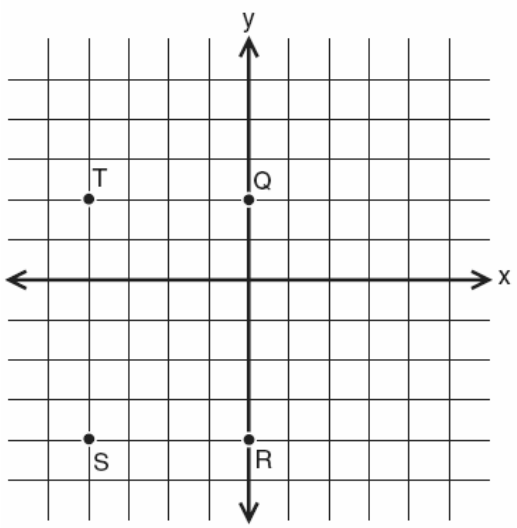

080211a, P.I. G.G.61
If x = -2 and y = -1, which point on the accompanying set of axes represents the translation $(x, y) \rightarrow (x+2, y-3)$?

[A] R [B] S [C] T [D] Q

255. 060402a, P.I. G.G.61
What is the image of (x, y) after a translation of 3 units right and 7 units down?

[A] (x + 3, y - 7) [B] (x + 3, y + 7)
[C] (x - 3, y - 7) [D] (x - 3, y + 7)

256. 069903a, P.I. G.G.61
What is the image of point (2,5) under the translation that shifts (x,y) to $(x+3, y-2)$?

[A] (5,3) [B] (5,8) [C] (0,8) [D] (0,3)

257. 080409a, P.I. G.G.61
What are the coordinates of P', the image of P(-4, 0) under the translation $(x-3, y+6)$?

[A] (1,6) [B] (7,-6)
[C] (-7,6) [D] (2,-3)

258. 010509a, P.I. G.G.61
The image of point (3,-5) under the translation that shifts (x,y) to $(x-1, y-3)$ is

[A] (2,-8) [B] (-4,8)
[C] (-3,15) [D] (2,8)

259. 080609a, P.I. G.G.61
What is the image of point (-3, 4) under the translation that shifts (x,y) to $(x-3, y+2)$?

[A] (6,6) [B] (-6,8)
[C] (-6,6) [D] (0,6)

260. 060309a, P.I. G.G.54
A translation moves P(3,5) to P'(6,1). What are the coordinates of the image of point $(-3,-5)$ under the same translation?

[A] (-6,-1) [B] (-6,-9)
[C] (0,-9) [D] (-5,-3)

261. 010614a, P.I. G.G.54
The image of point (-2,3) under translation T is (3,-l). What is the image of point (4,2) under the same translation?

[A] (0,7) [B] (5,4)
[C] (-1,6) [D] (9,-2)

DILATIONS

262. 010302a, P.I. G.G.59
Triangle $A'B'C'$ is the image of ΔABC under a dilation such that $A'B' = 3AB$. Triangles ABC and $A'B'C'$ are

[A] both congruent and similar
[B] congruent but not similar
[C] neither congruent nor similar
[D] similar but not congruent

263. 010725a, P.I. G.G.58
The image of point A after a dilation of 3 is (6,15). What was the original location of point A?

[A] (2,5) [B] (3,12)

[C] (18,45) [D] (9,18)

264.

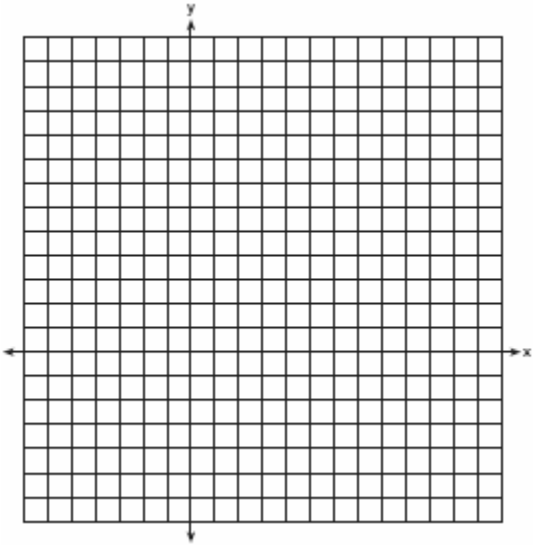

080128a, P.I. G.G.58
On the accompanying set of axes, graph ΔABC with coordinates A(-1,2), B(0,6), and C(5,4). Then graph $\Delta A'B'C'$, the image of ΔABC after a dilation of 2.

REFLECTIONS

265. 080418a, P.I. G.G.54
What is the image of point $(-3, -1)$ under a reflection in the origin?

[A] (-3, 1) [B] (-1, -3)

[C] (3, 1) [D] (1, 3)

266. 010602a, P.I. G.G.56
Ms. Brewer's art class is drawing reflected images. She wants her students to draw images reflected in a line. Which diagram represents a correctly drawn image?

[A]
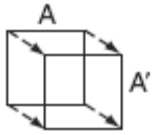

[B]
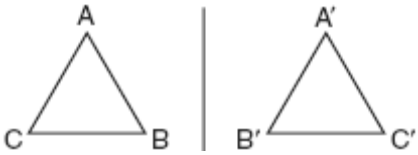

[C]
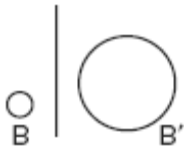

[D]
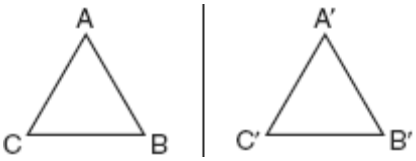

267. 010701a, P.I. G.G.56
Which image represents a line reflection?

[A] 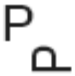 [B] 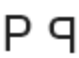

[C] 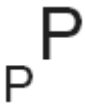 [D] 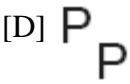

268. 010007a, P.I. G.G.54
When the point $(2, -5)$ is reflected in the x-axis, what are the coordinates of its image?

[A] (5, 2) [B] (2, 5)

[C] (-2, 5) [D] (-5, 2)

269. 080713a, P.I. G.G.54
What are the coordinates of point $(2, -3)$ after it is reflected over the x-axis?

[A] (-2, 3) [B] (-3, 2)

[C] (2, 3) [D] (-2, -3)

270.

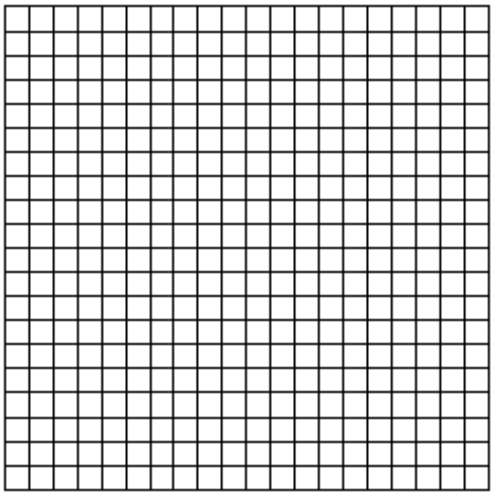

010124a, P.I. G.G.54

The coordinates of the endpoints of $\overline{AB}$ are $A(0,2)$ and $B(4,6)$. Graph and state the coordinates of A' and B', the images of A and B after $\overline{AB}$ is reflected in the x-axis.

271.

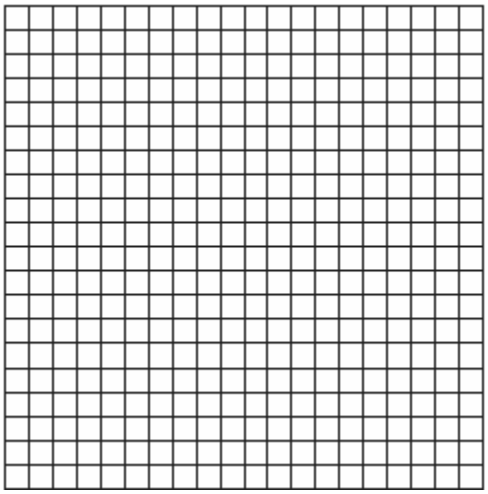

060135a, P.I. G.G.54

Triangle SUN has coordinates $S(0,6)$, $U(3,5)$, and $N(3,0)$. On the accompanying grid, draw and label ΔSUN. Then, graph and state the coordinates of $\Delta S'U'N'$, the image of ΔSUN after a reflection in the y-axis.

272.

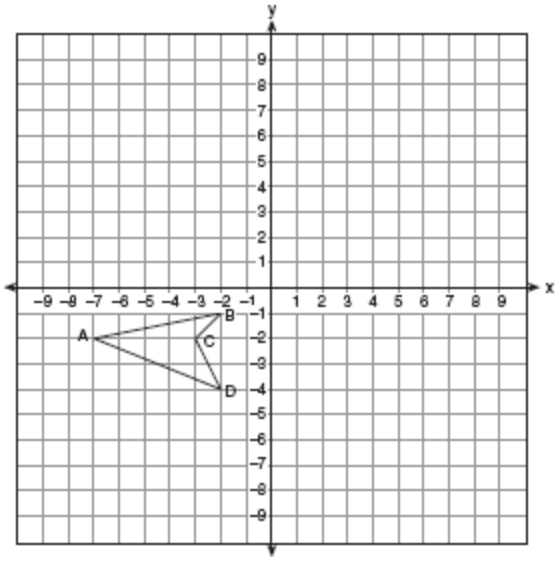

060537a, P.I. G.G.54

On the accompanying set of axes, draw the reflection of $ABCD$ in the y-axis. Label and state the coordinates of the reflected figure.

273.

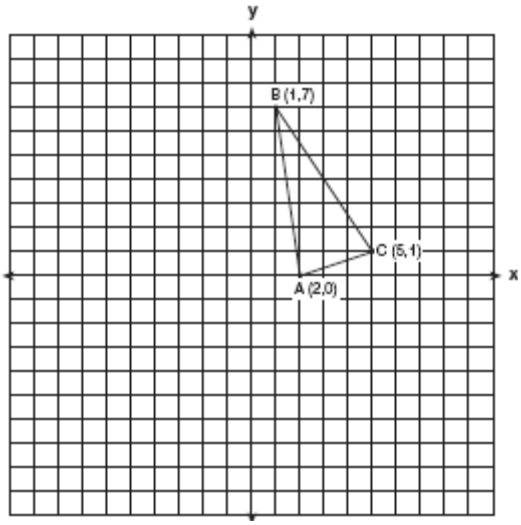

080637a, P.I. G.G.54

Triangle ABC has coordinates $A(2,0)$, $B(1,7)$, and $C(5,1)$. On the accompanying set of axes, graph, label, and state the coordinates of $\Delta A'B'C'$, the reflection of ΔABC in the y-axis.

274.

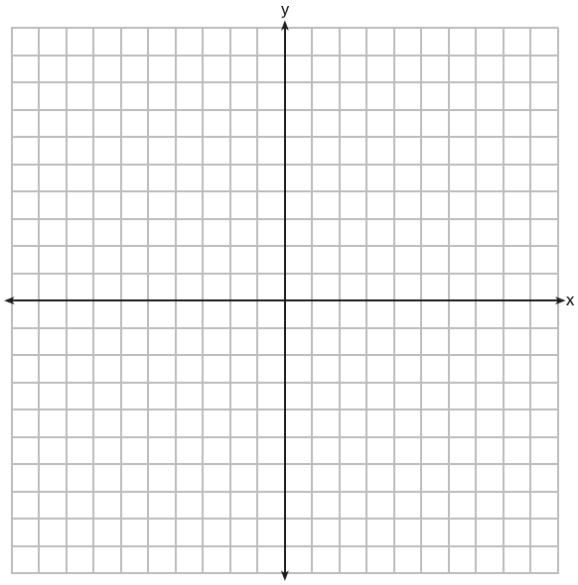

060739a, P.I. G.G.54
Carson is a decorator. He often sketches his room designs on the coordinate plane. He has graphed a square table on his grid so that its corners are at the coordinates $A(2,6)$, $B(7,8)$, $C(9,3)$, and $D(4,1)$. To graph a second identical table, he reflects *ABCD* over the *y*-axis. On the accompanying set of coordinate axes, sketch and label *ABCD* and its image *A'B'C'D'*, which show the locations of the two tables. Then find the number of square units in the area of *ABCD*.

275.

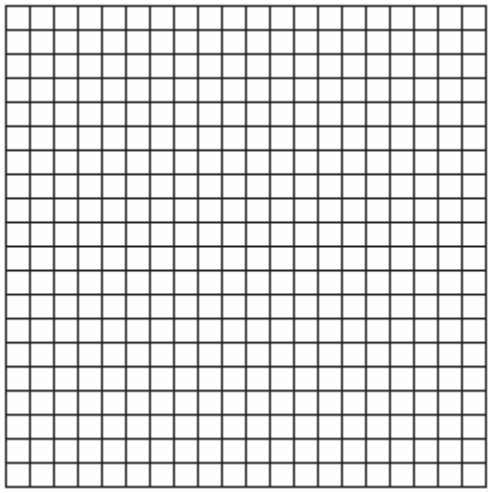

010333a, P.I. G.G.54
On the accompanying grid, draw and label quadrilateral *ABCD* with points $A(1,2)$, $B(6,1)$, $C(7,6)$, and $D(3,7)$. On the same set of axes, plot and label quadrilateral *A'B'C'D'*, the reflection of quadrilateral *ABCD* in the *y*-axis. Determine the area, in square units, of quadrilateral *A'B'C'D'*.

ROTATIONS

276.

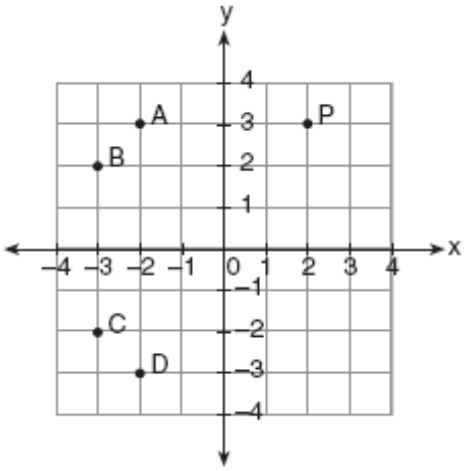

010418a, P.I. G.G.61
In the accompanying graph, if point *P* has coordinates (a,b), which point has coordinates $(-b,a)$?

[A] *B* [B] *D* [C] *A* [D] *C*

277.

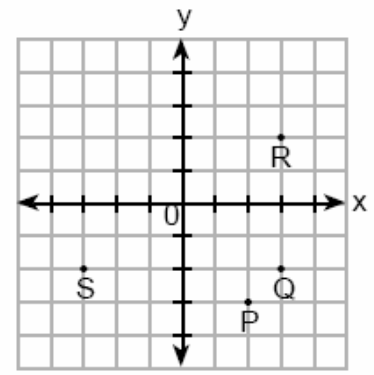

069908a, P.I. G.G.61
If $x = -3$ and $y = 2$, which point on the accompanying graph represents $(-x, -y)$?

[A] D [B] B [C] A [D] C

278.

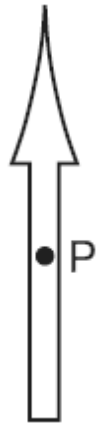

080721a, P.I. G.G.61
The accompanying diagram shows the starting position of the spinner on a board game.

How does this spinner appear after a 270° counterclockwise rotation about point P?

[A]
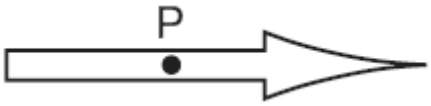

[B]
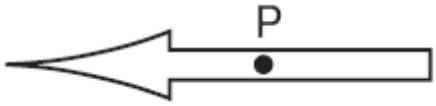

[C]
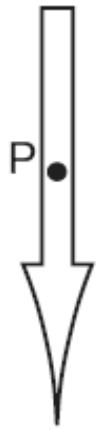

[D]
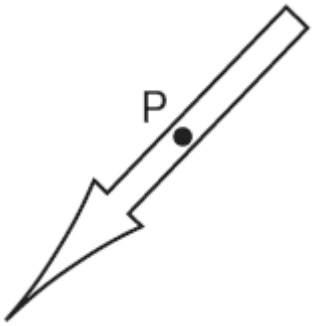

COMPOSITIONS OF TRANSFORMATIONS

279.

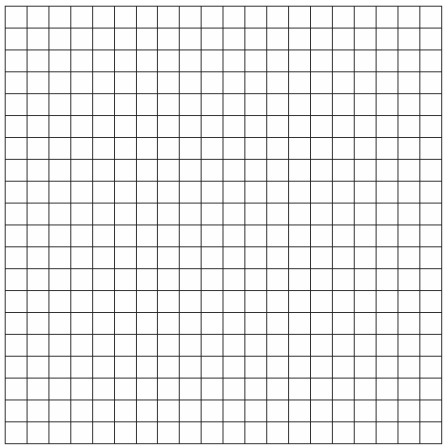

080028a, P.I. G.G.54, G.G.58
The coordinates of the endpoints of $\overline{AB}$ are $A(2,6)$ and $B(4,2)$. Is the image $\overline{A''B''}$ the same if it is reflected in the x-axis, then dilated by $\frac{1}{2}$ as the image is if it is dilated by $\frac{1}{2}$, then reflected in the x-axis? Justify your answer.

LOGIC

LOGICAL REASONING

280. 080120a, P.I. G.G.25
What is the smallest integer greater than 1 that is both the square of an integer and the cube of an integer?

[A] 9 [B] 64 [C] 36 [D] 8

281. 010501a, P.I. G.G.25
Stan was trying to guess Melanie's age. She told him her age was an even number and a multiple of three. What could be Melanie's age?

[A] 15 [B] 10 [C] 16 [D] 12

282. 080701a, P.I. G.G.25
Given the true statements: "t is a multiple of 3" and "t is even." What could be a value of t?

[A] 24 [B] 8 [C] 15 [D] 9

283. 010803a, P.I. G.G.25
The statement "$a > 2$ and $a < 5$" is true when a is equal to

[A] 5 [B] 10 [C] 2 [D] 3

284. 010221a, P.I. G.G.25
Seth is thinking of a number between 20 and 30. The number is prime and not more than 2 away from a perfect square. What is the number?

285. 060416a, P.I. G.G.25
The statement "x is *not* the square of an integer and x is a multiple of 3" is true when x is equal to

[A] 36 [B] 18 [C] 9 [D] 32

286. 010706a, P.I. G.G.25
The statement "$x \geq 4$ and $2x - 4 < 6$" is true when x is equal to

[A] 5 [B] 10 [C] 4 [D] 1

287. 089928a, P.I. G.G.25
Bob and Ray are describing the same number. Bob says, "The number is a positive even integer less than or equal to 20." Ray says, "The number is divisible by 4." If Bob's statement is true and Ray's statement is false, what are all the possible numbers?

288. 080505a, P.I. G.G.25
The statement "x is divisible by 5 or x is divisible by 4" is *false* when x equals

[A] 16 [B] 10 [C] 20 [D] 27

289. 010003a, P.I. G.G.25
Mary says, "The number I am thinking of is divisible by 2 or it is divisible by 3." Mary's statement is false if the number she is thinking of is

[A] 15 [B] 11 [C] 6 [D] 8

290. 060221a
Given the true statement "John is not handsome" and the false statement "John is handsome or smart." Determine the truth value for the statement "John is smart."

291. 010129a, P.I. G.G.25
Mark says, "The number I see is odd." Jan says, "That same number is prime." The teacher says, "Mark is correct or Jan is correct." Some integers would make the teacher's statement true while other integers would make it false. Give and explain one example of when the teacher's statement is true. Give and explain one example of when the teacher's statement is false.

292. 060622a, P.I. G.G.25
If $x = 3$, which statement is *false*?

[A] x is prime and x is odd.

[B] x is odd or x is even.

[C] x is not prime and x is odd.

[D] x is odd and $2x$ is even.

293. 010407a
Given the true statements: "Jason goes shopping or he goes to the movies" and "Jason does not go to the movies." Which statement must also be true?

[A] Jason goes shopping.

[B] Jason does not go shopping and he does not go to the movies.

[C] Jason does not go shopping.

[D] Jason stays home.

294. 069902a, P.I. G.G.25
The statement "If x is divisible by 8, then it is divisible by 6" is false if x equals

[A] 6 [B] 32 [C] 14 [D] 48

295. 060517a, P.I. G.G.25
The statement "If x is prime, then it is odd" is false when x equals

[A] 4 [B] 3 [C] 2 [D] 1

296. 060614a, P.I. G.G.25
Given the statement: "If x is a rational number, then $\sqrt{x}$ is irrational." Which value of x makes the statement *false*?

[A] 2 [B] 3 [C] $\frac{3}{2}$ [D] 4

297. 060110a
At a school costume party, seven girls wore masks and nine boys did not. If there were 15 boys at the party and 20 students did not wear masks, what was the total number of students at the party?

[A] 30 [B] 35 [C] 42 [D] 33

298. 010214a
Frank, George, and Hernando are a plumber, a cabinet maker, and an electrician, though not necessarily in that order. Each can do all work appropriate to his own field, but no work in other fields. Frank was not able to install a new electric line in his home. Hernando was not able to make cabinets. George is also a building contractor who hired one of the other people to do his electrical work. Which statement must be true?

[A] Hernando is an electrician.

[B] Frank is a plumber.

[C] Frank is an electrician.

[D] George is a cabinet maker.

299. 080026a
John, Dan, Karen, and Beth went to a costume ball. They chose to go as Anthony and Cleopatra, and Romeo and Juliet. John got the costumes for Romeo and Cleopatra, but not his own costume. Dan saw the costumes for Juliet and himself. Karen went as Anthony. Beth drove two of her friends, who were dressed as Anthony and Cleopatra, to the ball. What costume did John wear?

CONTRAPOSITIVE

300. 080427a, P.I. G.G.26
What is the contrapositive of the statement "If I study, then I pass the test"?

[A] If I pass the test, then I study.

[B] I pass the test if I study.

[C] If I do not pass the test, then I do not study.

[D] If I do not study, then I do not pass the test.

301. 060308a, P.I. G.G.26
Which statement is logically equivalent to "If it is Saturday, then I am not in school"?

[A] If I am in school, then it is not Saturday.

[B] If I am not in school, then it is Saturday.

[C] If it is Saturday, then I am in school.

[D] If it is not Saturday, then I am in school.

302. 080104a, P.I. G.G.26
Which statement is logically equivalent to "If I did not eat, then I am hungry"?

[A] If I did not eat, then I am not hungry.

[B] If I am not hungry, then I did eat.

[C] If I am not hungry, then I did not eat.

[D] If I am hungry, then I did eat.

303. 060112a, P.I. G.G.26
Which statement is logically equivalent to "If I eat, then I live"?

[A] I live if and only if I eat.

[B] If I eat, then I do not live.

[C] If I live, then I eat.

[D] If I do not live, then I do not eat.

304. 060405a, P.I. G.G.26
Which statement is logically equivalent to "If a triangle is an isosceles triangle, then it has two congruent sides"?

[A] If a triangle is not an isosceles triangle, then it has two congruent sides.

[B] If a triangle does not have two congruent sides, then it is an isosceles triangle.

[C] If a triangle does not have two congruent sides, then it is not an isosceles triangle.

[D] If a triangle is an isosceles triangle, then it does not have two congruent sides.

305. 010220a, P.I. G.G.26
Which statement is logically equivalent to "If the team has a good pitcher, then the team has a good season"?

[A] If the team does not have a good season, then the team does not have a good pitcher.

[B] The team has a good pitcher and the team does not have a good season.

[C] If the team has a good season, then the team has a good pitcher.

[D] If the team does not have a good pitcher, then the team does not have a good season.

306. 010513a, P.I. G.G.26
Which statement is logically equivalent to the statement "If you are an elephant, then you do not forget"?

[A] If you do not forget, then you are an elephant.

[B] If you do not forget, then you are not an elephant.

[C] If you are an elephant, then you forget.

[D] If you forget, then you are not an elephant.

307. 080629a, P.I. G.G.26
Which statement is logically equivalent to the statement "If Corey worked last summer, he buys a car"?

[A] If Corey does not buy a car, he did not work last summer.

[B] If Corey did not work last summer, he does not buy a car.

[C] If Corey buys a car, he worked last summer.

[D] If you are an elephant, then you forget.

308. 010308a, P.I. G.G.26
Given the true statement: "If a person is eligible to vote, then that person is a citizen." Which statement must also be true?

[A] Kayla is not a citizen; therefore, she is not eligible to vote.

[B] Morgan has never voted; therefore, he is not a citizen.

[C] Juan is a citizen; therefore, he is eligible to vote.

[D] Marie is not eligible to vote; therefore, she is not a citizen.

309. 010837a, P.I. G.G.26
In the spaces provided below, write the converse, the inverse, and the contrapositive of the statement "If I run, then I am tired."

Converse:_____

_____

Inverse:_____

_____

Contrapositive:_____

_____

310. 080739a, P.I. G.G.26
Given the statement: "If I live in Albany, then I am a New Yorker."
In the spaces provided below, write the inverse, the converse, and the contrapositive of this statement.

Inverse:_____

_____

Converse:_____

_____

Contrapositive:_____

_____

Which conditional is logically equivalent to its original statement?

inverse converse contrapositive

CONVERSE AND BICONDITIONAL

311. 010415a, P.I. G.G.26
Which statement is the converse of "If the sum of two angles is 180°, then the angles are supplementary"?

[A] If the sum of two angles is not 180°, then the angles are not supplementary.

[B] If two angles are not supplementary, then their sum is not 180°.

[C] If two angles are supplementary, then their sum is 180°.

[D] If the sum of two angles is not 180°, then the angles are supplementary.

312. 080014a, P.I. G.G.26
What is the converse of the statement "If it is sunny, I will go swimming"?

[A] If I go swimming, it is sunny.

[B] I will go swimming if and only if it is sunny.

[C] If I do not go swimming, then it is not sunny.

[D] If it is not sunny, I will not go swimming.

313. 080116a, P.I. G.G.26
Which statement is the converse of "If it is a 300 ZX, then it is a car"?

[A] If it is not a car, then it is not a 300 ZX.

[B] If it is not a 300 ZX, then it is not a car.

[C] If it is a car, then it is a 300 ZX.

[D] If it is a car, then it is not a 300 ZX.

314. 060520a, P.I. G.G.26
What is the converse of the statement "If it is Sunday, then I do not go to school"?

[A] If it is not Sunday, then I do not go to school.

[B] If it is not Sunday, then I go to school.

[C] If I do not go to school, then it is Sunday.

[D] If I go to school, then it is not Sunday.

315. 080521a, P.I. G.G.26
What is the converse of the statement "If Alicia goes to Albany, then Ben goes to Buffalo"?

[A] If Alicia does not go to Albany, then Ben does not go to Buffalo.

[B] If Ben does not go to Buffalo, then Alicia does not go to Albany.

[C] Alicia goes to Albany if and only if Ben goes to Buffalo.

[D] If Ben goes to Buffalo, then Alicia goes to Albany.

316. 060717a, P.I. G.G.26
What is the converse of the statement "If the Sun rises in the east, then it sets in the west"?

[A] If the Sun does not rise in the east, then it does not set in the west.

[B] If the Sun does not set in the west, then it does not rise in the east.

[C] If the Sun rises in the west, then it sets in the east.

[D] If the Sun sets in the west, then it rises in the east.

317. 089912a, P.I. G.G.26
What is true about the statement "If two angles are right angles, the angles have equal measure " and its converse "If two angles have equal measure then the two angles are right angles"?

[A] The statement is true but its converse is false.

[B] Both the statement and its converse are false.

[C] The statement is false but its converse is true.

[D] Both the statement and its converse are true.

318. 080205a, P.I. G.G.26
Given the statement: "If two lines are cut by a transversal so that the corresponding angles are congruent, then the lines are parallel." What is true about the statement and its converse?

[A] The statement and its converse are both true.

[B] The statement is false, but its converse is true.

[C] The statement is true, but its converse is false.

[D] The statement and its converse are both false.

319. 010112a, P.I. G.G.26
Given the statement: "If two sides of a triangle are congruent, then the angles opposite these sides are congruent."
Given the converse of the statement: "If two angles of a triangle are congruent, then the sides opposite these angles are congruent."
What is true about this statement and its converse?

[A] Neither the statement nor its converse is true.

[B] Both the statement and its converse are true.

[C] The statement is true but its converse is false.

[D] The statement is false but its converse is true.

320. 060730a, P.I. G.G.26
Given the statement: "A right angle measures 90°." How is this statement written as a biconditional?

[A] If an angle does not measure 90°, then it is not a right angle.

[B] An angle measures 90° and it is a right angle.

[C] An angle is a right angle if, and only if, it measures 90°.

[D] If an angle is a right angle, then it measures 90°.

321. 010627a, P.I. G.G.26
Which statement is expressed as a biconditional?

[A] If two angles are both right angles, then they are congruent.

[B] If two angles are congruent, then they are both right angles.

[C] Two angles are congruent if they have the same measure.

[D] Two angles are congruent if and only if they have the same measure.

INVERSE

322. 010303a, P.I. G.G.26
What is the inverse of the statement "If Mike did his homework, then he will pass this test"?

[A] If Mike passes this test, then he did his homework.

[B] If Mike did not do his homework, then he will not pass this test.

[C] If Mike does not pass this test, then he only did half his homework.

[D] If Mike does not pass this test, then he did not do his homework.

323. 060317a, P.I. G.G.26
What is the inverse of the statement "If Julie works hard, then she succeeds"?

[A] If Julie works hard, then she does not succeed.

[B] If Julie does not work hard, then she does not succeed.

[C] If Julie succeeds, then she works hard.

[D] If Julie does not succeed, then she does not work hard.

324. 060006a, P.I. G.G.26
What is the inverse of the statement "If it is sunny, I will play baseball"?

[A] I will play baseball if and only if it is sunny.

[B] If I do not play baseball, then it is not sunny.

[C] If it is not sunny, I will not play baseball.

[D] If I play baseball, then it is sunny.

325. 080416a, P.I. G.G.26
What is the inverse of the statement “If I do not buy a ticket, then I do not go to the concert”?

[A] If I buy a ticket, then I do not go to the concert.

[B] If I do not go to the concert, then I do not buy a ticket.

[C] If I go to the concert, then I buy a ticket.

[D] If I buy a ticket, then I go to the concert.

326. 010616a, P.I. G.G.26
Which statement is the inverse of "If the waves are small, I do not go surfing"?

[A] If the waves are not small, I do not go surfing.

[B] If the waves are not small, I go surfing.

[C] If I do not go surfing, the waves are small.

[D] If I go surfing, the waves are not small.

327. 010715a, P.I. G.G.26
What is the inverse of the statement "If Bob gets hurt, then the team loses the game"?

[A] If the team does not lose the game, then Bob does not get hurt.

[B] If Bob does not get hurt, then the team does not lose the game.

[C] If the team loses the game, then Bob gets hurt.

[D] Bob gets hurt if the team loses the game.

LOCUS

328. If point P lies on line ℓ, which diagram represents the locus of points 3 centimeters from point P?

[A]
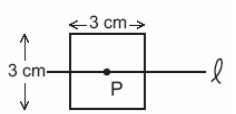

[B]
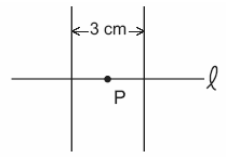

[C]
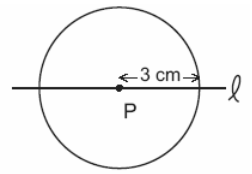

[D]
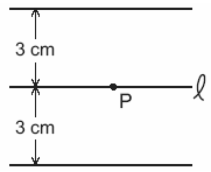

329. Which equation represents the locus of all points 5 units below the x-axis?

[A] $y = 5$ [B] $x = 5$

[C] $y = -5$ [D] $x = -5$

330. Chantrice is pulling a wagon along a smooth, horizontal street. The path of the center of one of the wagon wheels is best described as

[A] a line perpendicular to the road

[B] a circle [C] two parallel lines

[D] a line parallel to the road

331. 010830a, P.I. G.G.22
The locus of points equidistant from the points (4,-5) and (4,7) is the line whose equation is

[A] $x = 4$ [B] $y = 1$

[C] $x = 1$ [D] $y = 2$

332.

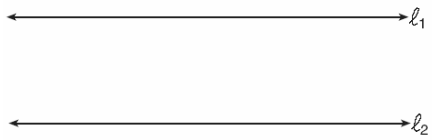

In the accompanying diagram, line ℓ_1 is parallel to line ℓ_2.

Which term describes the locus of all points that are equidistant from line ℓ_1 and ℓ_2?

[A] circle [B] line

[C] rectangle [D] point

333.

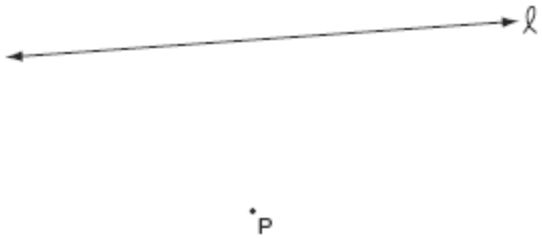

In the accompanying diagram, point P lies 3 centimeters from line ℓ.

How many points are both 2 centimeters from line ℓ and 1 centimeter from point P?

[A] 0 [B] 4 [C] 1 [D] 2

334. The distance between parallel lines ℓ and m is 12 units. Point A is on line ℓ. How many points are equidistant from lines ℓ and m and 8 units from point A.

[A] 4 [B] 3 [C] 2 [D] 1

335. How many points are equidistant from two parallel lines and also equidistant from two points on one of the lines?

[A] 2 [B] 4 [C] 1 [D] 3

336. The locus of points equidistant from two sides of an acute scalene triangle is

[A] a median [B] an angle bisector

[C] the third side [D] an altitude

337. In the coordinate plane, what is the total number of points 5 units from the origin and equidistant from both the x- and y-axes?

[A] 1 [B] 0 [C] 4 [D] 2

338. What is the total number of points equidistant from two intersecting straight roads and also 300 feet from the traffic light at the center of the intersection?

[A] 2 [B] 0 [C] 4 [D] 1

339. A treasure map shows a treasure hidden in a park near a tree and a statue. The map indicates that the tree and the statue are 10 feet apart. The treasure is buried 7 feet from the base of the tree and also 5 feet from the base of the statue. How many places are possible locations for the treasure to be buried? Draw a diagram of the treasure map, and indicate with an **X** *each* possible location of the treasure.

340.

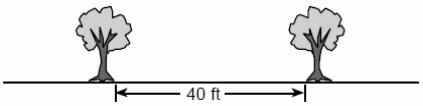

Maria's backyard has two trees that are 40 feet apart, as shown in the accompanying diagram. She wants to place lampposts so that the posts are 30 feet from both of the trees. Draw a sketch to show where the lampposts could be placed in relation to the trees. How many locations for the lampposts are possible?

341.

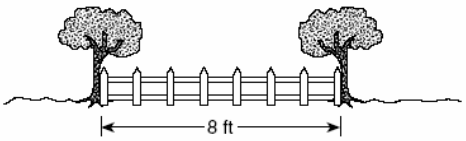

Steve has a treasure map, represented in the accompanying diagram, that shows two trees 8 feet apart and a straight fence connecting them. The map states that treasure is buried 3 feet from the fence and equidistant from the two trees.

a Sketch a diagram to show all the places where the treasure could be buried. Clearly indicate in your diagram where the treasure could be buried.
b What is the distance between the treasure and one of the trees?

342.

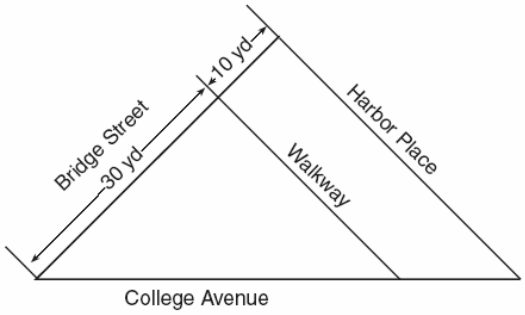

A triangular park is formed by the intersection of three streets, Bridge Street, Harbor Place, and College Avenue, as shown in the accompanying diagram. A walkway parallel to Harbor Place goes through the park. A time capsule has been buried in the park in a location that is equidistant from Bridge Street and College Avenue and 5 yards from the walkway. Indicate on the diagram with an **X** *each* possible location where the time capsule could be buried.

343.

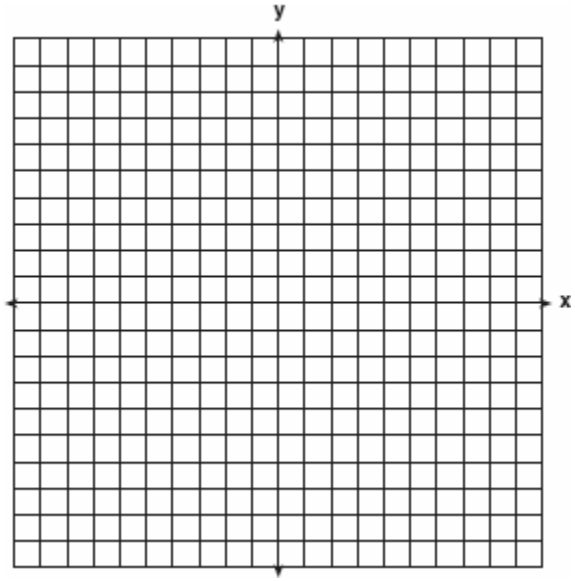

Dan is sketching a map of the location of his house and his friend Matthew's house on a set of coordinate axes. Dan locates his house at point $D(0,0)$ and locates Matthews house, which is 6 miles east of Dan's house, at point $M(6,0)$. On the accompanying set of coordinate axes, graph the locus of points equidistant from the two houses. Then write the equation of the locus.

344.

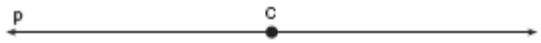

In the diagram below, town C lies on straight road p. Sketch the points that are 6 miles from town C. Then sketch the points that are 3 miles from road p. How many points satisfy both conditions?

345. Point P is located on $\overleftrightarrow{AB}$.
a Describe the locus of points that are
(1) 3 units from $\overleftrightarrow{AB}$
(2) 5 units from point P
b How many points satisfy both conditions in part *a*?

PROOFS

346.

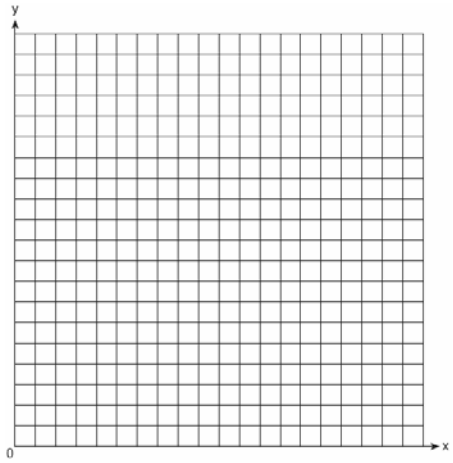

080032a, P.I. G.G.69
Ashanti is surveying for a new parking lot shaped like a parallelogram. She knows that three of the vertices of parallelogram $ABCD$ are $A(0,0)$, $B(5,2)$, and $C(6,5)$. Find the coordinates of point D and sketch parallelogram $ABCD$ on the accompanying set of axes. Justify mathematically that the figure you have drawn is a parallelogram.